**Name:** _____

Copy each letter to the right of the letter.

k k k k k k k

Think of a word that starts with the letter k. Write the word in cursive two times.

_____

_____

Word clues: Search through the words to help with the missing letters in the next section!

speak trick kick like slick

blank chick em took block

frisky luck kit ed mank ask

Now fill in the missing letters.

chic em

spea

ite

as

luc

b ick

slic

fris y

blam

t ick

bi e

ook

**Name:** _____

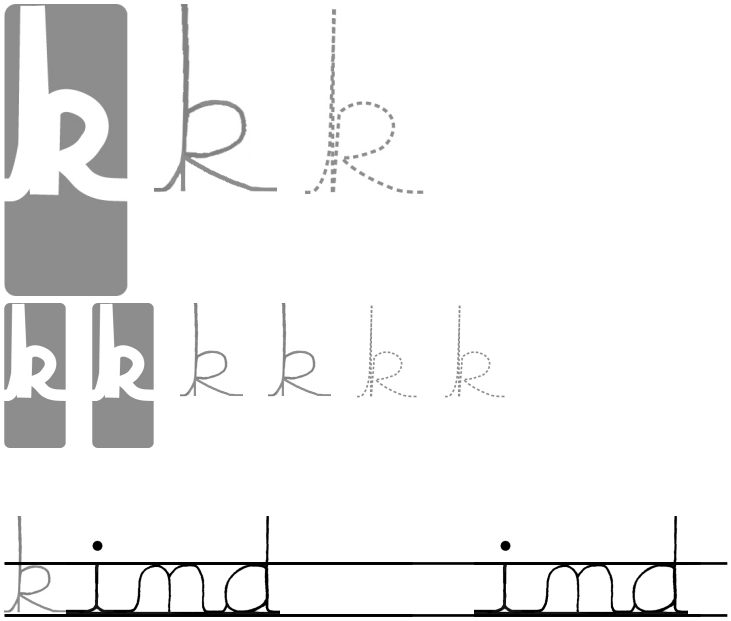

Eric made 12 home runs. Connor made 5 home runs. How many more home runs did Eric make than Connor?

Write an addition number sentence using the numbers 1, 6, and 7.

_____

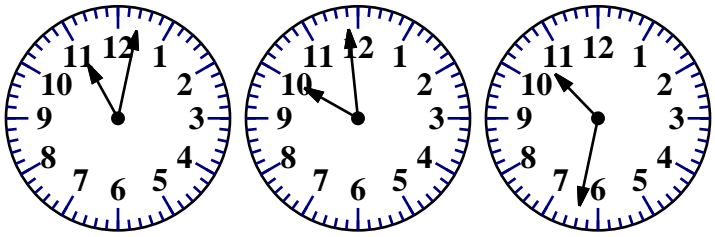

Which clock is closest to 10:40 ?

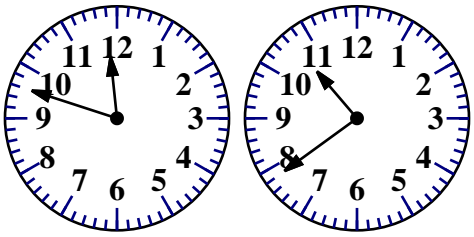

Which clock is closest to 11:25 ?

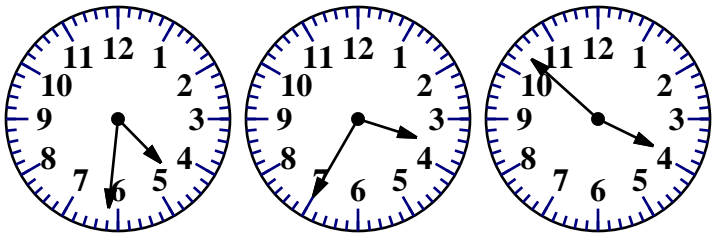

Which clock is closest to 4:10 ?

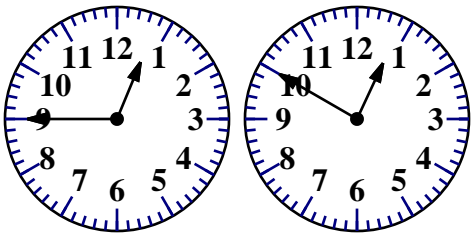

Which clock shows 12:45 ?

1 + 2 + 6

○ 6 ○ 9 ○ 5

Which number has a 1 in the ones place?

○ 816 ○ 186 ○ 681

fifteen

○ 15 ○ 14 ○ 12

word root **sect** can mean **cut** **dissect, intersect, intersection**

**Name:** _____

| | |
|---|---|
| kmuckle | kmuckle |
| muckle | |
| kiss | kiss |
| iss | |
| kmee | kmee |
| mee | |
| cmeek | cmeek |
| meek | |
| keep | keep |
| eep | |

**Name:** _____

Copy each letter to the right of the letter.

Think of a word that starts with the letter r. Write the word in cursive two times.

Word clues: Search through the words to help with the missing letters in the next section!

Now fill in the missing letters.

**Name:** _____

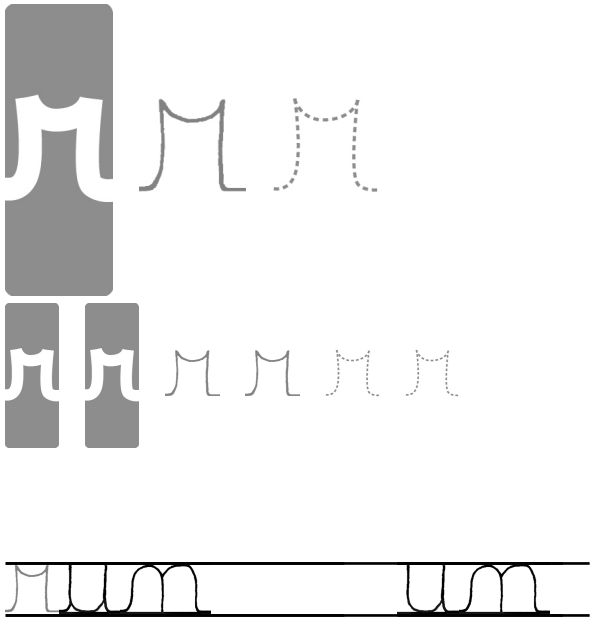

Erin read 12 books. Maria read 3 fewer books. How many books did Maria read?

500+40+1

$$\begin{array}{r} 87 \\ -\ 16 \\ \hline \end{array}$$

$$\begin{array}{r} 77 \\ -\ 62 \\ \hline \end{array} \qquad \begin{array}{r} 33 \\ -\ 12 \\ \hline \end{array}$$

Circle the number that is less.

745 719

100 more than 584

71 - 1 = _____

| | | | | | | | | | |
|---|---|---|---|---|---|---|---|---|---|
| e | r | o | n | s | a | o | c | r | a |
| e | e | p | m | a | t | s | a | m | u |
| d | o | j | l | m | a | e | t | e | g |
| e | n | n | r | d | d | p | m | s | m |
| s | r | u | o | f | r | p | t | u | a |
| m | v | p | n | f | m | e | v | a | g |
| i | x | b | x | u | n | t | a | a | s |
| s | r | e | s | n | e | v | o | r | d |

**Look for these words BACKWARDS in the word search:**

gave team stamp
drove snore four

100 more than 137

Write + or - in the circles.

10 ◯ 9 = 2 ◯ 1

7 ◯ 17 = 5 ◯ 19

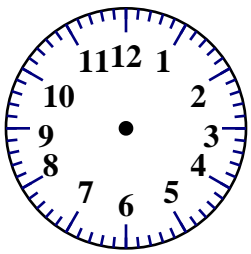

8 : 15

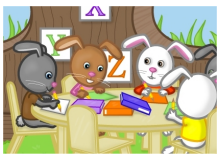

$$\begin{array}{r} 3 \\ 1 \\ +\ 3 \\ \hline \end{array}$$

**Name:** _____

| | |
|---|---|
| kmuckle | kmuckle |
| muckle | |
| kiss | kiss |
| iss | |
| kmee | kmee |
| mee | |
| cmeek | cmeek |
| meek | |
| keep | keep |
| eep | |

**Name:** _____

Copy each letter to the right of the letter.

s s s s s s s

Think of a word that starts with the letter s. Write the word in cursive two times.

Word clues: Search through the words to help with the missing letters in the next section!

ussky first self glass must

sentence slow speech sat

plus short school shall soggy

Now fill in the missing letters.

mu t

plu

entence

u

fir t

low

s y

at

s lf

hort

gla s

s all

peech

**Name:** _____

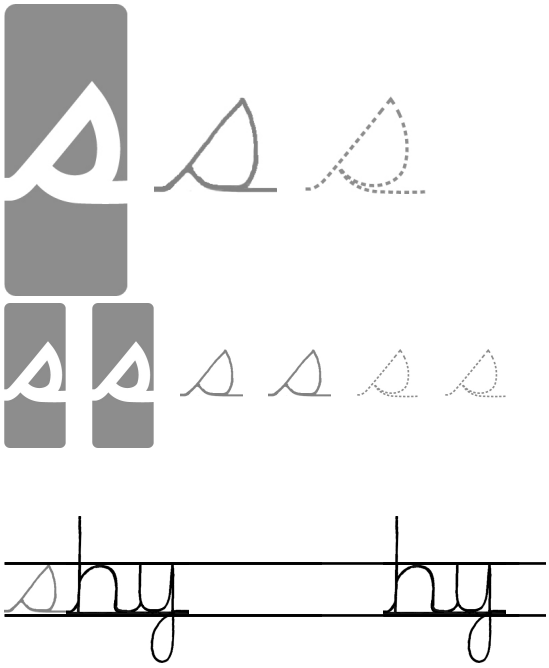


Get your ruler. Draw a line using your ruler that is 3 inches long.

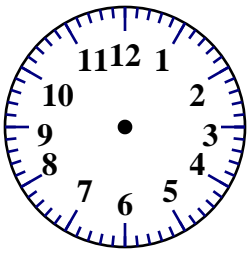

9 : 00

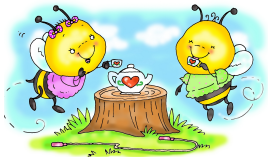

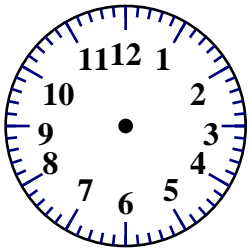

5 : 15

$$\begin{array}{r} 53 \\ +\ 14 \\ \hline \end{array}$$

Write the final part of the math analogy.

Round 7,617 : 8,000 :: Round 1,801 : _____

Explain why you think your answer is correct.

Circle the third letter.

T Q C V Z F L S

67 - 4 = _____

Mary picked 3 watermelons. Emily picked 2 watermelons. How many watermelons did they pick in all?

- clean
- klen
- cleann
- klien

Circle the words.

eastwaterdimetreatfillfullstoolshameputchildinchsheep

toldbeentreatbegchildwheelshamerowlostinchwaterfill

tiedchildwoolstoolsentencesevenputtreatdidsheepout

word root **cred** can mean **believe** **credible, incredible, incredulous**

**Name:** _____

| | |
|---|---|
| kmuckle | kmuckle |
| muckle | |
| kiss | kiss |
| iss | |
| kmee | kmee |
| mee | |
| cmeek | cmeek |
| meek | |
| keep | keep |
| eep | |

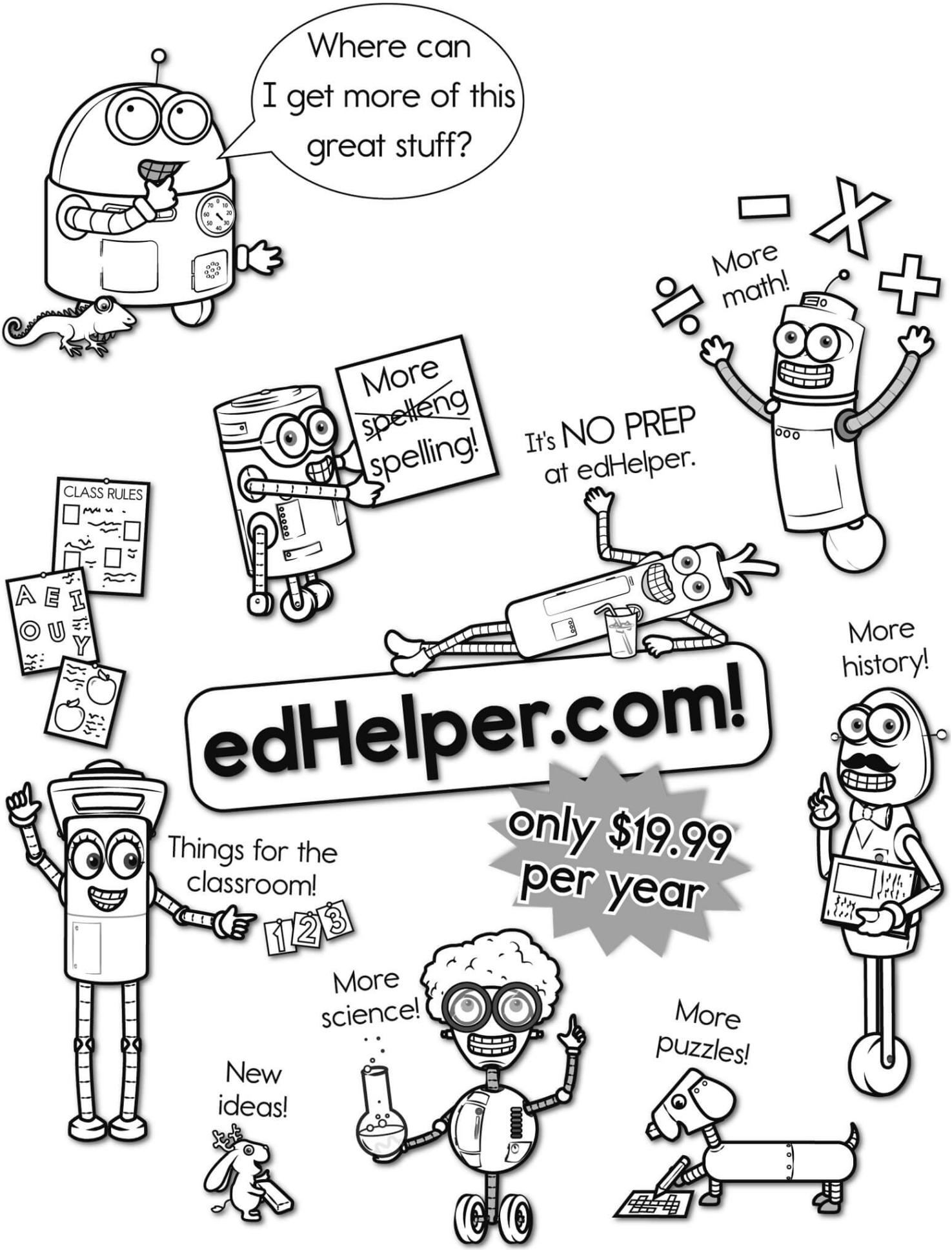
Where can I get more of this great stuff?
More math!
More spelling!
It's NO PREP at edHelper.
CLASS RULES
A E I O U Y
edHelper.com!
only $19.99 per year
More history!
Things for the classroom!
1 2 3
More science!
More puzzles!
New ideas!

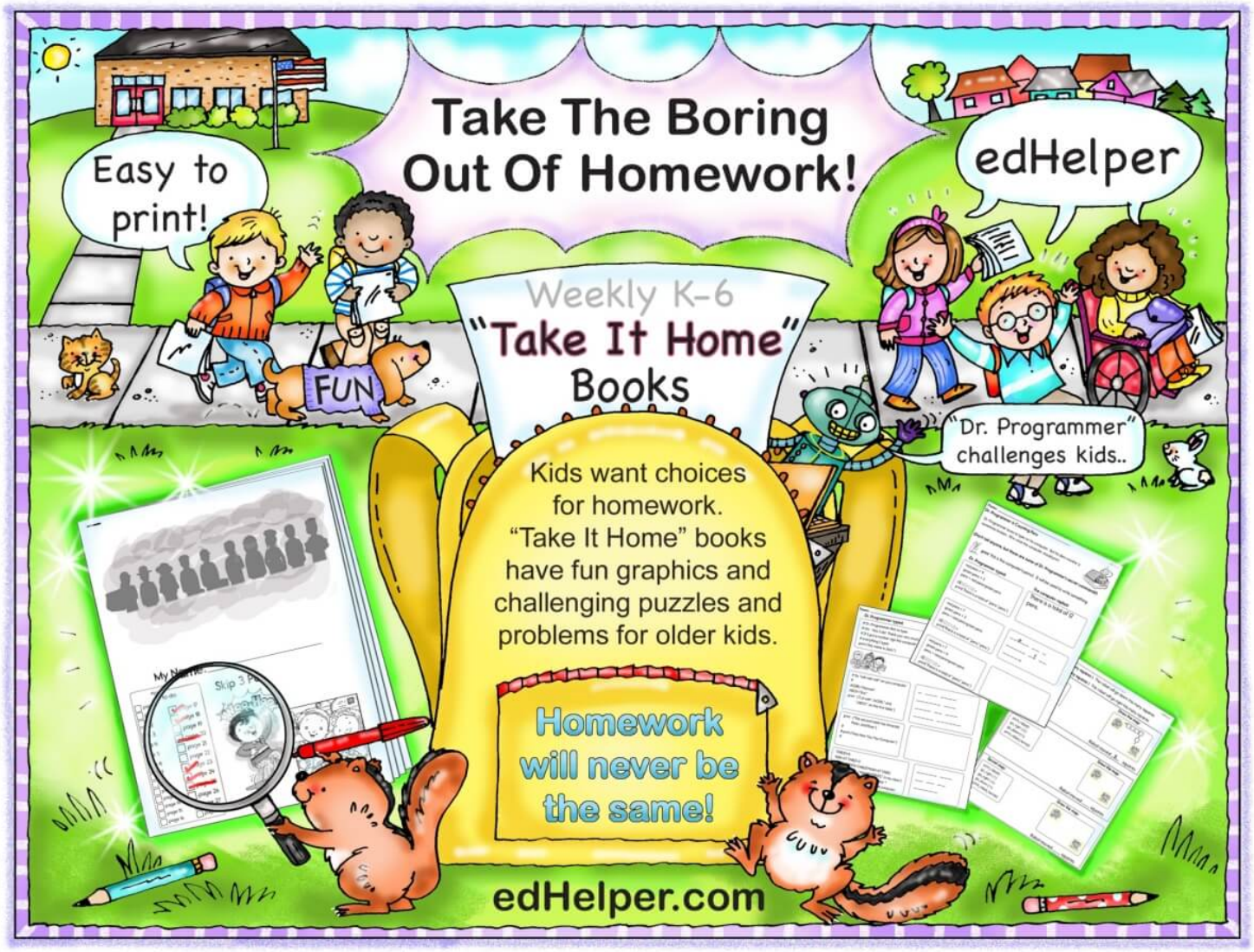
Take The Boring Out Of Homework!
Easy to print!
edHelper
Weekly K-6
"Take It Home" Books
FUN
"Dr. Programmer" challenges kids..
Kids want choices for homework. "Take It Home" books have fun graphics and challenging puzzles and problems for older kids.
Homework will never be the same!
edHelper.com