Name: _____

Copy each letter to the right of the letter.

o o o o o o o

Think of a word that starts with the letter o. Write the word in cursive two times.

Word clues: Search through the words to help with the missing letters in the next section!

toothspotyoudownfown

soapmoneflockharbordoll

moonchopoutliondoesyown

Now fill in the missing letters.

y u

harb r

ut

es

c p

s p

ll

ck

f u

s t

m e

d w

Name: _____

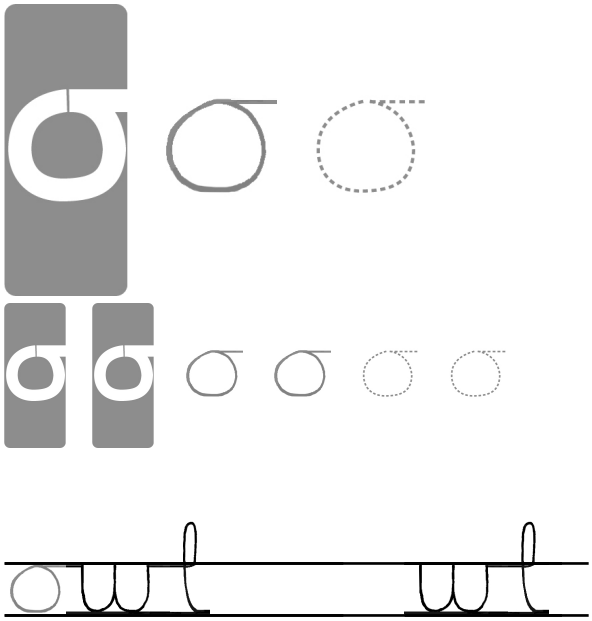

Fill in the boxes so each line equals 16.

16
17 - ☐
48 ÷ ☐
☐ x 4
(☐ + ☐) + 10

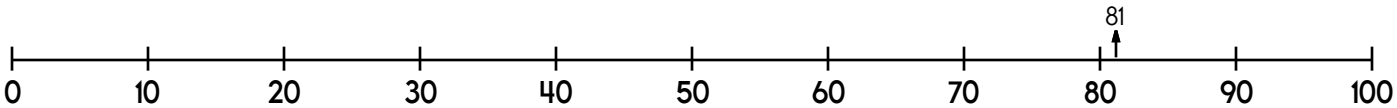

81 is closer to 0 or 100

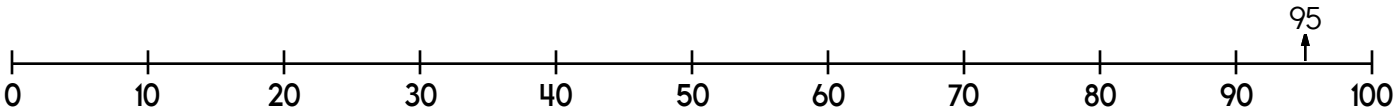

95 is closer to 0 or 100

Holly found 10 pennies in her room. She gave $\frac{1}{2}$ of them to her sister. How many pennies did she give her sister?

01:15

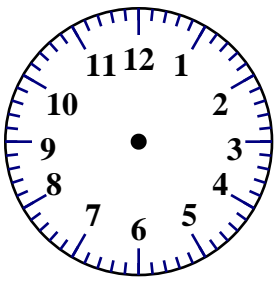

$$\begin{array}{r} 82 \\ -\ 11 \\ \hline \end{array}$$

8 + ☐ = 18	9 + ☐ = 12	5 + ☐ = 8	9 + ☐ = 13
6 + ☐ = 9	4 + ☐ = 6	16 + ☐ = 20	7 + ☐ = 14

Name: _____

outfits	outfits	utfits
utfits		
hello	hello	ello
ello		
soak	soak	oak
oak		
wood	wood	ood
ood		
oftem	oftem	ftem
ftem		

Name: _____

Copy each letter to the right of the letter.

w w w w

Think of a word that starts with the letter w. Write the word in cursive two times.

Word clues: Search through the words to help with the missing letters in the next section!

show bet we em we art w ice

throw draw tw ig wo rry row

whale few crew what knew

Now fill in the missing letters.

cre

t ig

bet em

fe

ow

h t

km

m

am

hm

Name: _____

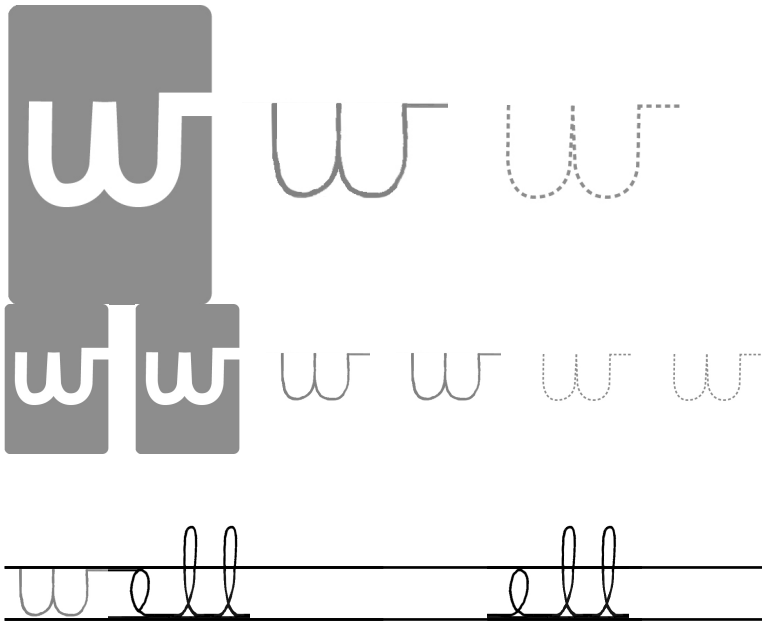

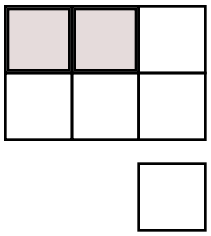

What fraction of the box is shaded?

$\frac{\quad}{3}$

- ○ errand
- ○ erran
- ○ errad
- ○ errend

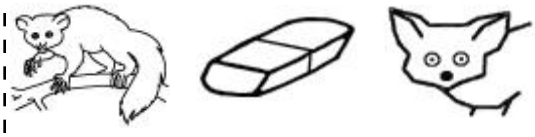

Draw 3 pictures in the correct order. Use each of the clues so you will know what to draw.

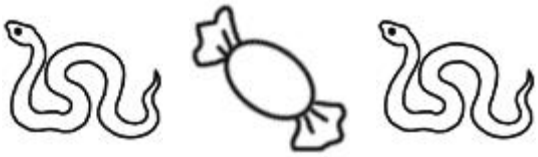

Draw 1 of these 3 pictures.
The picture is NOT in the correct spot.

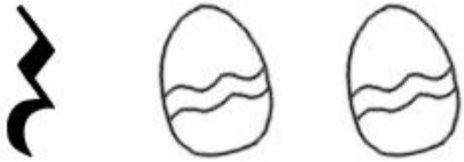

Draw 1 of these 3 pictures.
The picture is NOT in the correct spot.

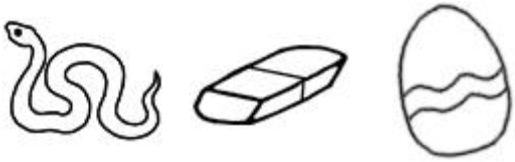

Draw 1 of these 3 pictures.
The picture IS in the correct spot.

Draw 2 of these 3 pictures.
1 of those pictures is in the correct spot.

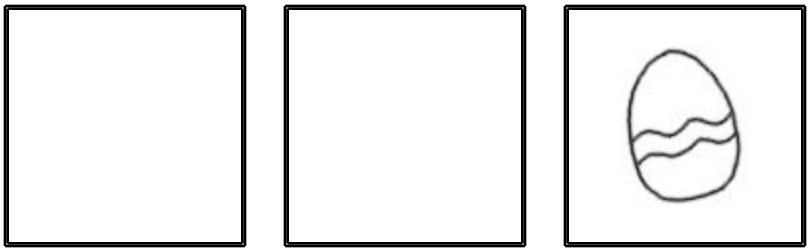

Draw the 3 pictures in the correct order:

$$\begin{array}{r} 26 \\ +\ 14 \\ \hline \end{array} \qquad \begin{array}{r} 13 \\ +\ 50 \\ \hline \end{array} \qquad \begin{array}{r} 25 \\ +\ 46 \\ \hline \end{array} \qquad \begin{array}{r} 59 \\ +\ 71 \\ \hline \end{array}$$

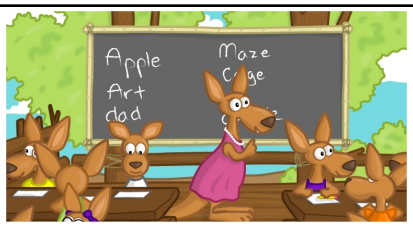

Name: _____

outfits	outfits	utfits
utfits		
hello	hello	ello
ello		
soak	soak	oak
oak		
wood	wood	ood
ood		
oftem	oftem	ftem
ftem		

Name: _____

Copy each letter to the right of the letter.

b b b b b b b

Think of a word that starts with the letter b. Write the word in cursive two times.

Word clues: Search through the words to help with the missing letters in the next section!

celebrate breath about

bad bottle bat stab bit bail

label bare bill butter both bat

Now fill in the missing letters.

ottle	la el	las	l
il	b t	am	em t
o t	et e	cl m t	

Name: _____

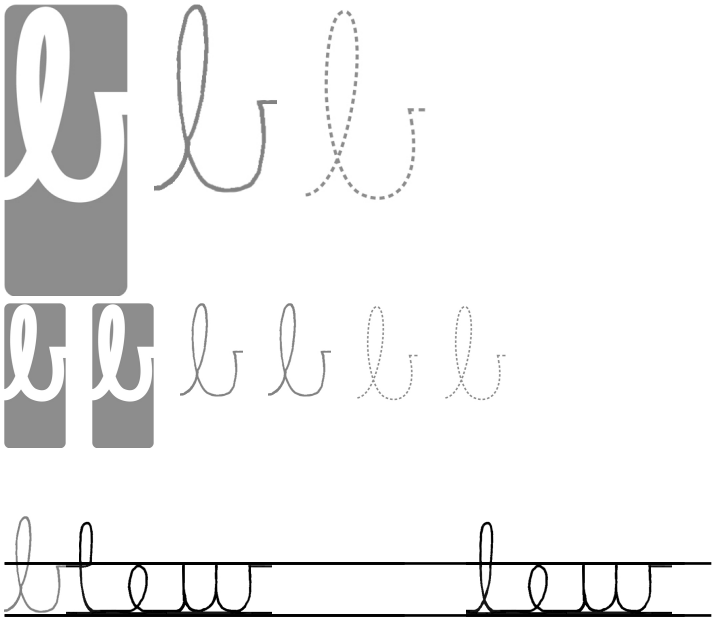

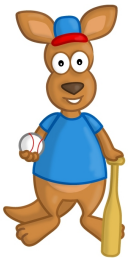

You ask Emma for the time. She says it is four minutes past one. Write the time on your digital clock:

[ ] : [ ]

Write an odd number with a nine in the hundreds place.

_____

29 - 2 = _____

62 - 40	69 - 12	84 - 24	49 - 14	83 - 21

12 + [ ] = 28

11 + [ ] = 20

28 - 12

949 958 929 956

Write the numbers in order from least to greatest.

least _____ _____ _____ greatest

41 + 32

20 + 89	53 + 52	33 + 70	66 + 45	99 - 58	91 - 41

8 + 9 + 3

8 + 5 + 7

78 - 65

Write + or - in the circles.

6 ◯ 3 = 2 ◯ 7

3 ◯ 3 ◯ 2 = 4 ◯ 1 ◯ 1

word root **fract** can mean **break** **fracture, infraction**

Name: _____

outfits	outfits	utfits
utfits		
hello	hello	ello
ello		
soak	soak	oak
oak		
wood	wood	ood
ood		
oftem	oftem	ftem
ftem		

Name: _____

Copy each letter to the right of the letter.

v v v v v v v

Think of a word that starts with the letter v. Write the word in cursive two times.

_____

_____

Word clues: Search through the words to help with the missing letters in the next section!

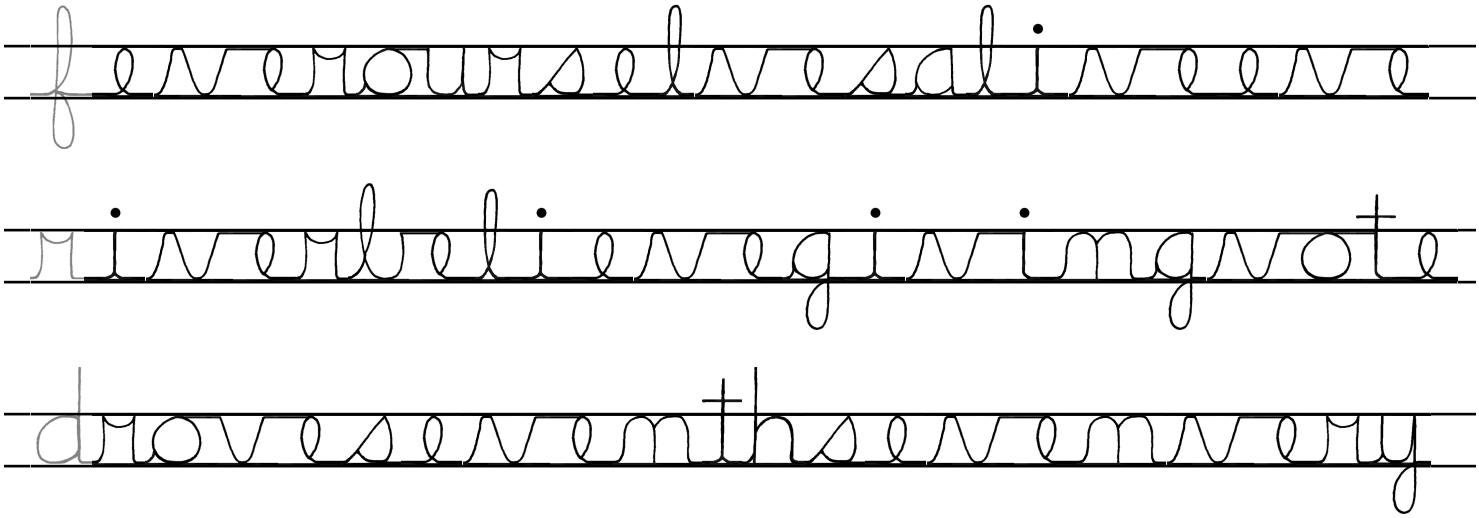

Now fill in the missing letters.

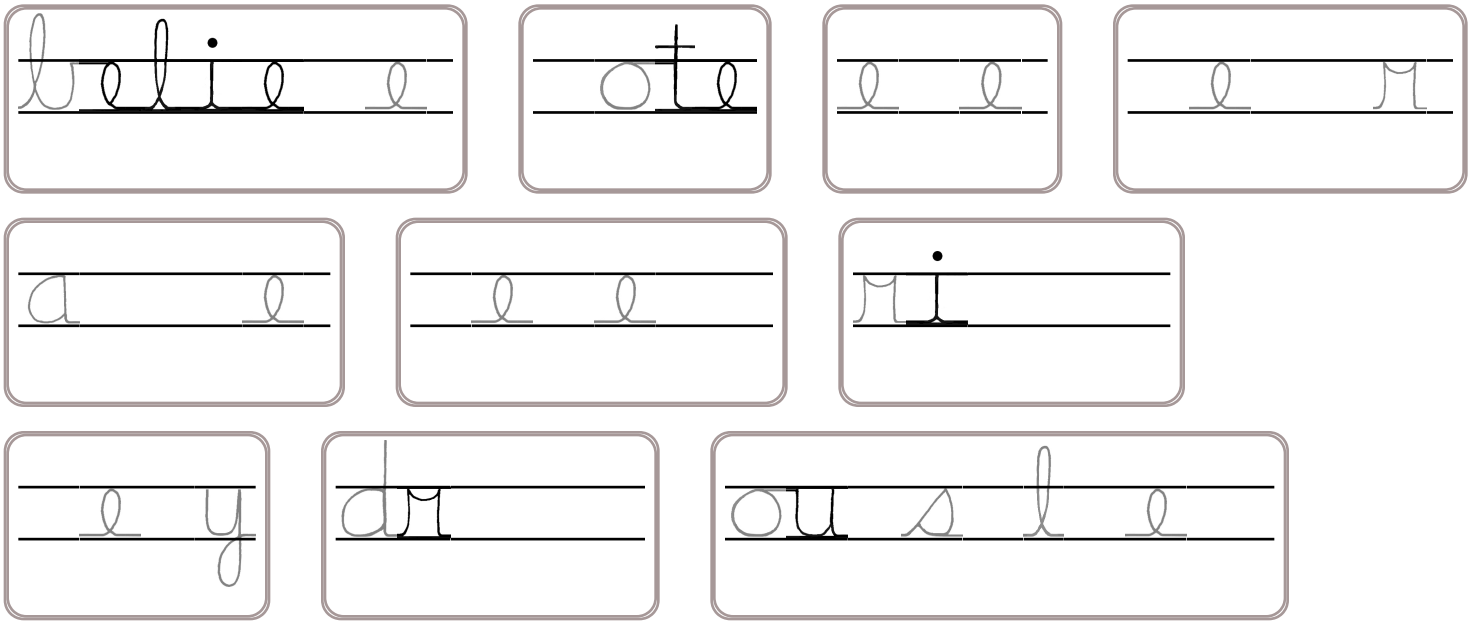

Name: _____

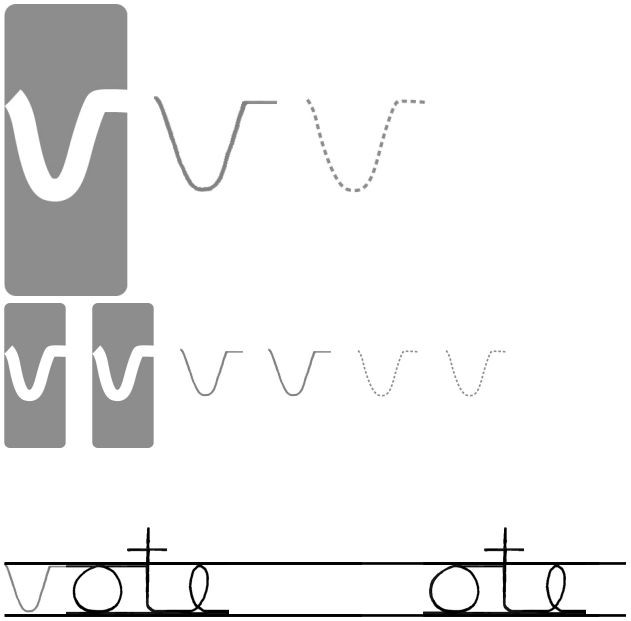

- ○ cloose
- ○ klahs
- ○ close
- ○ kluhs

25 + 3 = _____

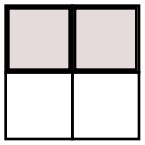

What fraction of the box is shaded?

$\frac{\square}{2}$

4 + ☐ = 6

Write the final part of each math analogy.

3 + 3 + 3 + 3 + 3 : 3 x 5 :: 10 + 10 + 10 + 10 + 10 + 10 + 10 : ☐

Explain why you think your answer is correct.

four sixths of twelve : 8 :: one third of six : ☐

Explain why you think your answer is correct.

Color in $\frac{1}{3}$ of the rectangle.

☐

Expand the number.

485 = 400 + _____ + _____

Circle the abstract noun.

soldier, nurse, hospital, courage

What is the fourth month with 30 days?

_____

4 + ☐ = 11

4 + ☐ = 6

8 + ☐ = 12

16 + ☐ = 30

Name: _____

outfits	outfits	utfits
utfits		
hello	hello	ello
ello		
soak	soak	oak
oak		
wood	wood	ood
ood		
oftem	oftem	ftem
ftem		

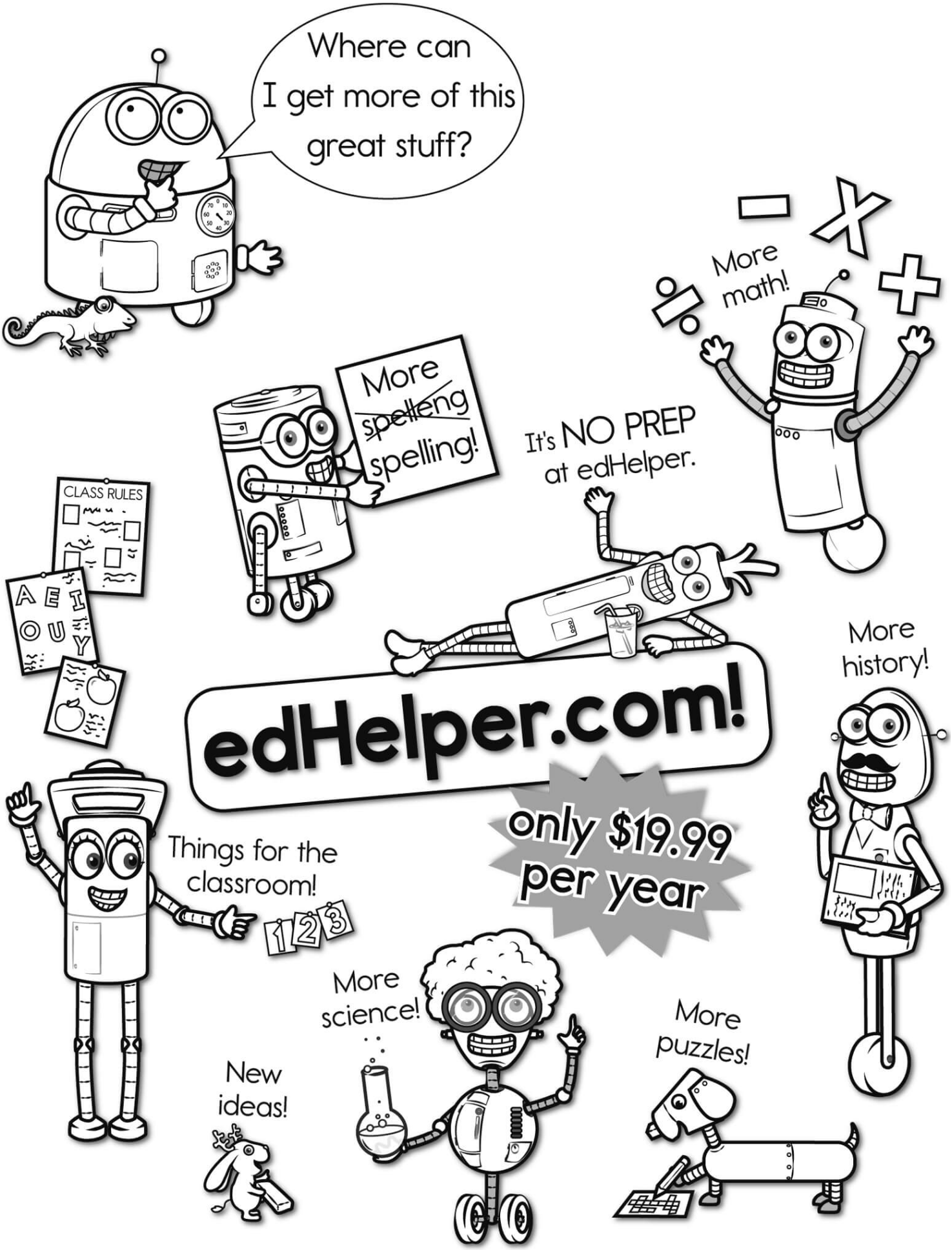
Where can I get more of this great stuff?
More math!
More spelling!
It's NO PREP at edHelper.
CLASS RULES
A E I O U Y
edHelper.com!
only $19.99 per year
More history!
Things for the classroom!
1 2 3
More science!
More puzzles!
New ideas!

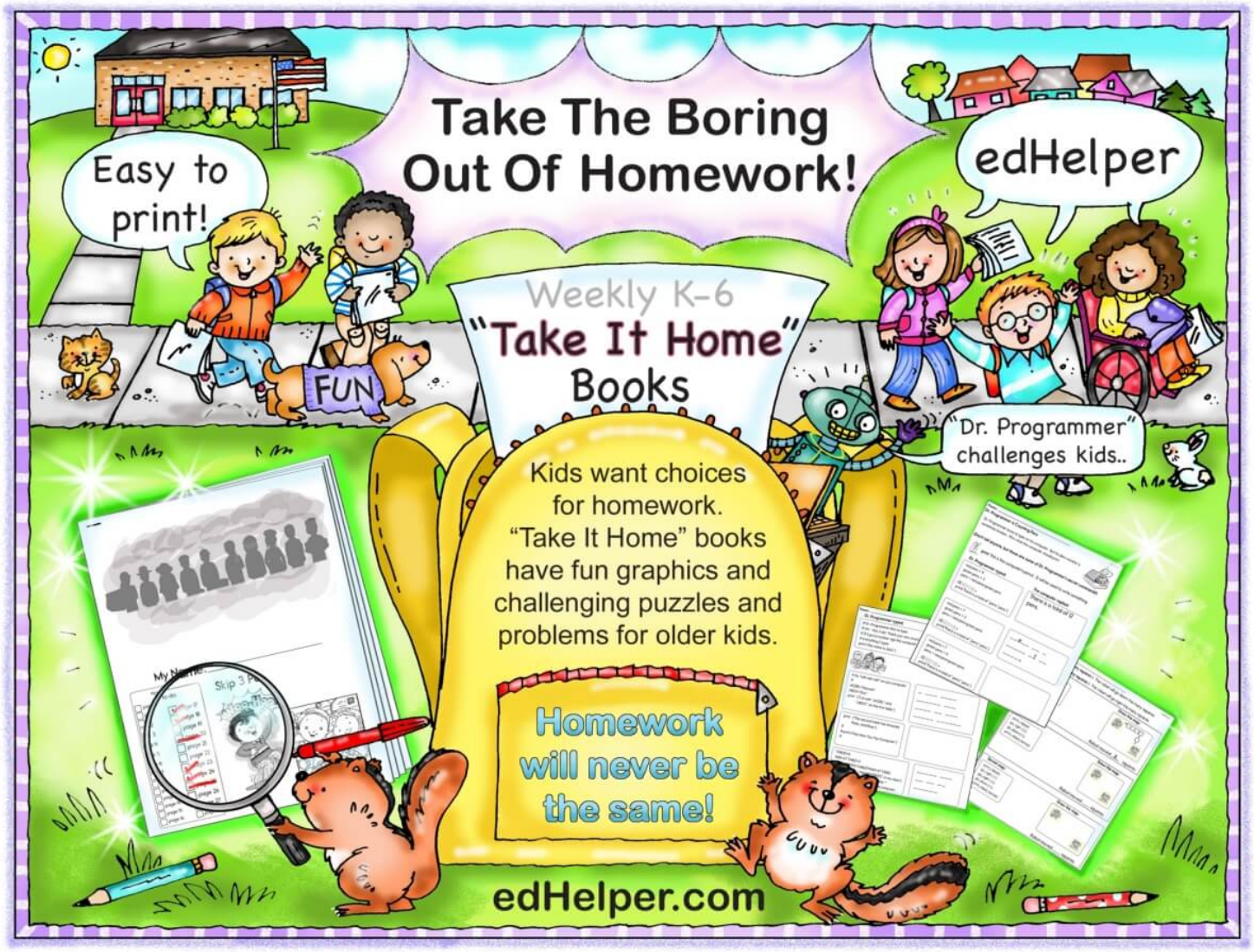
Take The Boring Out Of Homework!
Easy to print!
edHelper
Weekly K-6
"Take It Home" Books
FUN
"Dr. Programmer" challenges kids..
Kids want choices for homework. "Take It Home" books have fun graphics and challenging puzzles and problems for older kids.
Homework will never be the same!
edHelper.com