Name: _____

Copy each letter to the right of the letter.

c c c c c c c

Think of a word that starts with the letter c. Write the word in cursive two times.

Word clues: Search through the words to help with the missing letters in the next section!

checkwremchexercise

becausesandwichcrayon

climatelramchexpect

Now fill in the missing letters.

be ause

limate

h c

w em

p t

ma

Name: _____

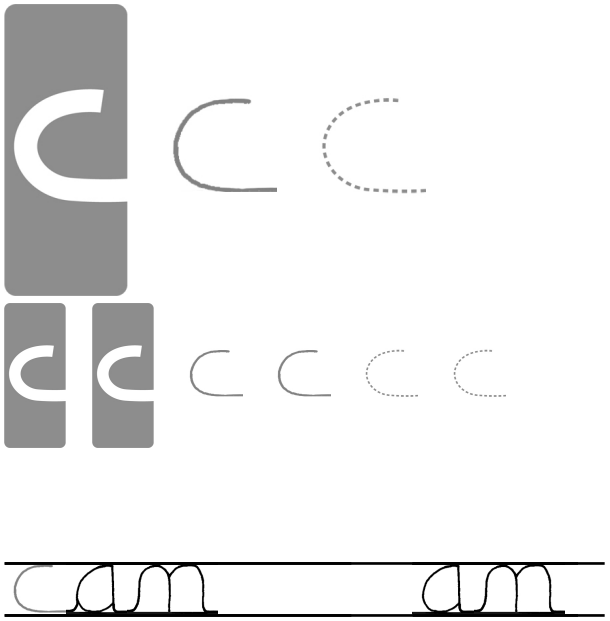

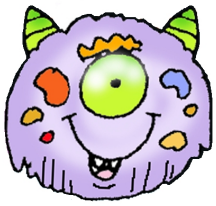

On Be Humble Day Rose cleaned her room. She found 25 ribbons. She put them in stacks of 5. How many stacks did she make?

Read the topic. Try to make it better. The first one is done for you.

Topic: airplanes

1. what to pack in a carry-on bag

2. _____

Divide these words into syllables.

unusual	_____	crept	_____
damp	_____	necessary	_____
bring	_____	minus	_____
hotel	_____	belong	_____
lately	_____	artificial	_____

Insert punctuation marks into this sentence.

My dog greeted me with, Woof! when I walked in the door.

If ☐ = 7, then ☐ - 2 = _____

$$\begin{array}{r} 21 \\ 18 \\ +\ 60 \\ \hline \end{array}$$

Name: _____

catch catch

atch

gigantic gigantic

igantic

tragic tragic

magic

coat coat

oat

sticks sticks

ticks

Name: _____

Copy each letter to the right of the letter.

a a a a a a a

Think of a word that starts with the letter a. Write the word in cursive two times.

Word clues: Search through the words to help with the missing letters in the next section!

clashstaimaumtmamefflat

faultgraimstackcomealant

mamhospitalactorcageat

Now fill in the missing letters.

hospit l

umt

mt

co

m m

s i

gl

lt

l l

m m

c s

a

Name: _____

a a a

a a a a a a

apart part

Choose the word that best completes the sentence.

Did you taste (there/their) chocolate chip cookies?

Robert and his father made coleslaw. They used six and three-fourths cups of cabbage, one cup of carrots, and a third of a cup of onions. How many cups of coleslaw did they make?

Can you draw ONE line going through ALL the circles? Your line can go left, right, up, or down. It cannot go diagonally. Your line cannot cross over any part of the line you have already drawn.
You MUST TURN in a BLACK circle. Do NOT TURN in a WHITE circle.

The first puzzle shows a correct line going through all the circles.

Example:

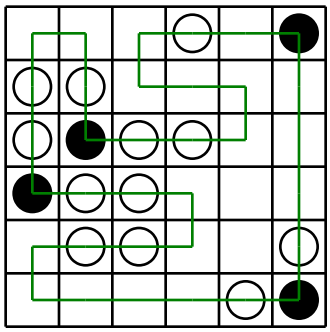

Finish the line:

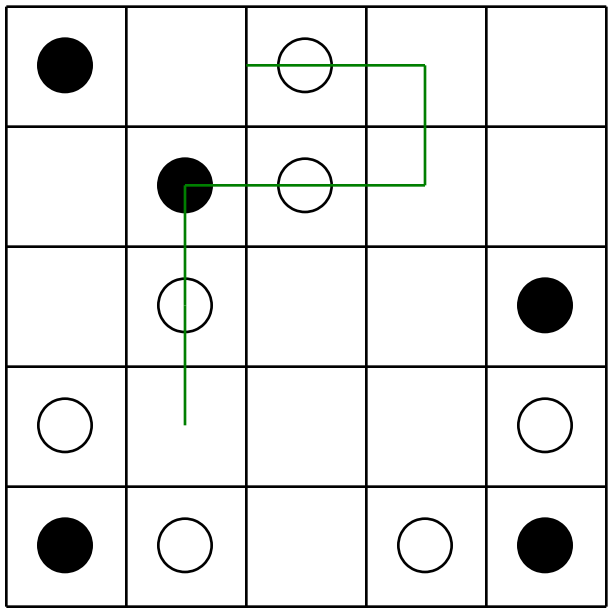

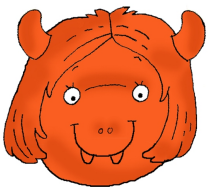

Write the number with 4 ones and 3 thousands.

_____

Name: _____

catch catch

atch

gigantic gigantic

igantic

tragic tragic

magic

coat coat

oat

sticks sticks

ticks

Name: _____

Copy each letter to the right of the letter.

d d d d d d d

Think of a word that starts with the letter d. Write the word in cursive two times.

_____

_____

Word clues: Search through the words to help with the missing letters in the next section!

railroad bridge dock pound

lizard bird sled child ditch

weed dry use dark mend

Now fill in the missing letters.

my bin se ok

bes po iza

ak se mai ma we

Name: _____

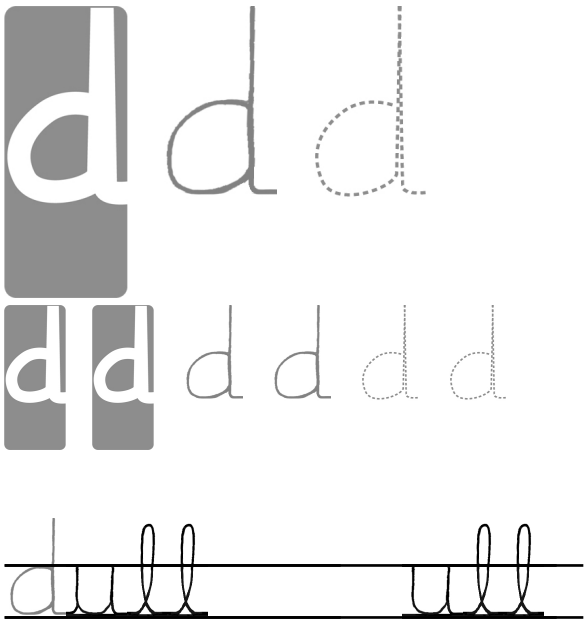

Alex bought 4 flags. Each flag cost 1 quarter and 3 pennies. How much did he spend in all?

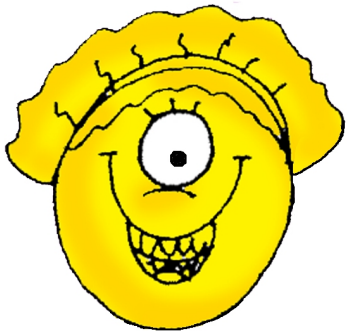

$$\begin{array}{r} 62 \\ -\ 48 \\ \hline \end{array}$$

What Words? Your Words!

Fill in the boxes with letters to make words. Each box is worth points. Earn points by filling in as many boxes as you can. Sum up the points you earn for each word.

Make a Word	Sum
F R A M E (1 2 4 8 14)	7
I (1 2 4 6 8 14)	
H (1 2 4 6 8 12 18)	
P A (1 2 4 6 12 18)	

Make a Word	Sum
H O (1 2 6 10 16)	
P I (1 2 4 6 12 18)	
C R (1 2 4)	
O (1 2 4 8 12 18 24)	

Circle the largest number.

314 437 413

354 396 390

46 - 2 = _____

- yuong
- young
- yuhg
- yong

Name: _____

catch catch

atch

gigantic gigantic

igantic

tragic tragic

magic

coat coat

oat

sticks sticks

ticks

Name: _____

Copy each letter to the right of the letter.

g g g g g g g

Think of a word that starts with the letter g. Write the word in cursive two times.

Word clues: Search through the words to help with the missing letters in the next section!

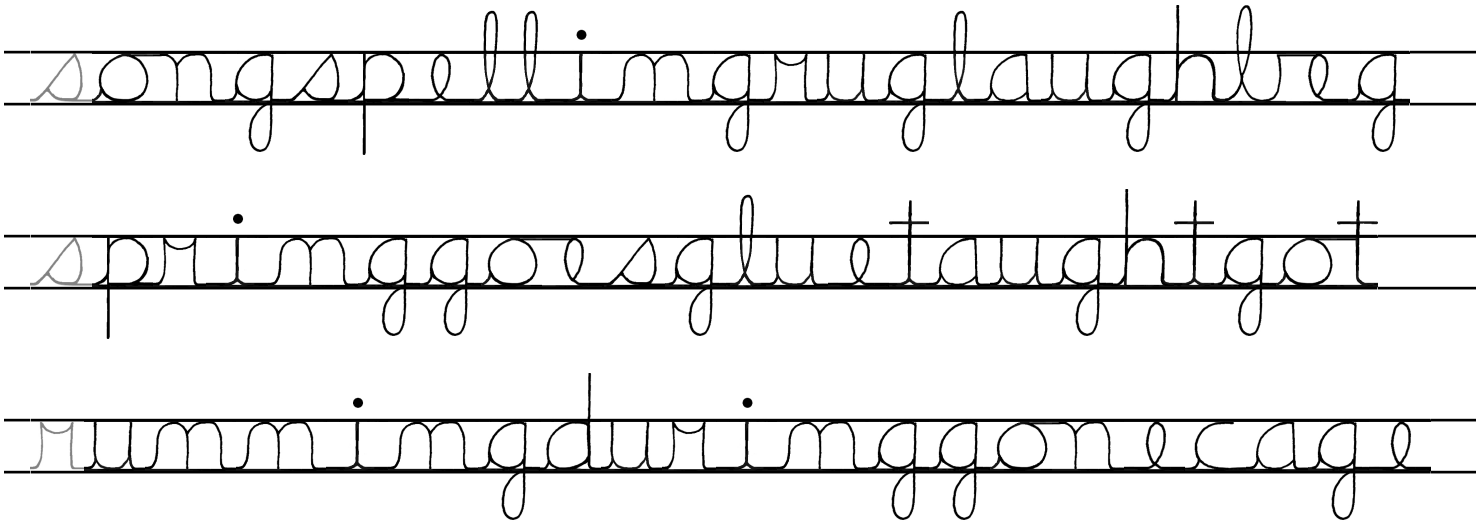

Now fill in the missing letters.

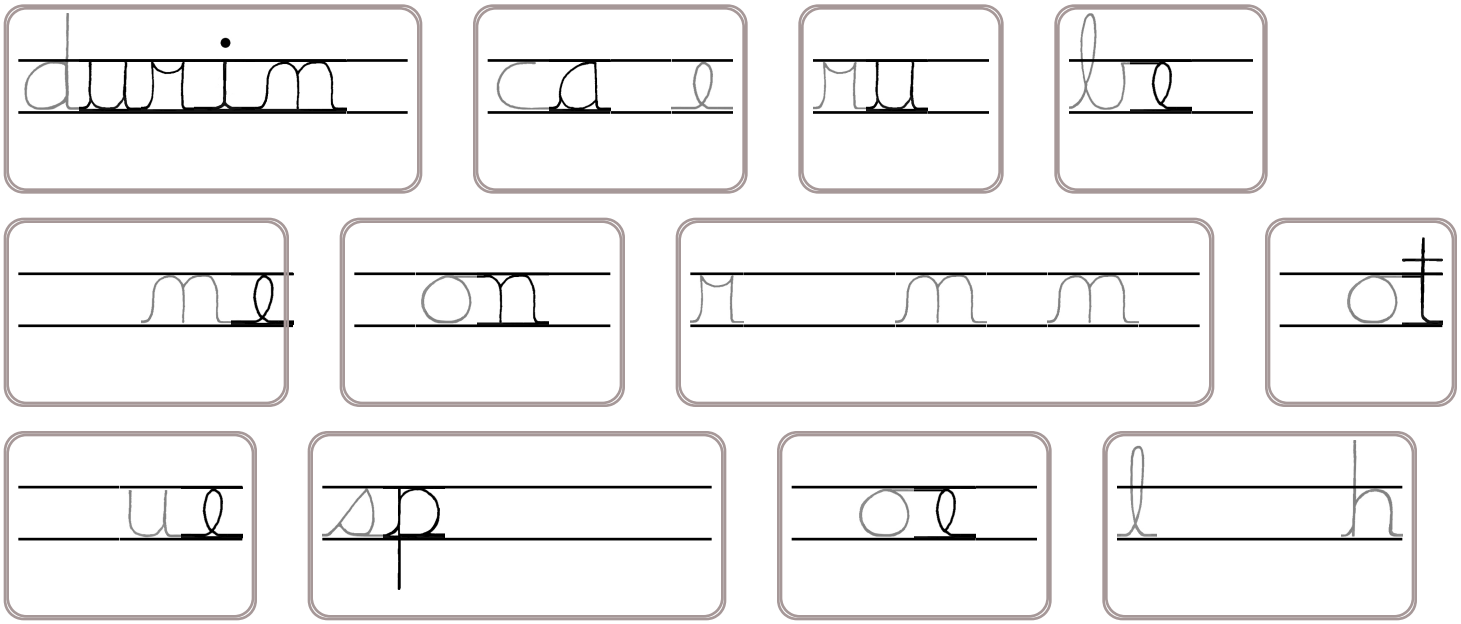

Name: _____

g g g

g g g g g g

grand rand

Circle the word that best completes the sentence.

I am not sure (wear/where) I will be, so please text me when you get to the concert.

On the line, write whether the group of words is a sentence or a run-on.

If at first you don't succeed, try again then you might succeed.

_____

Share 15 equally among 3.

_____

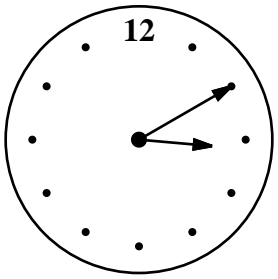

current time (pm)

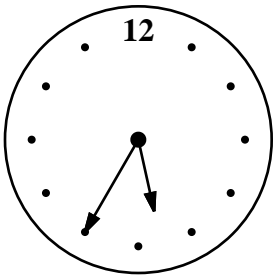

time party starts (pm)

How long until the party? _____

There are five cars parked in a row exactly the same distance from each other. The first car is 33 inches from the second car. The first car is 66 inches from the third car. How far is the fifth car from the second car?

_____

Fill in the blanks with these numbers:
1, 3, 1

	0	
	3	
+	1	
	5	4

Fill in the blanks with these numbers:
3, 9, 6

	1	
	7	0
+	1	
		9

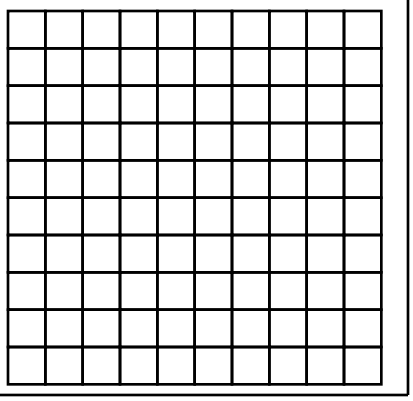

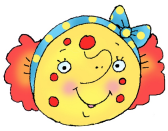

Color $\frac{63}{100}$.

word root **ab** can mean **away** **abnormal, abrupt**

Name: _____

catch catch

atch

gigantic gigantic

igantic

tragic tragic

magic

coat coat

oat

sticks sticks

ticks

Name: _____

Copy each letter to the right of the letter.

h h h h h h h

Think of a word that starts with the letter h. Write the word in cursive two times.

Word clues: Search through the words to help with the missing letters in the next section!

choose sheep whisker shirt

finish light hill which hid

dought teeth whistle hardly

Now fill in the missing letters.

whic	lig t	d u	id
istl	s e	i l	t t
ly	w sker	c o	

Name: _____

h h h

h h h h h h

harm arm

Write the hidden word. Start at one letter and then move either left or right.

R D T O W A

_____

Fill in the boxes so each line equals 16.

16
19 - ☐
☐ x 8
32 ÷ ☐
(☐ + 2) - ☐

How many pints are equal to 2 gallons?

_____

How many hours are in one day?

_____

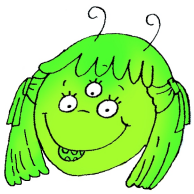

What is the value of the BIG digit?

92,**3**98

_____

What are the first four multiples of 9?

_____

$$\begin{array}{r} 91 \\ -\ 65 \\ \hline \end{array}$$

Color in $\frac{3}{4}$ of the rectangle.

Which is larger, 0.1 or 2?

_____

Name: _____

catch catch

atch

gigantic gigantic

igantic

tragic tragic

magic

coat coat

oat

sticks sticks

ticks

Name: _____

Copy each letter to the right of the letter.

t t t t t t t t

Think of a word that starts with the letter t. Write the word in cursive two times.

_____

_____

Word clues: Search through the words to help with the missing letters in the next section!

apartfountainstorewrite

secretcomfortnoticecart

excellentwantingforest

Now fill in the missing letters.

comfor

wri e

sec

ca

f es

s o

a a

o ic

fo m m

Name: _____

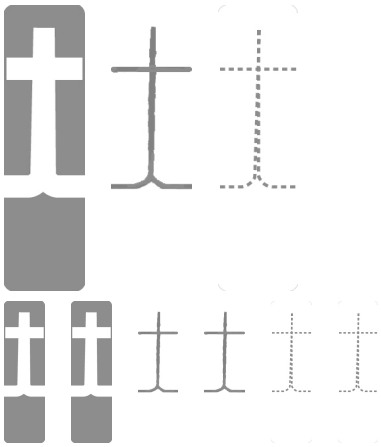

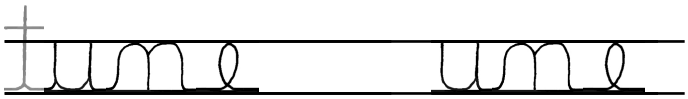

On the line, write whether the group of words is a sentence or a run-on.

Jack is a dog, a Labrador Retriever.

_____

The month before me has thirty-one days. The month after me has thirty-one days. What month am I?

March

September

August

May

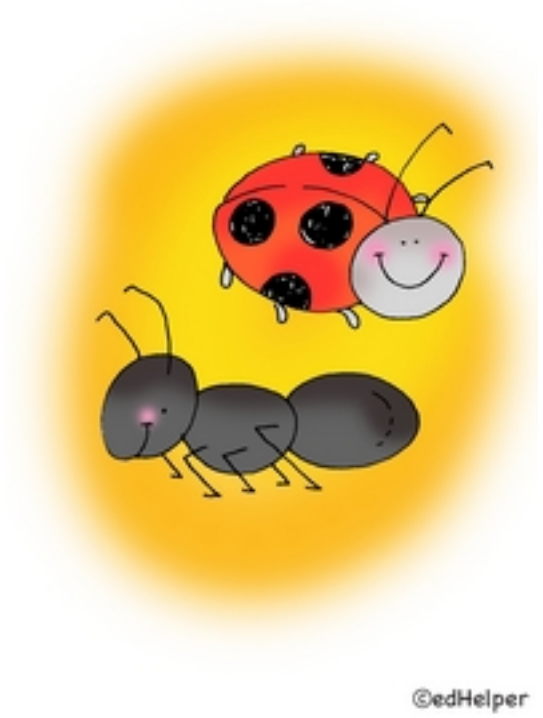

Write four words to describe these insects.

1. _____

2. _____

3. _____

4. _____

Use one or more of these words also:

black	happy
	smiling
small	dotted

Write a sentence to describe the picture.
Use some of the above words.

_____

_____

_____

Name: _____

catch catch

atch

gigantic gigantic

igantic

tragic tragic

magic

coat coat

oat

sticks sticks

ticks

Name: _____

Copy each letter to the right of the letter.

p p p p p p p

Think of a word that starts with the letter p. Write the word in cursive two times.

Word clues: Search through the words to help with the missing letters in the next section!

pray pot pow erlump spoon

stamp pink place put copy

pack lamp pest stop sprain

Now fill in the missing letters.

_ e s t	_ a c k	_ u t	s _ r _ i
s _ o	b _ u	s _ o	c _ o
p _ m	_ l _ e	_ l _ m	s _ m

Name: _____

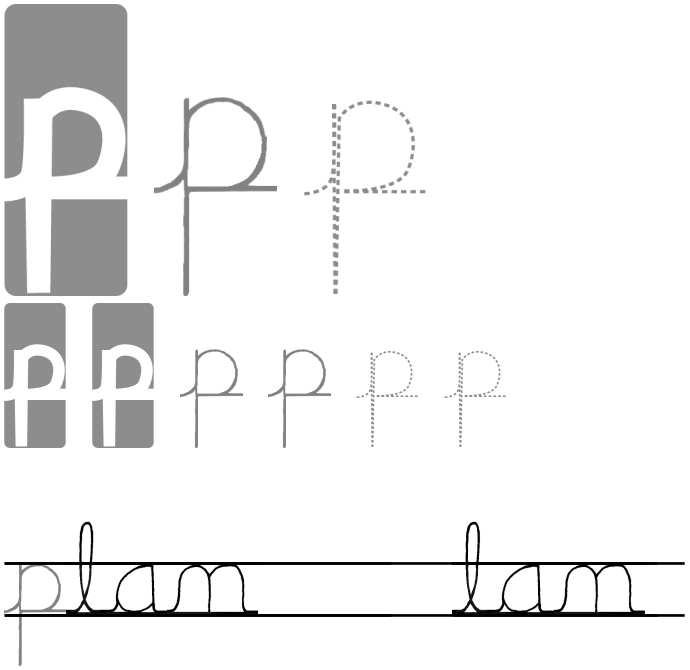

What number is ten thousand more than 8,330?

_____

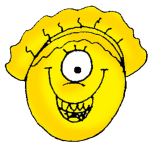

Mr. and Mrs. Walker's children each made five cards. They sent the cards on Forget Me Not Day. Mr. and Mrs. Walker have two children. How many cards did they make in all?

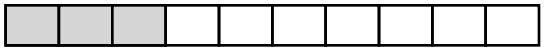

Write the shaded part as a decimal.

_____

Fill in the missing fraction.

$\frac{2}{8}$, _____ , $\frac{4}{8}$, $\frac{5}{8}$

Fill in the blanks with these numbers:
5, 3, 7

$$\begin{array}{r} \square\ 2 \\ +\ 5\ \square \\ \hline 8\ \square \end{array}$$

Fill in the blanks with these numbers:
8, 2, 4

$$\begin{array}{r} \square\ 2 \\ +\ 6\ \square \\ \hline \square\ 6 \end{array}$$

How many seconds are in one minute?

_____

The factors of 20 are ____ 2 ____ ____ 10 ____

Circle the odd number.

9 4 18 14

2 20

$$\begin{array}{r} 19 \\ +\ 50 \\ \hline \end{array}$$

Round 378 to the nearest hundred.

_____

Add the correct end punctuation for this sentence.

How do you punctuate this sentence

Circle the relative adverb.

This is the school where I used to have speech classes.

Name: _____

catch catch

atch

gigantic gigantic

igantic

tragic tragic

magic

coat coat

oat

sticks sticks

ticks

Name: _____

Copy each letter to the right of the letter.

e e e e e e e

Think of a word that starts with the letter e. Write the word in cursive two times.

Word clues: Search through the words to help with the missing letters in the next section!

elsetesttakemoteabready

strawberrybregammeithem

donkeyoftemwelldoescute

Now fill in the missing letters.

abr ady

w ll

meith

b m

trawb rr

el

do

o t

m t

ta

Name: _____

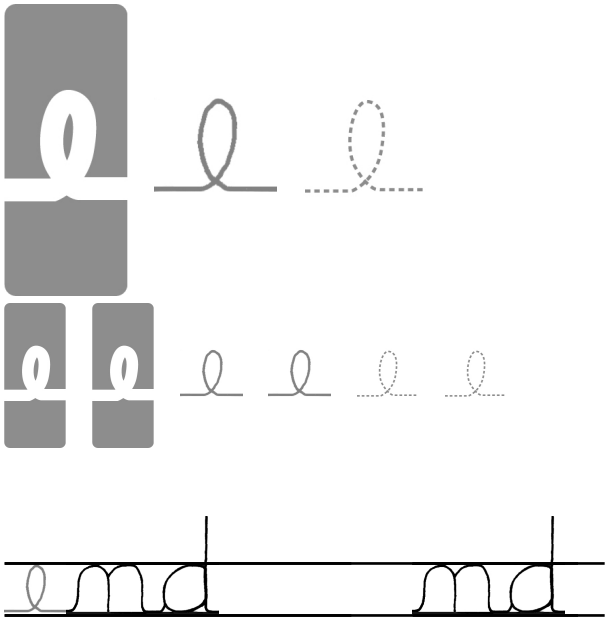

Which reference material would you consult to find the answer to this question?

What are three antonyms for the word disagreement?

_____

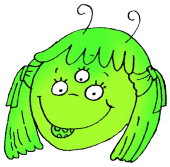

Which reference material would you consult to find the answer to this question?

How do you pronounce the word disseminate?

_____

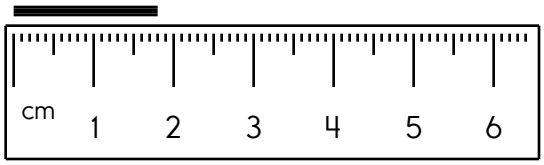

Write the length in centimeters.

_____

How many days are in October?

_____

$9\overline{)54}$

What are 27 tens equal to?

_____

Write 985 in expanded notation.

_____

Alex and his father made a bird feeder. The post was 42 inches tall. How many feet tall was it?

$7\overline{)14}$

$2\overline{)14}$

The number 47 is an odd number. Write an odd number less than .

_____

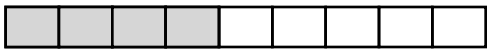

Write a fraction to represent what is shaded.

_____

Name: _____

catch catch

atch

gigantic gigantic

igantic

tragic tragic

magic

coat coat

oat

sticks sticks

ticks

Name: _____

Copy each letter to the right of the letter.

l l l l l l l l

Think of a word that starts with the letter l. Write the word in cursive two times.

_____

_____

Word clues: Search through the words to help with the missing letters in the next section!

plusmailroadlumchclaplost

calliftbailslamtwhale

slamdulldwellaloudhead

Now fill in the missing letters.

mai road

ift

amt

b i

ea

ou

s a

o t

d l

h e

u c

w e

Name: _____

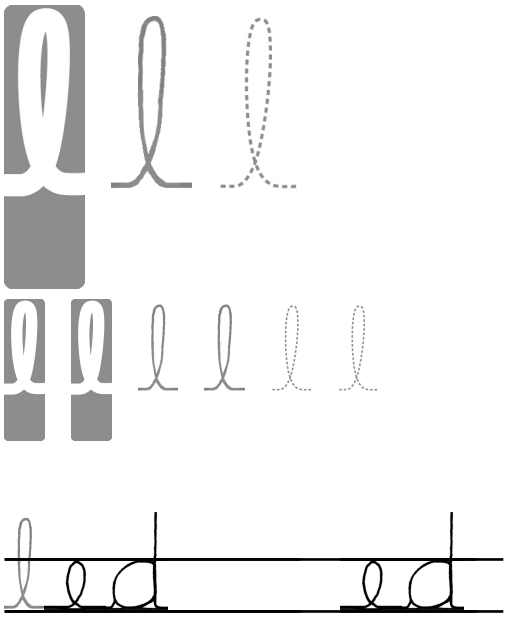

It is 80 degrees Fahrenheit outside. What would you wear if you are going outside?

_____

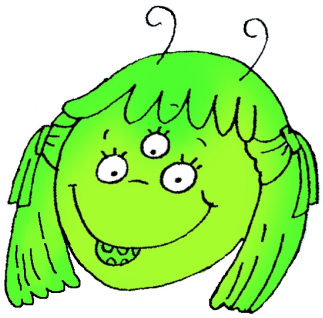

Do you use A.M. or P.M. to write the time you eat dinner?

_____

Write the number for one thousand thirty-eight.

_____

Adam and his father went to the D-Day program. They drove 25 miles to the theater. After the program they drove 7 miles to visit Adam's uncle. After the visit, they drove 17 miles home. How many miles did they drive in all?

$$\begin{array}{r} 97 \\ -\ 22 \\ \hline \end{array} \qquad \begin{array}{r} 99 \\ -\ 24 \\ \hline \end{array}$$

List the first four multiples of 12.

_____ _____ _____ _____

Do you use A.M. or P.M. to write 9:00 in the morning?

_____

$$\begin{array}{r} 79 \\ -\ 18 \\ \hline \end{array}$$

Which is smaller, $\frac{3}{4}$ or $\frac{2}{4}$?

_____

Add the correct end punctuation for this sentence.

Do your grandparents live in your town

Add the correct end punctuation for this sentence.

Line up for the fire drill now

Name: _____

catch catch

atch

gigantic gigantic

igantic

tragic tragic

magic

coat coat

oat

sticks sticks

ticks

Name: _____

Copy each letter to the right of the letter.

f f f f f f f

Think of a word that starts with the letter f. Write the word in cursive two times.

_____

_____

Word clues: Search through the words to help with the missing letters in the next section!

fillfoodfriskyfacefloat

offutherfarmfaintfeel

fernyflagfinishfriend

Now fill in the missing letters.

ace | ood | er y | l g

o t | o | isk | mi h

i t | i e | el | ll

Name: _____

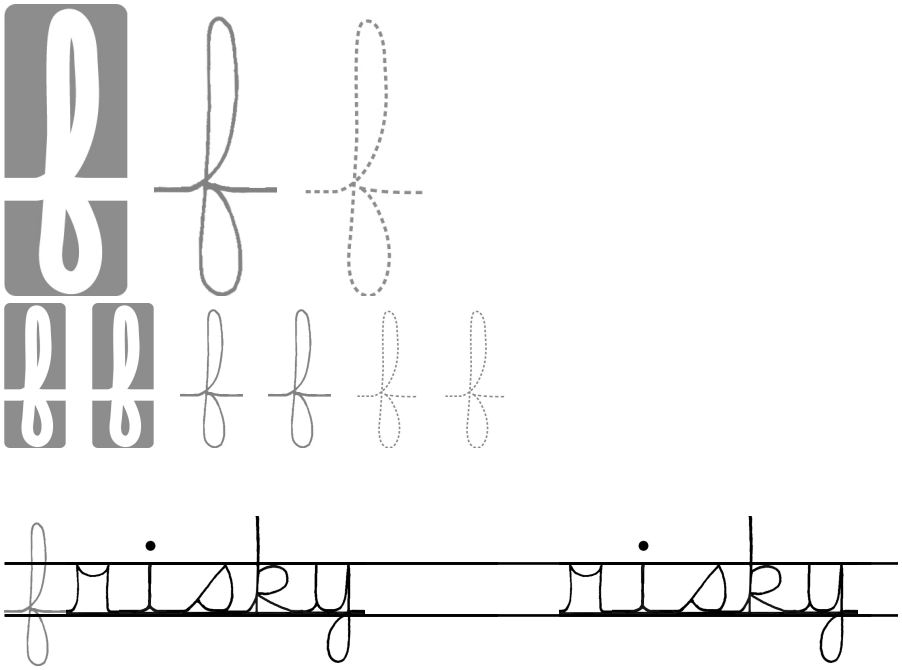

How many 7s are in 49?

_____

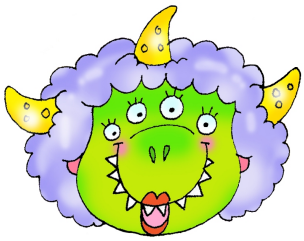

One side of a square measures five centimeters. What is the area of this square?

_____

What are 10 equal to?

_____

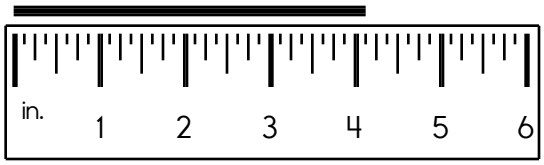

Write the length in inches.

_____

- ○ seveal
- ○ siveral
- ○ several
- ○ severel

Complete each analogy with the best word.

playground different drive

lunch is to cafeteria as

recess is to _____

airplane is to fly as

car is to _____

truth is to lie as

equal is to _____

Calculate the product of 6 and 7.

_____

Would you use a ruler or a yardstick to measure the length of your shoes?

_____

Circle the relative adverb.

I can't remember why we got extra homework.

What is the value of the 7 in 73?

_____

Name: _____

catch catch

atch

gigantic gigantic

igantic

tragic tragic

magic

coat coat

oat

sticks sticks

ticks

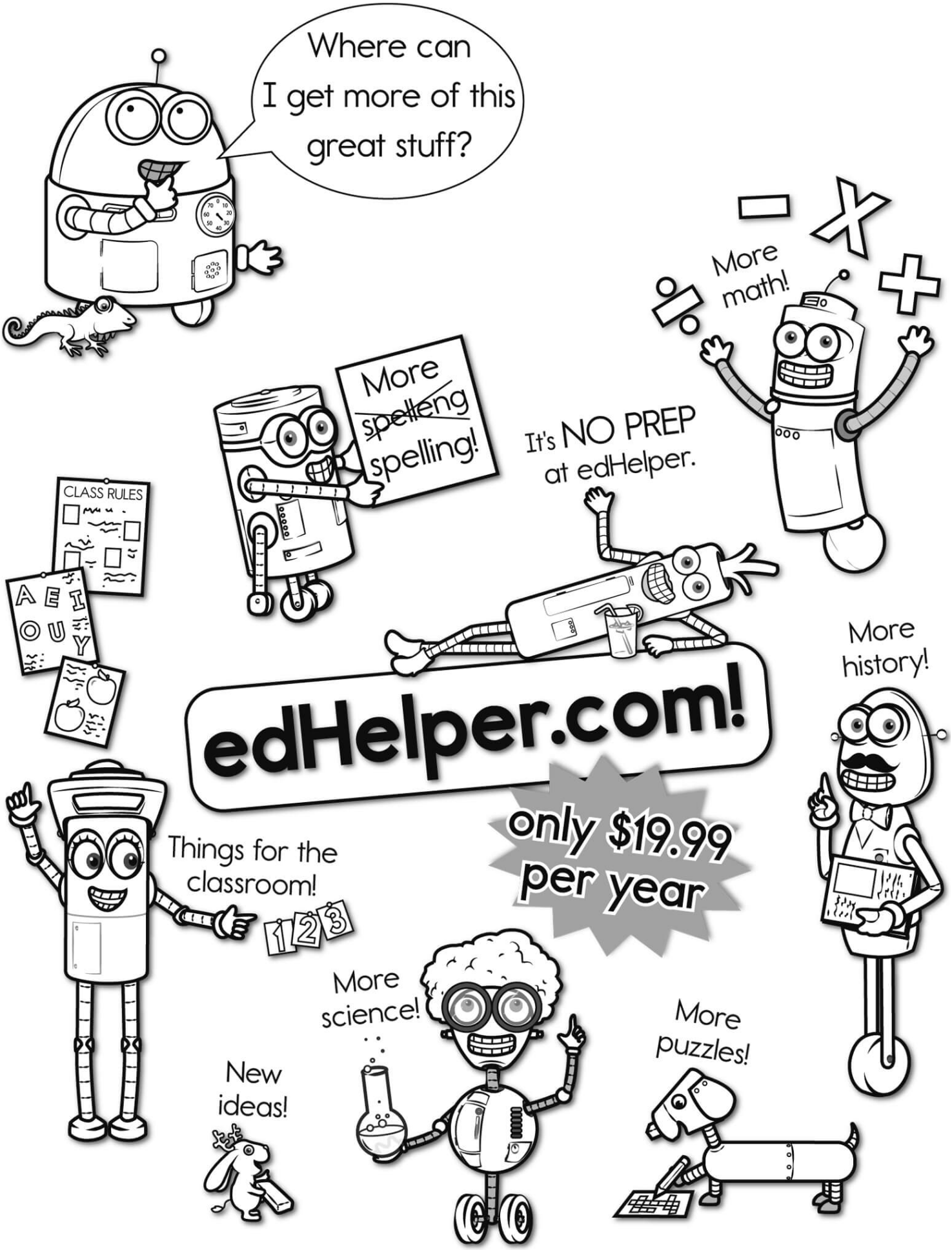
Where can I get more of this great stuff?
More math!
More spelling!
It's NO PREP at edHelper.
CLASS RULES
A E I O U Y
edHelper.com!
only $19.99 per year
More history!
Things for the classroom!
1 2 3
More science!
More puzzles!
New ideas!

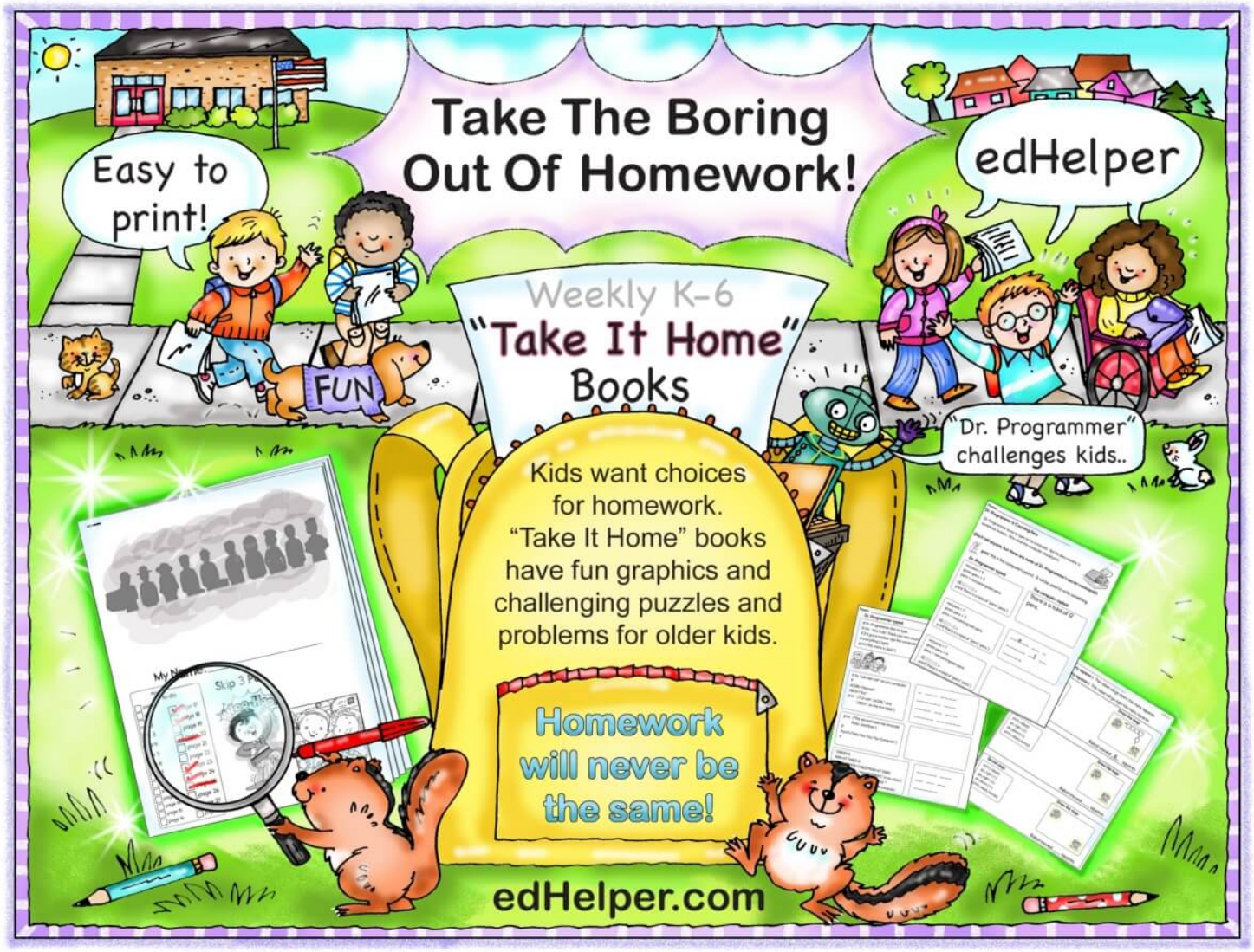
Take The Boring Out Of Homework!
Easy to print!
edHelper
Weekly K-6
"Take It Home" Books
FUN
"Dr. Programmer" challenges kids..
Kids want choices for homework. "Take It Home" books have fun graphics and challenging puzzles and problems for older kids.
Homework will never be the same!
edHelper.com