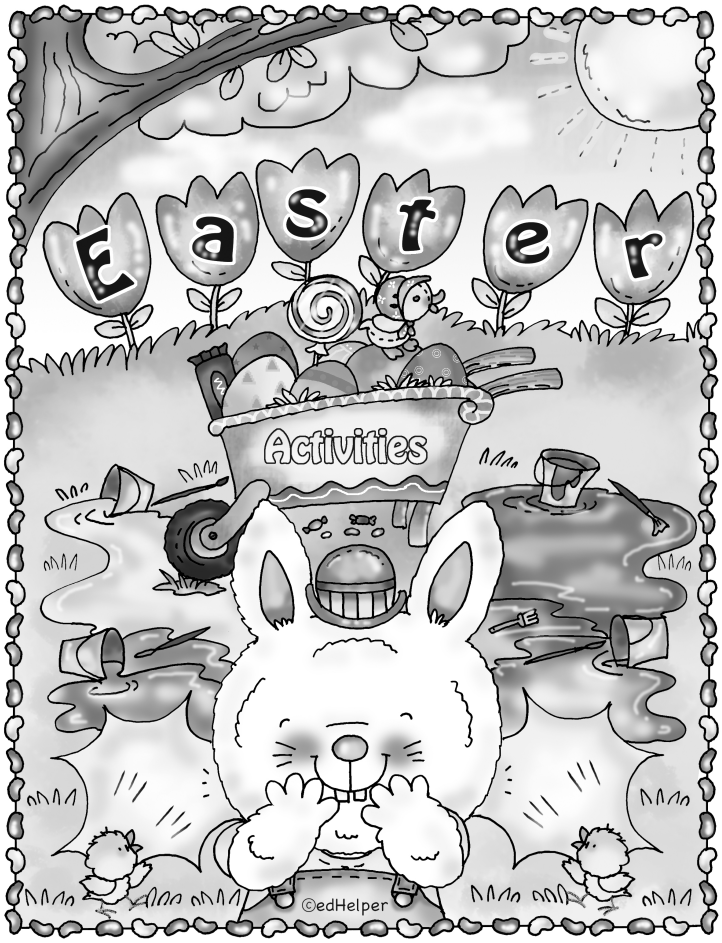

My Name:_____

Pick 23 to do:

- ☐ page 1
- ☐ page 2
- ☐ page 3
- ☐ page 4
- ☐ page 5
- ☐ page 6
- ☐ page 7
- ☐ page 8
- ☐ page 9
- ☐ page 10
- ☐ page 11
- ☐ page 12
- ☐ page 13
- ☐ page 14
- ☐ page 15
- ☐ page 16
- ☐ page 17
- ☐ page 18
- ☐ page 19
- ☐ page 20
- ☐ page 21
- ☐ page 22
- ☐ page 23
- ☐ page 24
- ☐ page 25
- ☐ page 26

Skip 3 Pages!

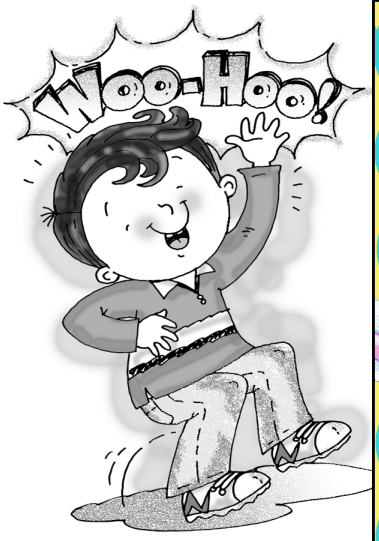

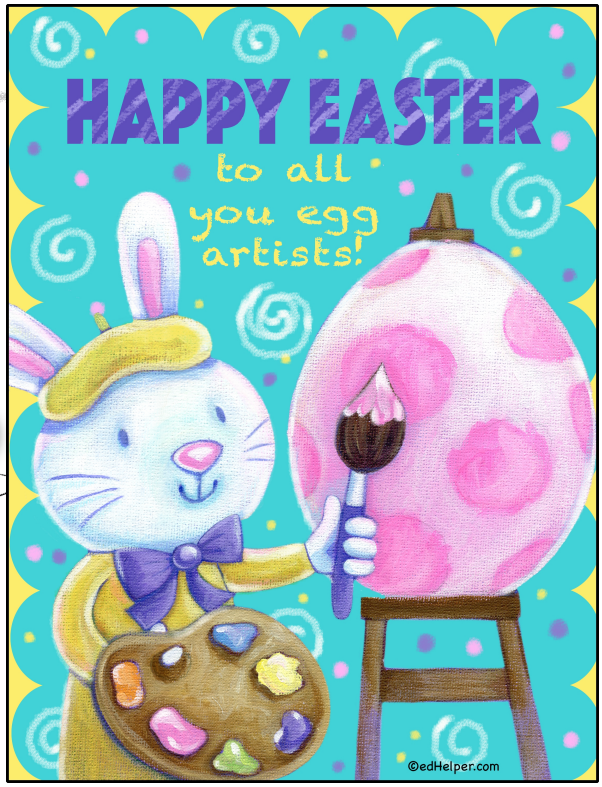

Easter: -follow the steps to draw the picture

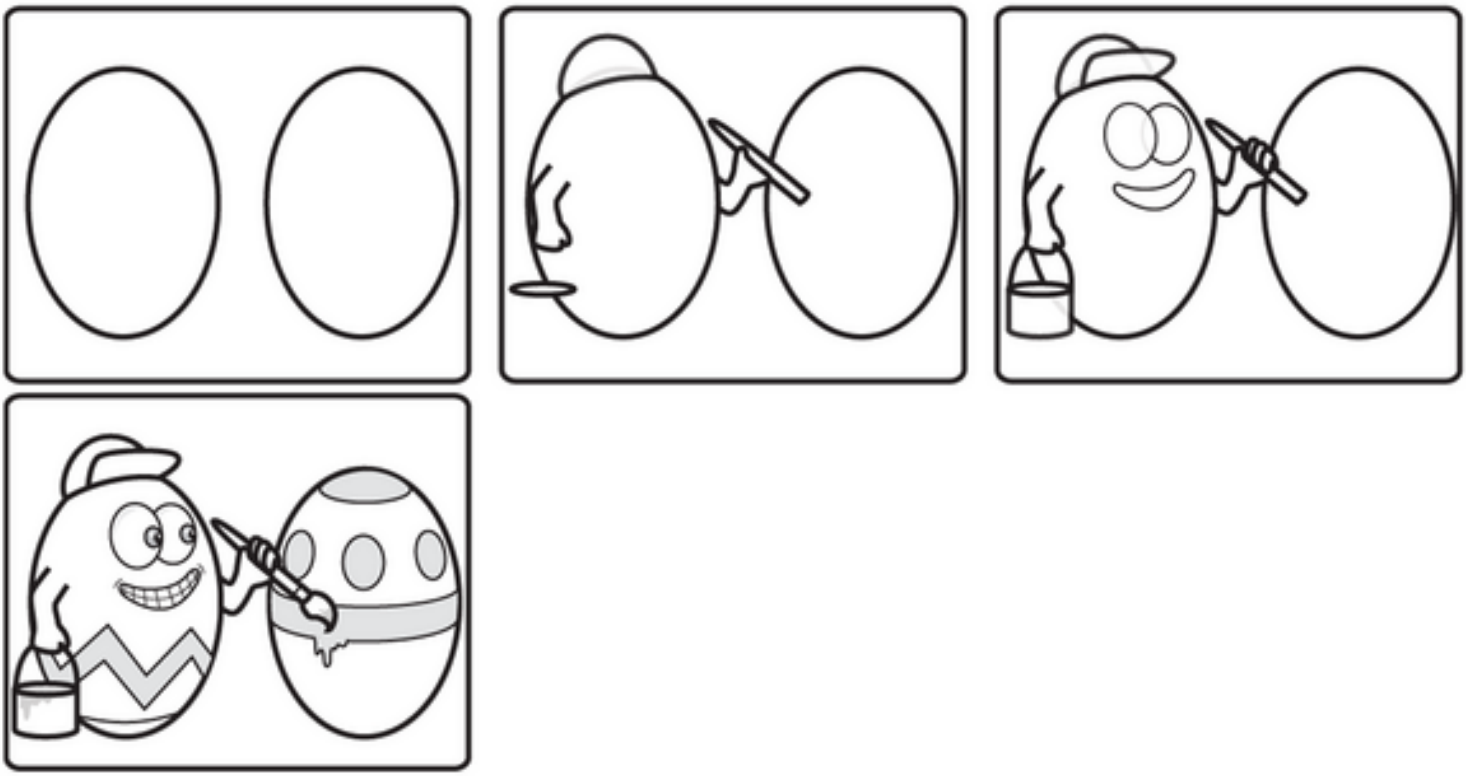

©edHelper.com

Name: _____

Each row, column, and box must have the numbers 1 through 4. The first box is done.

2	1		
3	4		
			1
			3

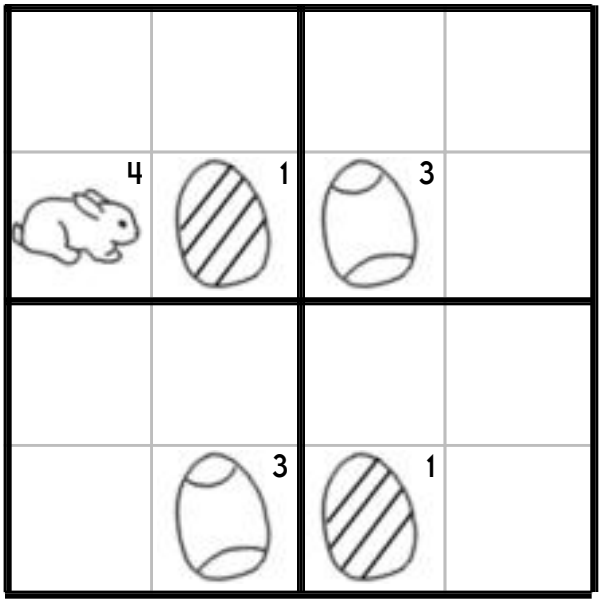

Each row, column, and box must have 4 different pictures.

Ponder the Picture of the Easter Egg Hunt

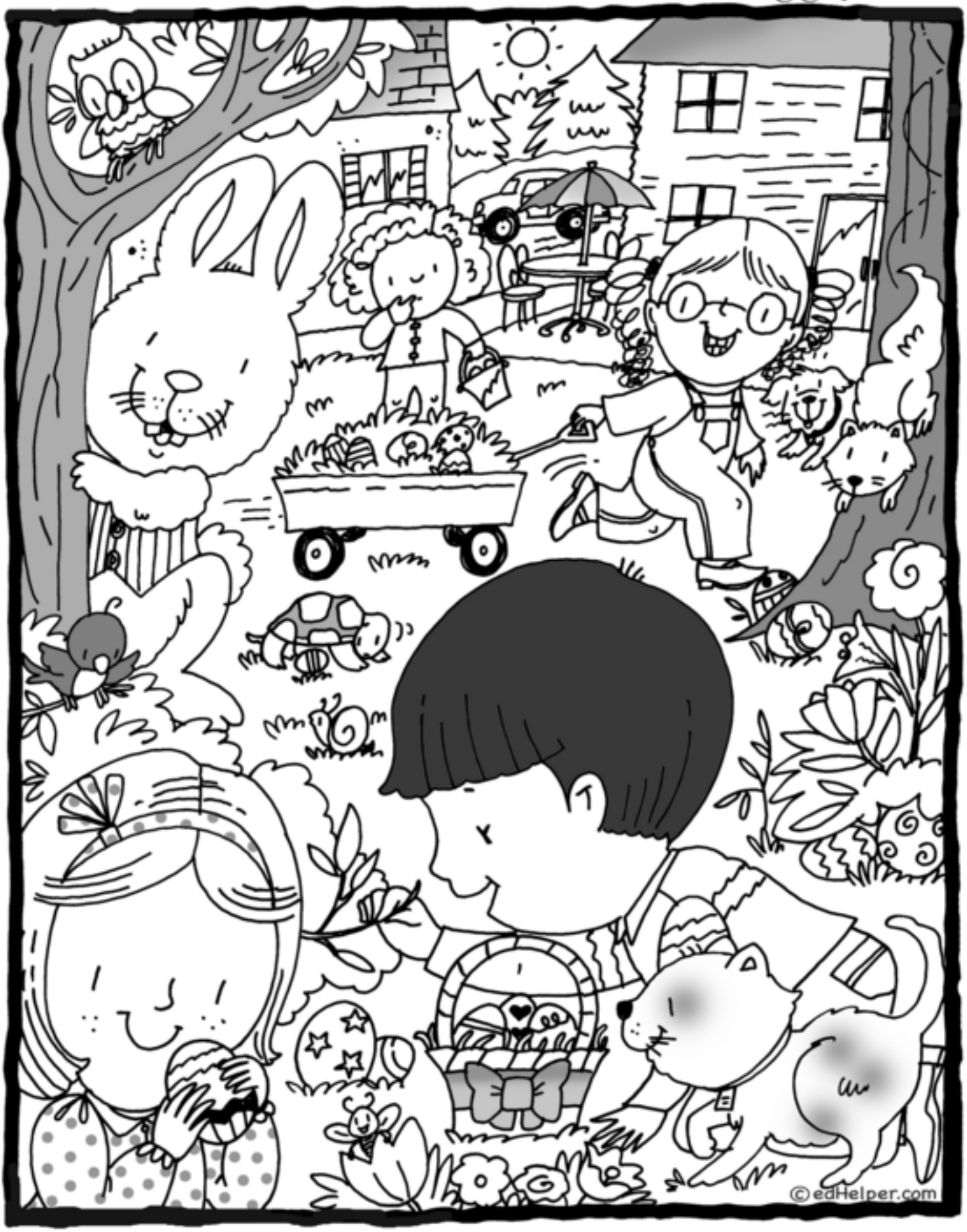

Name _____ 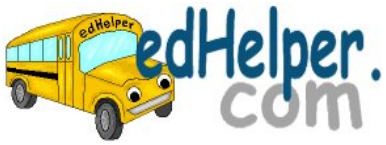

Date _____

1. Where do you see hidden eggs?

_____

_____

2. Where do you see eggs that have been found?

_____

_____

3. What are some patterns and shapes that are on the eggs?

_____

_____

4. Which animals have whiskers?

_____

_____

5. What is tied around a basket?

_____

6. What is being lifted up?

_____

7. What is being pulled?

_____

8. What things have wheels?

_____

9. What is on the patio?

_____

10. What animal is wearing clothes?

_____

11. What animals have collars?

_____

12. What is the largest animal here?

_____

13. What is the smallest creature here?

_____

14. What has bark?

_____

15. Who is barking?

_____

16. Who hid the Easter eggs?

_____

17. Who is holding an egg?

_____

18. Who is helping the boy look for eggs?

_____

19. Who is sitting in a tree?

_____

20. Who is running down a tree?

_____

Name _____ 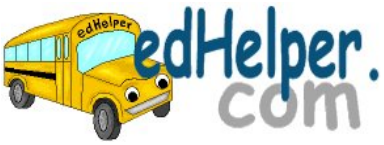

Date _____

21. Who has an egg beneath him?

_____

22. How many kids do you count?

_____

23. How many houses are here?

_____

24. How many windows with shutters do you see?

_____

25. How many eggs in all?

_____

Name_____

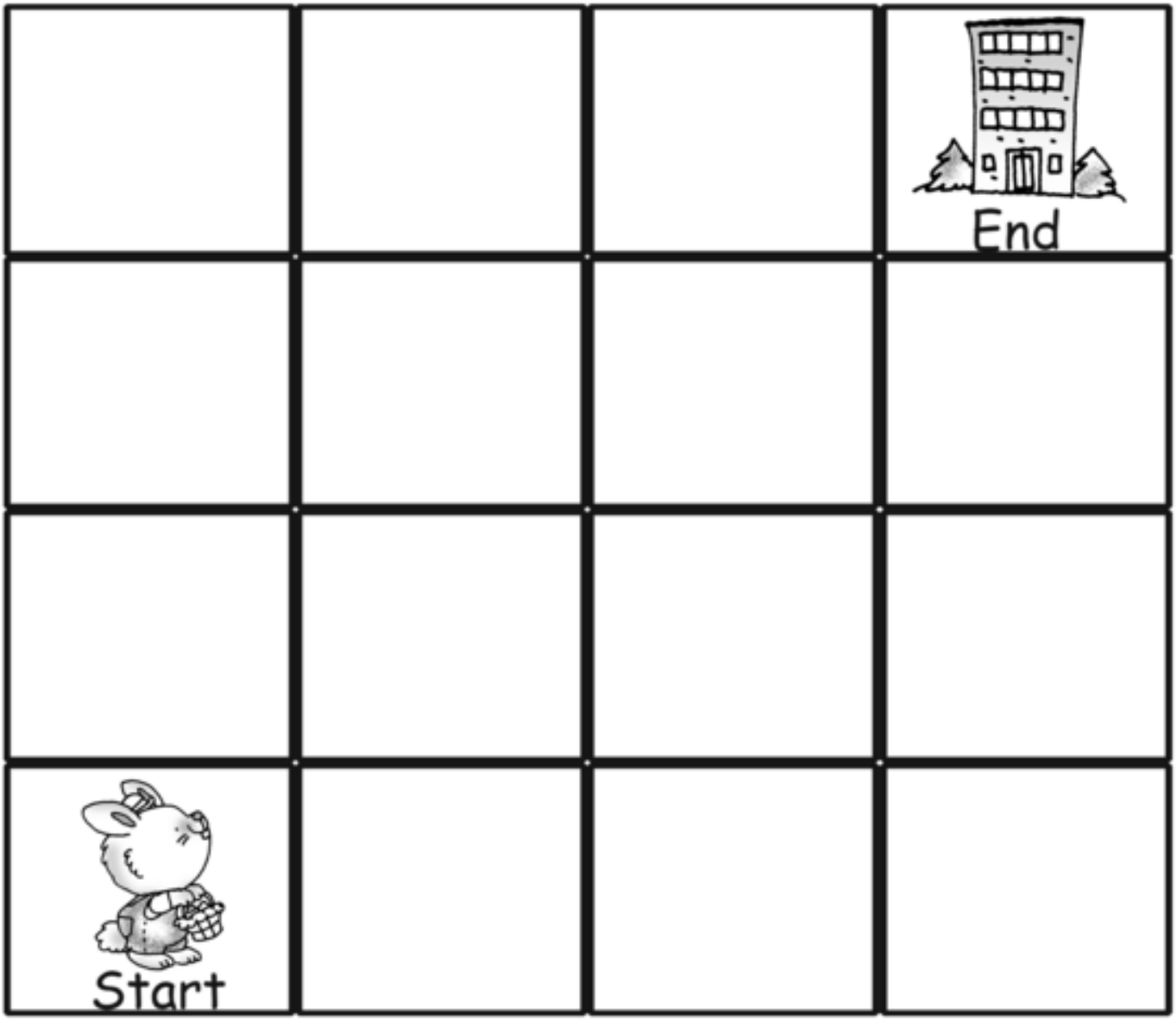

Follow the directions and color in the boxes to get the Easter Bunny to the apartments.

From "Start" go 1 right, 1 up, 1 left, 2 up, 1 right, 1 down, 2 right, and 1 up.

Bunny Business

Level: Easy

Learning Words

up
down
right
left

©edHelper

Name: _____

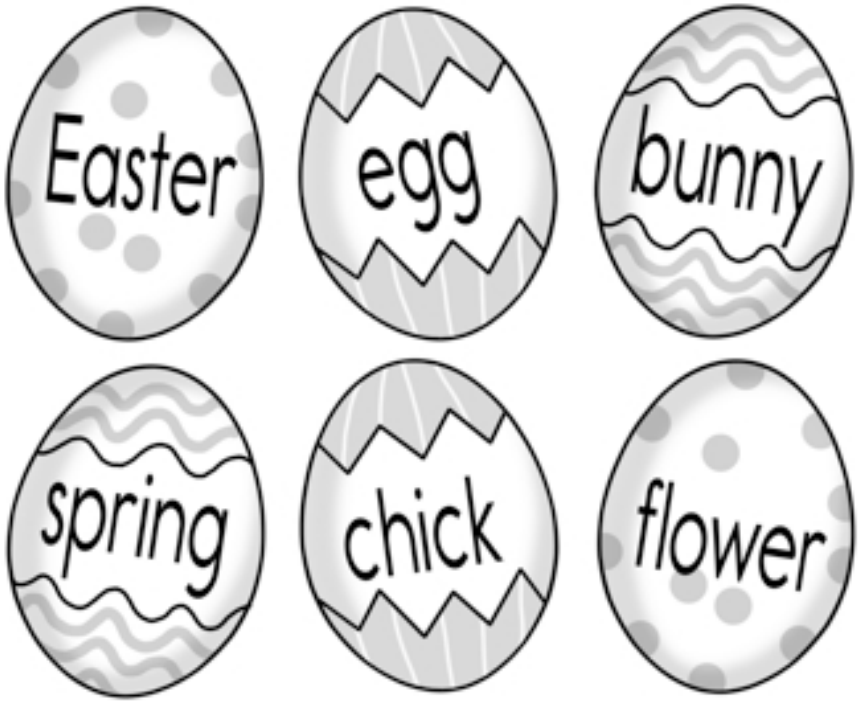

Write the words in alphabetical order.

1. _____
2. _____
3. _____
4. _____
5. _____
6. _____

©edHelper.com

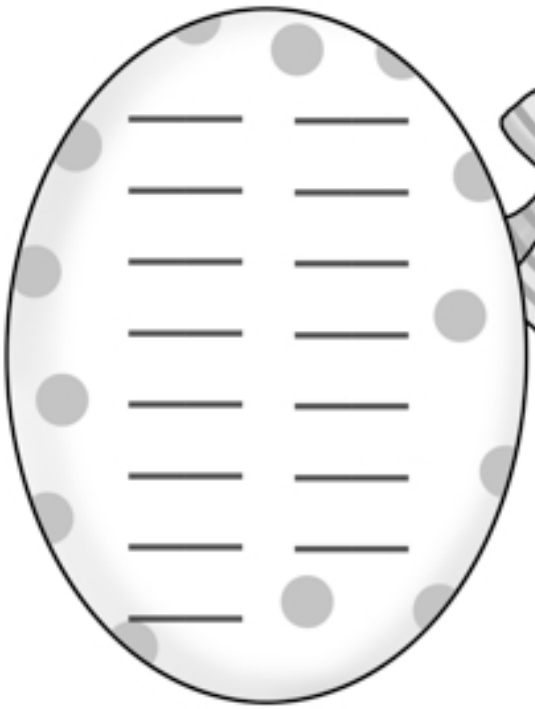

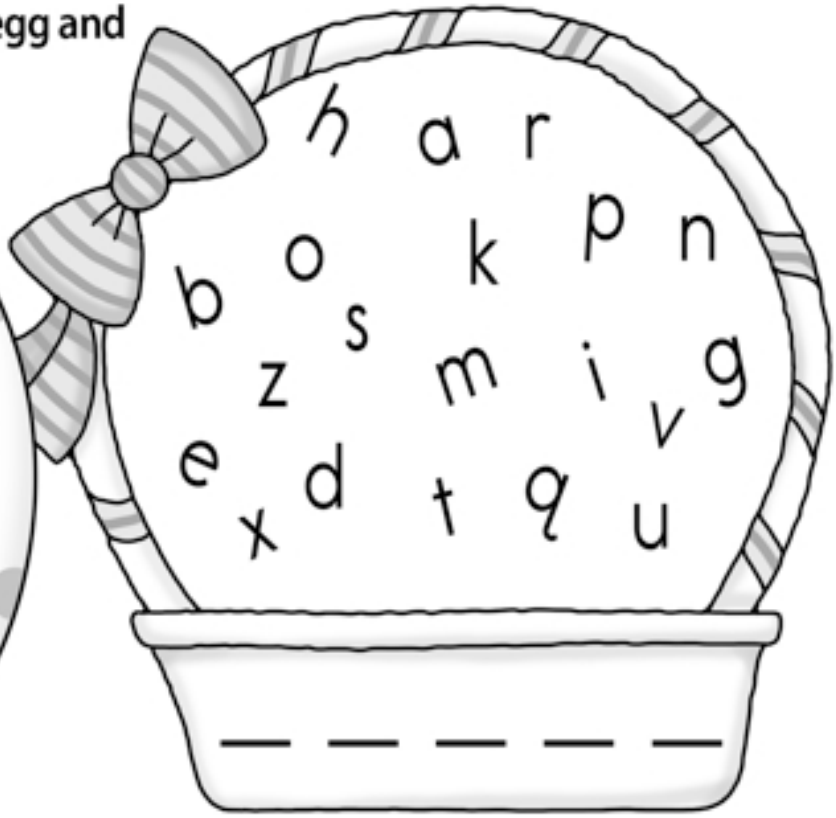

Write the consonants on the egg and the vowels on the basket.

Name: _____

Underline the words in the sentences that should be capitalized.

jessica olson is my best friend.

tuesday we went shopping at walmart.

mom gave me a stuffed bunny for easter.

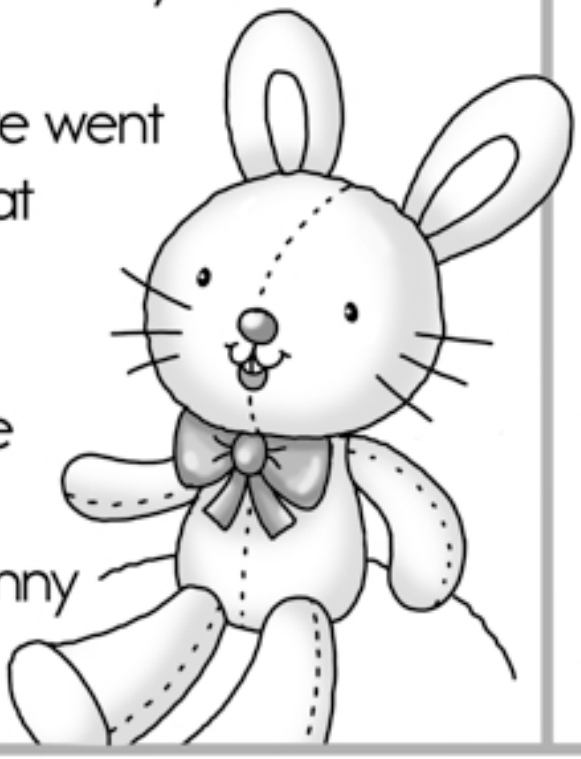

Write two adjectives that describe a stuffed Easter bunny.

soft run
them ear
smiley jump

_____

_____

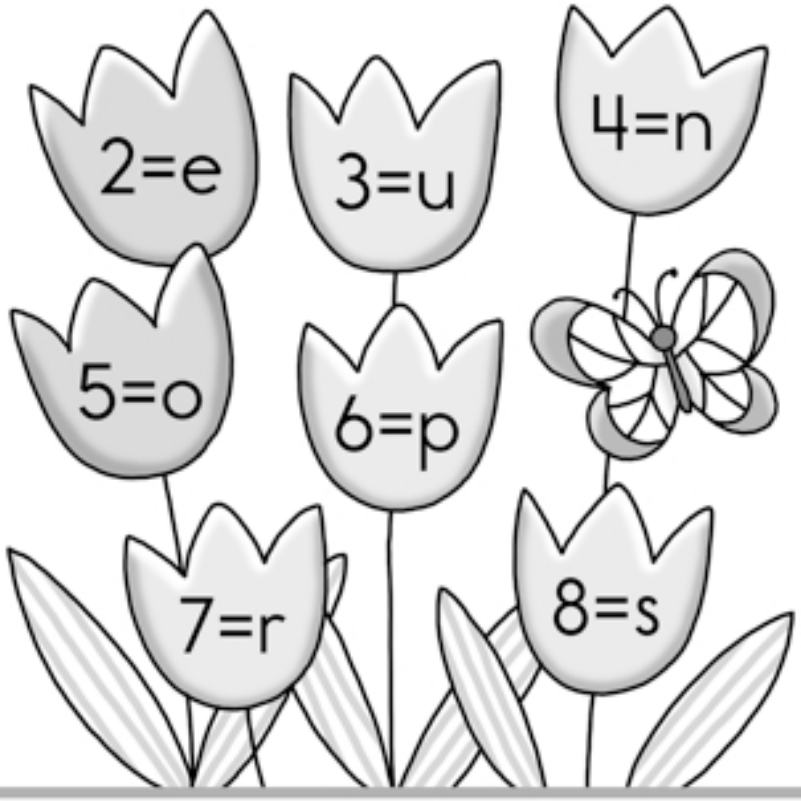

Use the code to finish the sentence.

Capitalize

_ _ _ _ _ _
6 7 5 6 2 7

_ _ _ _ _.
4 5 3 4 8

©edHelper.com

Name_____

EASTER BASKET

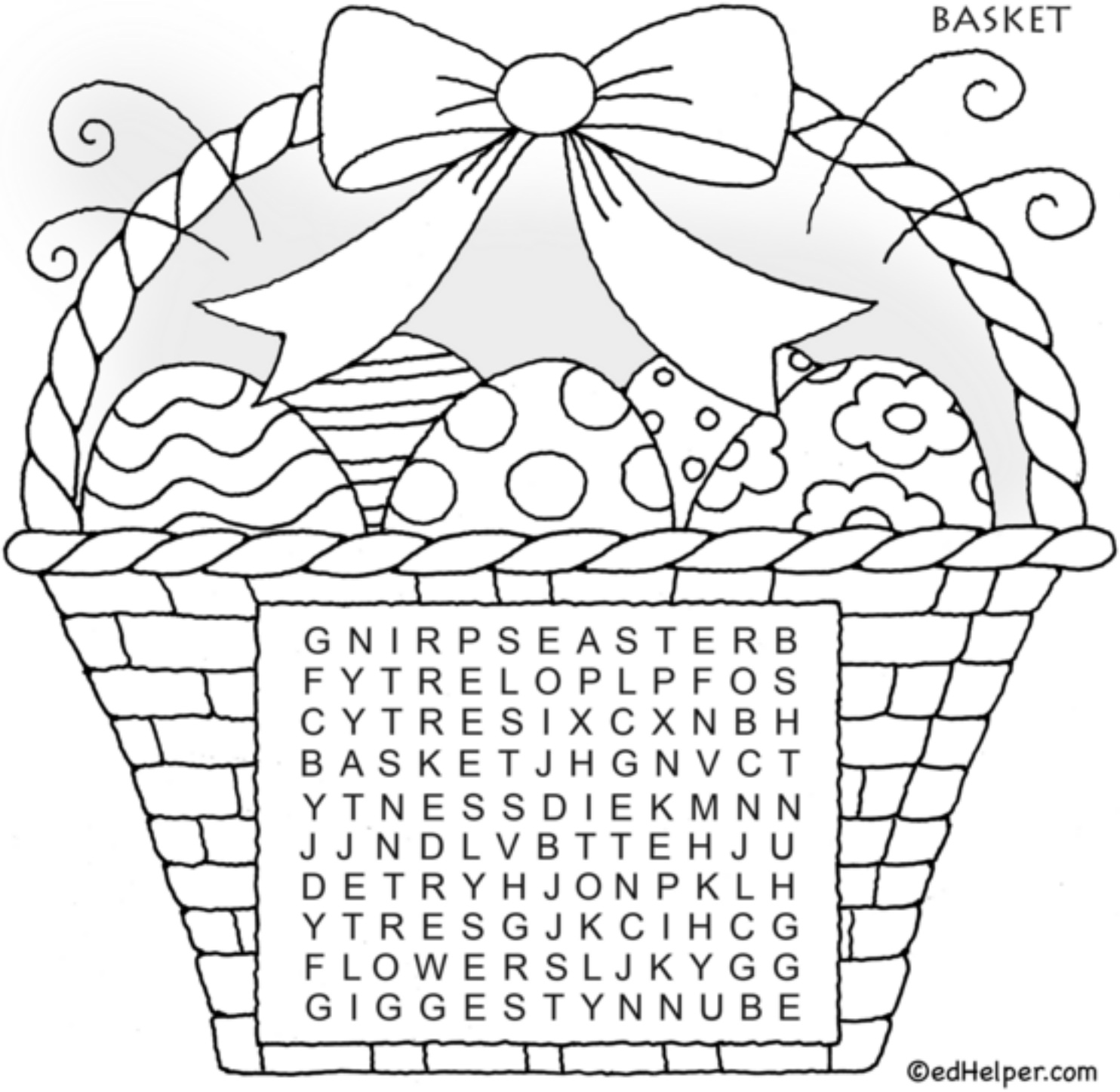

Here is an Easter basket word find. Circle the words below. Look up, down, across and diagonally.

CHICK
EGG
BUNNY
SPRING
BONNET
FLOWERS
CANDY
EGG HUNT
BASKET

©edHelper.com

Name_____

Excellent Eggs

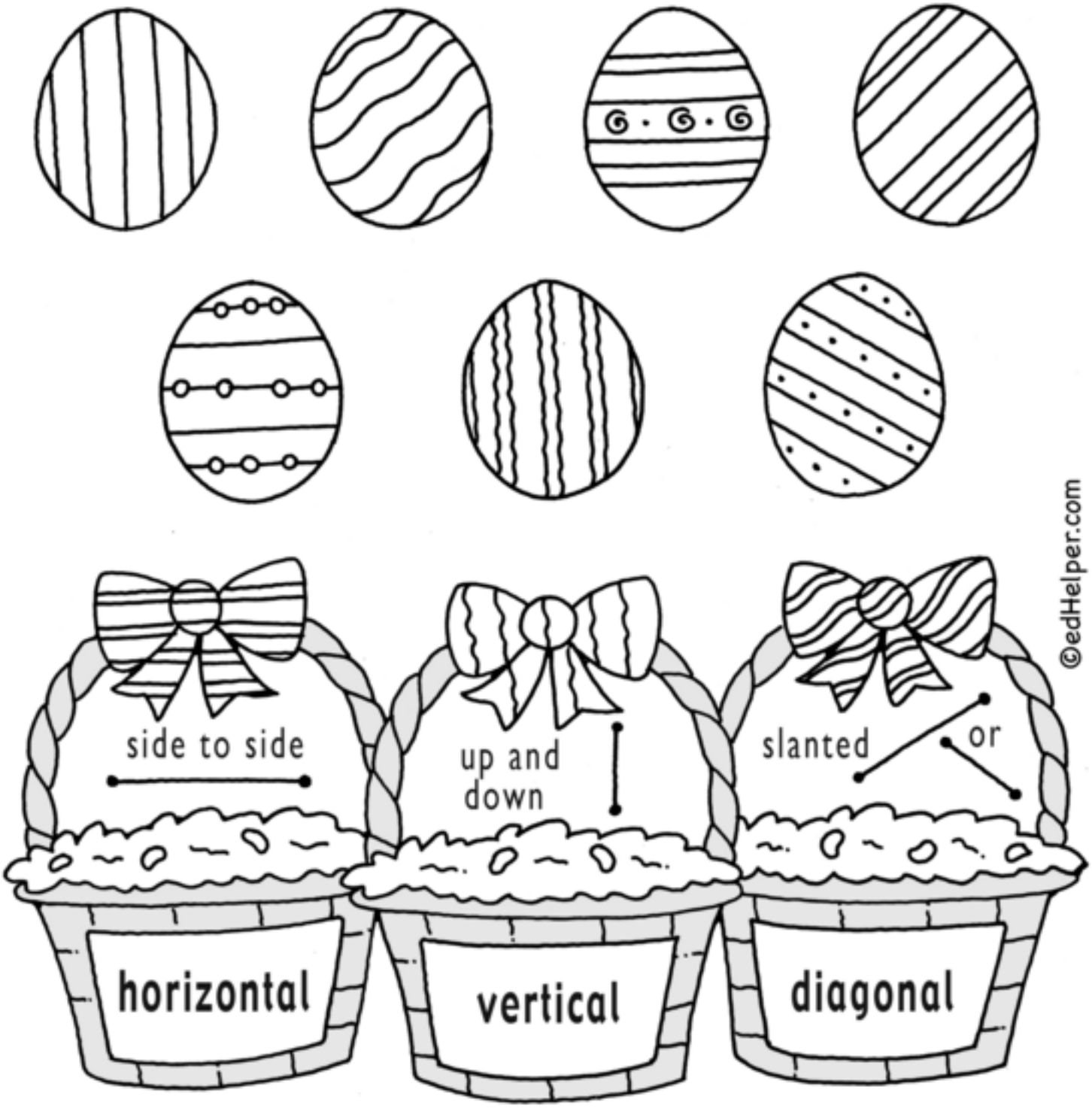

Here are some Easter eggs that have vertical, horizontal, or diagonal lines painted on them. Study each egg and decide what kind of design it has and draw a line to the basket it belongs in.

©edHelper.com

Name: _____

Nathan painted some pecan shells. He painted them to look like tiny Easter eggs. He painted two of them pink and yellow. He painted four of them blue with red spots. He painted three of them white with purple stripes. He painted five of them green with yellow and white flowers. How many pecan shells did Nathan paint in all?

Connor ate 8 jelly beans. Alex ate 6 jelly beans. How many jelly beans did they eat in all?

Adam had five baskets of eggs. He hid two baskets of eggs. How many baskets of eggs were left?

Rosa needs at least 50 minutes to get ready for the Easter parade. The parade begins at 3:30 p.m. What is the latest she can start getting ready?

Emily needs to leave the Easter party about 4:30 p.m. If the minute hand is on the 4, is it closer to (1) four o'clock or (2) four thirty?

Gavin has a bag of jellybeans. There are 53 jellybeans in the bag. He gave Peter 9 jellybeans. He gave Jason 15 jellybeans. How many jellybeans are left in the bag?

Sara had 12 jellybeans. She gave half of them to Max. How many jellybeans did she give to Max?

Mr. King hid 55 eggs. The children found 48 eggs. How many eggs were not found?

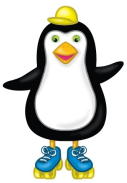

Jessica made cookies for Easter. She put 5 jellybeans on each cookie. She made 6 cookies. How many jellybeans did she use?

Name_____

Excited Ethan

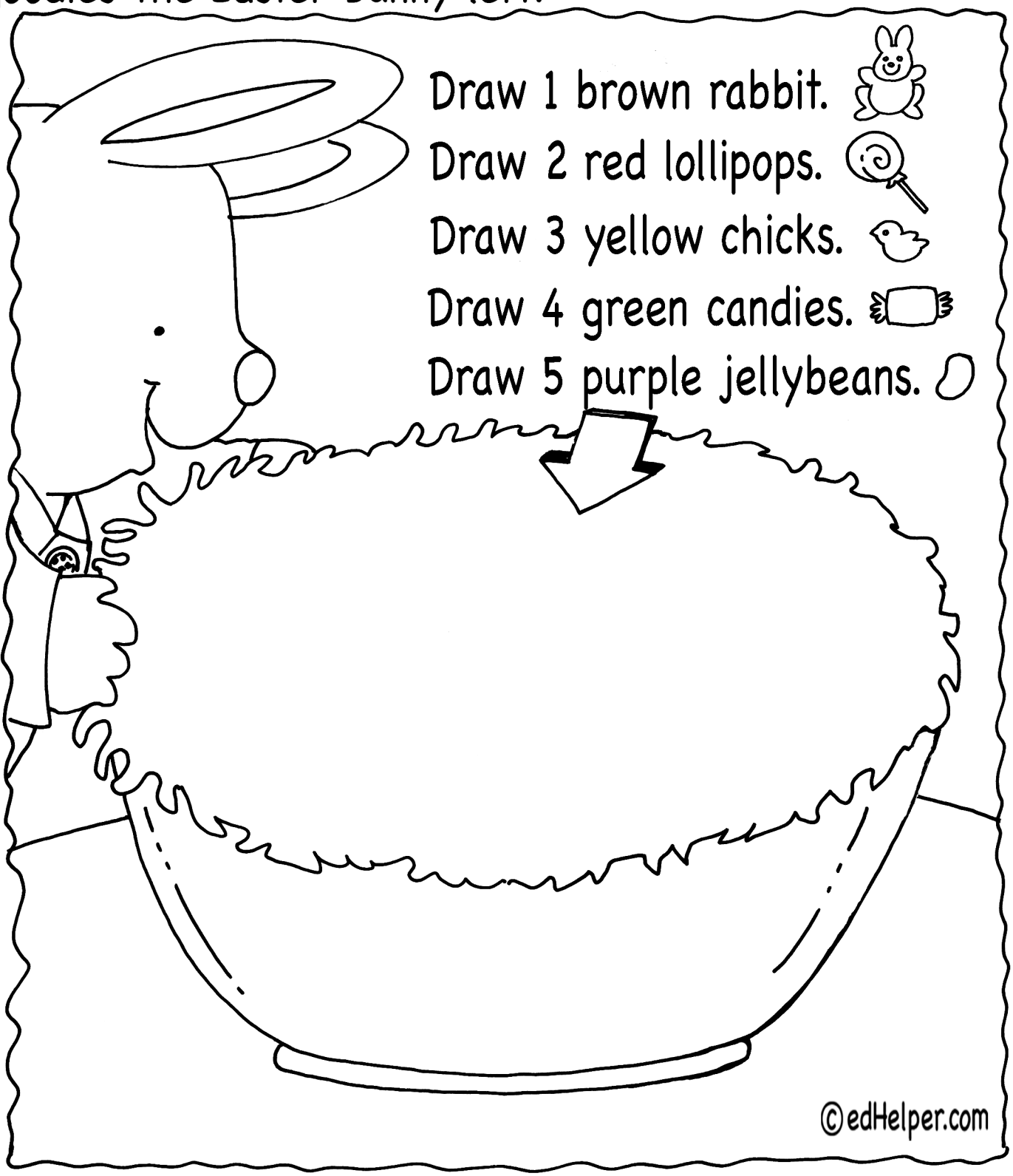

Eggs aren't the only thing Ethan found during his search! Follow the directions to fill his bowl with the other goodies the Easter Bunny left!

Name: _____

Easter Excitement

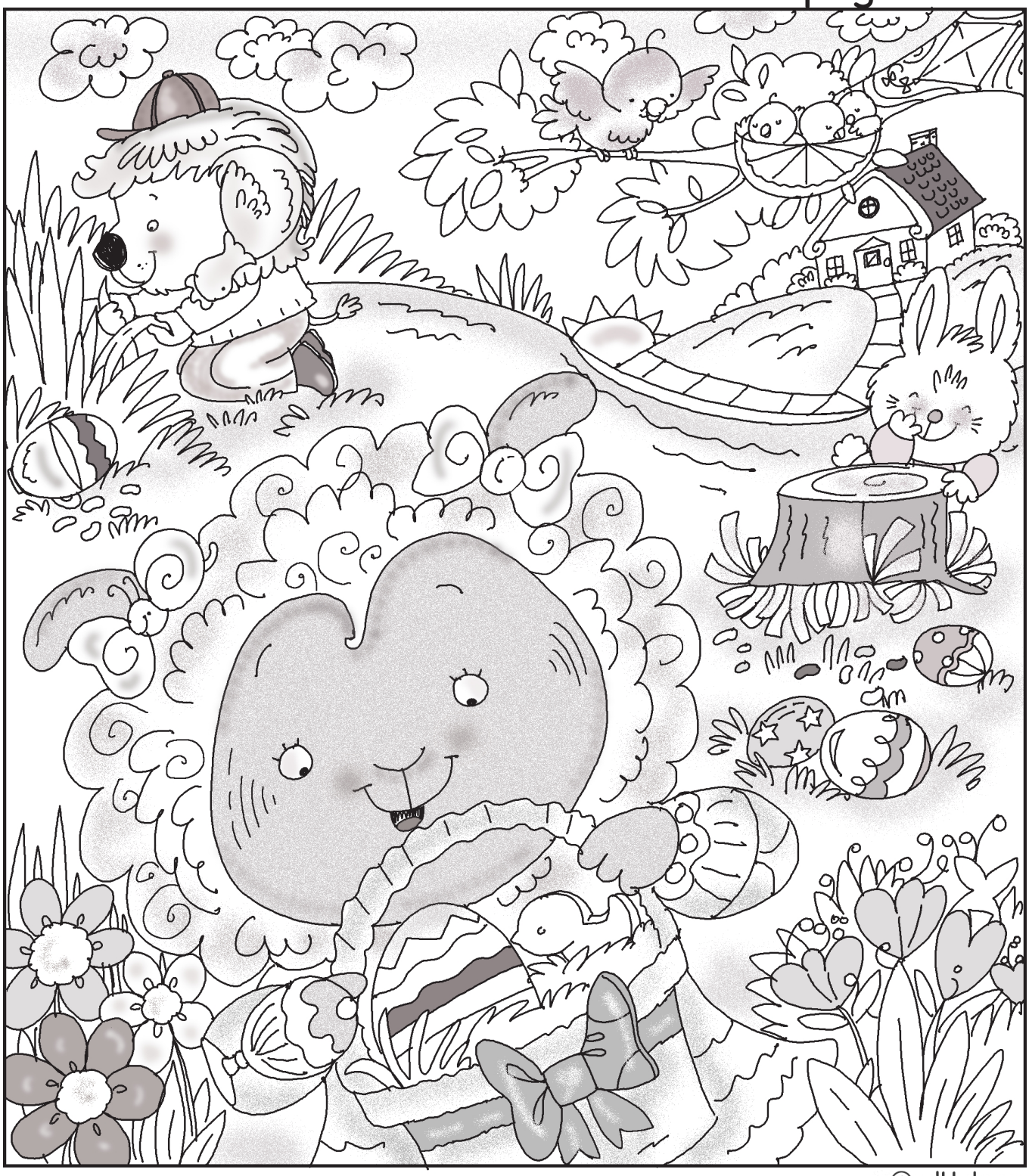

The Easter Bunny is enjoying a sneak peek!
As the hunt goes on, search for and circle the hidden items shown on the next page.

©edHelper

Name: _____

Easter Excitement
Hidden Items

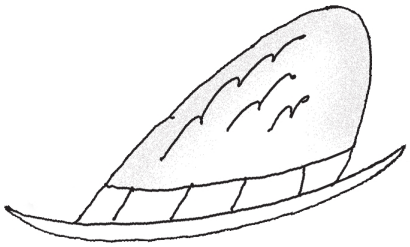

hat

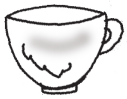

teacup

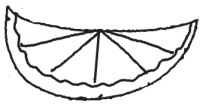

orange slice

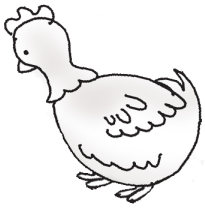

chicken

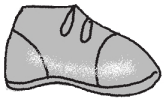

shoe

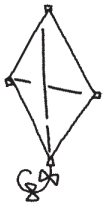

kite

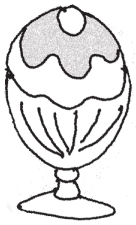

ice cream sundae

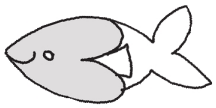

fish

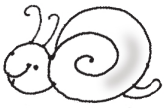

snail

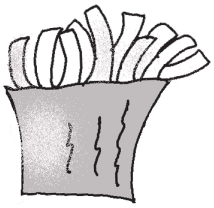

french fries

©edHelper

☐ I did page 14

Name _____

Plot the Picture

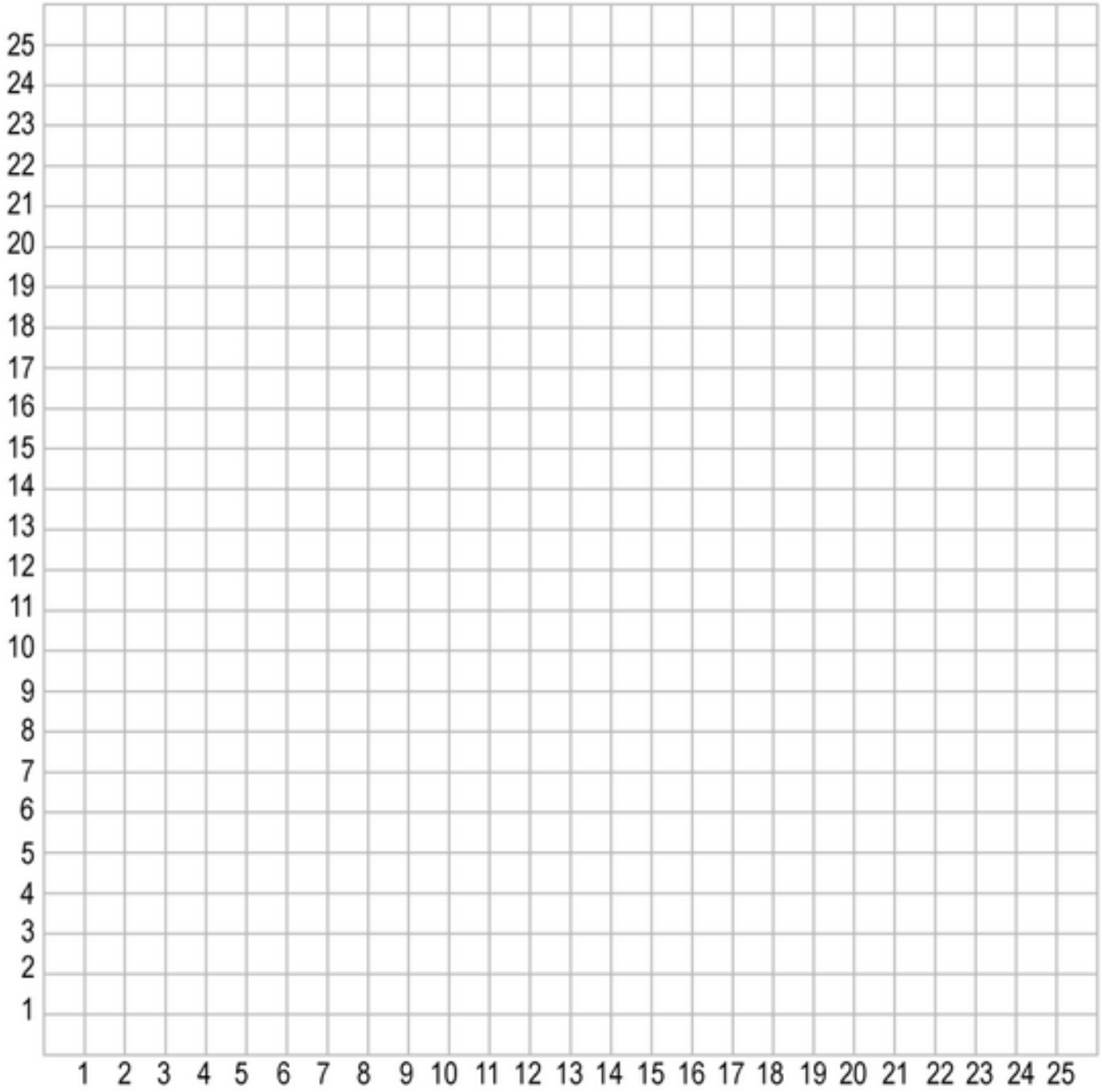

Graph 25 edhelper.com

Directions: Plot and connect the coordinate pairs to create line segments on the graph.
Draw all the line segments to discover a picture or message

Graph

Name _____

Plot the Picture: *Easter 1*

Directions: Plot and connect the coordinate pairs to create line segments on the graph. Draw all the line segments to discover a picture or message

Coordinates

(3,25),(4,25)	(4,20),(3,23)	(9,14),(11,14)	(6,7),(7,7)	(16,6),(16,5)	(20,13),(22,14)	(17,6),(17,4)
(4,25),(6,24)	(3,23),(3,25)	(11,14),(12,15)	(7,7),(8,6)	(16,5),(15,3)	(22,14),(23,14)	(20,6),(20,4)
(6,24),(8,20)	(4,24),(6,22)	(9,14),(9,13)	(8,6),(8,3)	(15,3),(13,2)	(23,14),(24,13)	(23,6),(23,4)
(8,20),(8,18)	(6,22),(7,20)	(9,13),(11,13)	(8,3),(8,1)	(13,2),(12,2)	(20,12),(21,12)	(18,4),(18,2)
(8,18),(9,19)	(7,20),(7,18)	(11,13),(11,14)	(9,3),(11,3)	(14,15),(14,17)	(21,12),(21,11)	(21,4),(21,2)
(9,19),(11,19)	(7,18),(5,20)	(6,13),(2,9)	(14,13),(16,11)	(15,17),(15,12)	(21,11),(20,11)	(24,5),(24,3)
(11,19),(12,18)	(5,20),(4,22)	(2,9),(2,6)	(16,11),(17,8)	(15,12),(16,15)	(20,11),(20,12)	
(12,18),(13,20)	(4,22),(4,24)	(2,6),(3,5)	(17,8),(17,4)	(16,15),(19,14)	(22,13),(23,13)	
(13,20),(14,21)	(18,21),(18,20)	(3,5),(4,2)	(13,11),(14,9)	(19,14),(18,10)	(23,12),(22,12)	
(14,21),(16,22)	(18,20),(15,18)	(4,2),(5,1)	(14,9),(14,8)	(16,15),(17,14)	(22,12),(22,13)	
(16,22),(19,22)	(15,18),(13,18)	(5,1),(7,1)	(15,9),(15,8)	(17,14),(19,14)	(22,10),(22,11)	
(19,22),(19,20)	(13,18),(14,20)	(7,1),(9,3)	(14,9),(15,9)	(17,14),(16,11)	(22,11),(23,11)	
(19,20),(17,18)	(14,20),(16,21)	(9,3),(9,6)	(15,9),(17,7)	(18,19),(23,19)	(23,11),(23,10)	
(17,18),(15,17)	(16,21),(18,21)	(9,6),(8,8)	(17,7),(16,7)	(23,19),(25,17)	(17,8),(23,8)	
(15,17),(14,17)	(9,16),(9,17)	(8,8),(7,9)	(17,6),(16,4)	(25,17),(25,4)	(23,8),(25,10)	
(14,17),(13,17)	(9,17),(8,17)	(7,9),(6,9)	(16,4),(14,2)	(25,4),(23,2)	(17,6),(23,6)	
(13,17),(14,15)	(8,17),(8,16)	(6,9),(4,8)	(14,2),(12,2)	(23,2),(16,2)	(23,6),(25,8)	
(14,15),(14,13)	(8,16),(12,16)	(4,8),(3,5)	(12,2),(11,3)	(16,2),(15,3)	(16,4),(23,4)	
(14,13),(13,12)	(12,16),(12,17)	(4,8),(5,7)	(11,3),(11,4)	(17,18),(22,18)	(23,4),(25,6)	
(13,12),(7,12)	(12,17),(11,17)	(6,9),(6,8)	(11,4),(12,7)	(22,18),(24,16)	(17,10),(17,8)	
(7,12),(6,13)	(11,17),(11,16)	(7,10),(6,9)	(12,7),(14,9)	(24,16),(24,11)	(20,10),(20,8)	
(6,13),(6,15)	(11,16),(10,15)	(7,9),(7,8)	(12,2),(12,4)	(17,10),(23,10)	(23,10),(23,8)	
(6,15),(7,17)	(10,15),(9,16)	(6,1),(5,3)	(12,4),(13,6)	(23,10),(25,12)	(18,8),(18,6)	
(7,17),(5,18)	(10,15),(10,13)	(5,3),(5,6)	(13,6),(14,7)	(19,10),(19,11)	(21,8),(21,6)	
(5,18),(4,20)	(8,15),(9,14)	(5,6),(6,7)	(14,7),(15,7)	(19,11),(20,13)	(24,9),(24,7)	

Name _____ Date _____

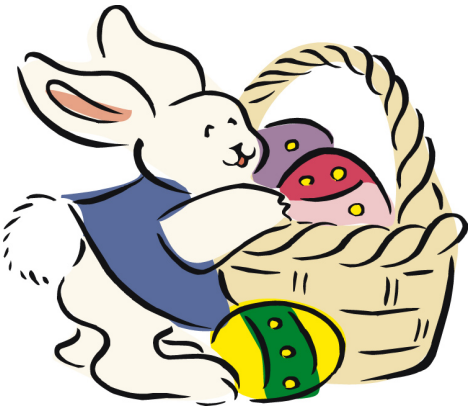

326 Lyles La.
Joliet, IL 60436
April 20, 2020

Dear _____,

I love my job! I work one night a year. I hide Easter eggs. I leave baskets for children. I listen to songs about me!

I have a friend who wants my job. She is a hen. Hens cannot hop. They have wings. They would spill the baskets. Lily Hen does not care. She wants to be the Easter Hen. She wants you to sing a song like "Here comes Lily Feathertail, clucking down the chicken trail. Here a chick, there a chick, Easter's on its way."

I do not want to give her my job. What should I do? How can Lily help me without taking my job?

Yours truly,
The Easter Bunny

Name _____

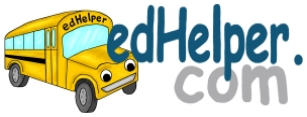

Date _____

Name: _____

Kaylee, Luis, Jason, and Taylor each colored one Easter egg using their favorite color of paint. Each person has a different favorite color. Their favorite colors are pink, yellow, red, and blue.

Figure out which color each person used to paint his or her egg.

1. The person who likes red is a boy.
2. Luis likes pink, but it is not his favorite color.
3. Taylor and Luis both do not like blue.
4. Kaylee's favorite color is either red or yellow, although she can only have one favorite color.

Read the topic. Try to make it better. The first one is done for you.

Topic: birthday

1. opening the gift that you've been hoping for all year long
2. _____

Hannah picked 2 watermelons. Anna picked 3 watermelons. How many watermelons did they pick in all?

Circle two numbers in each group to make 15.

15	3	12	7
11	7	8	12
13	1	2	7

Draw 15 tally marks.

Name: _____

Use these clues to find and circle the duck that has just come from the Easter Parade!

This Duck is...
1. Wearing a hat.
2. Wearing a vest.
3. Holding a balloon.

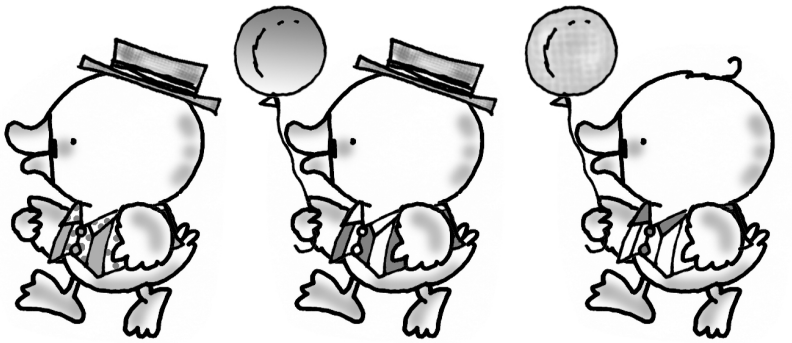

Color all the spaces with odd numbers yellow. Color all the spaces with even numbers blue.

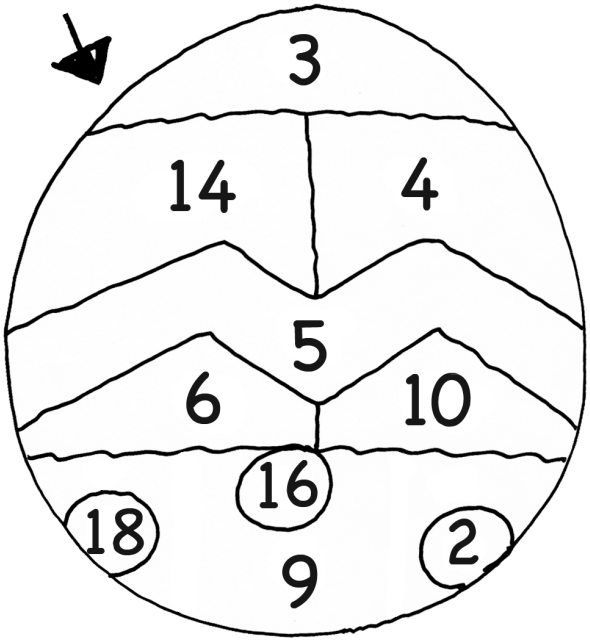

Decorate these eggs!

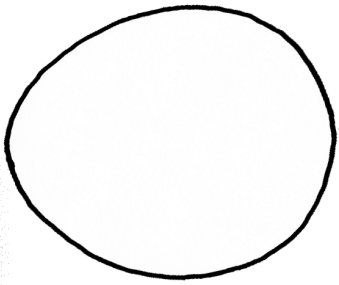

Use dots and stripes

Use stars and triangles

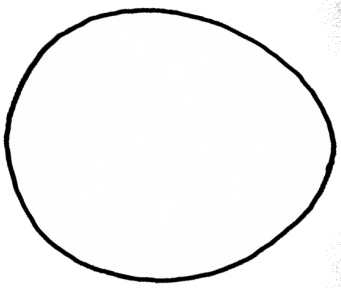

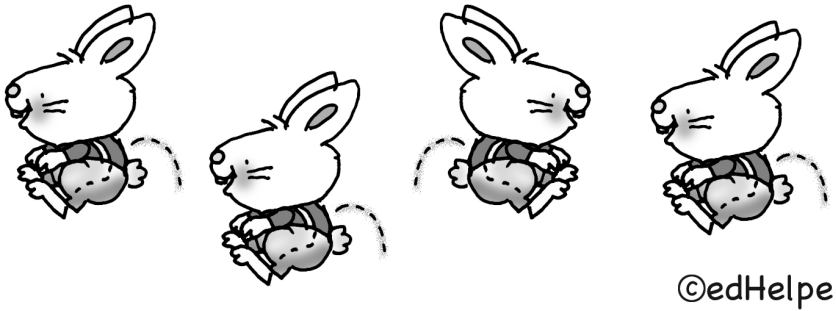

Put a "L" on all the bunnies hopping to the left. Put a "R" on all the bunnies hopping to the right.

©edHelper

Name: _____

Use this picture to fill this graph.

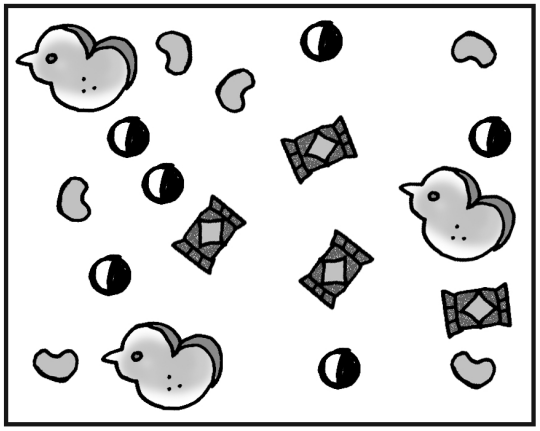

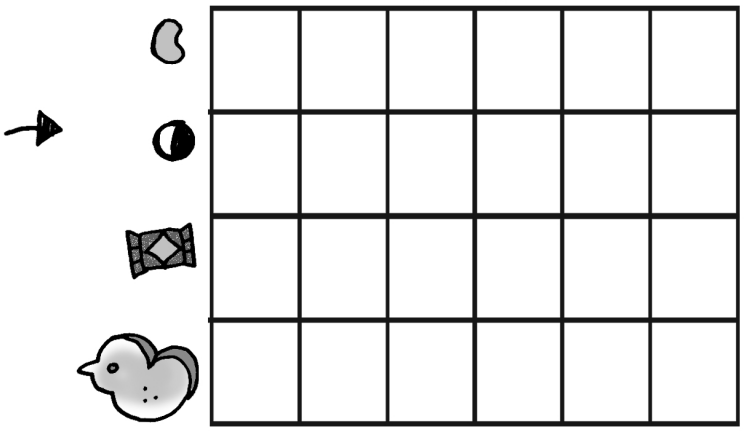

Write in the opposite word sets.

The egg was _____,
but the basket was _____.

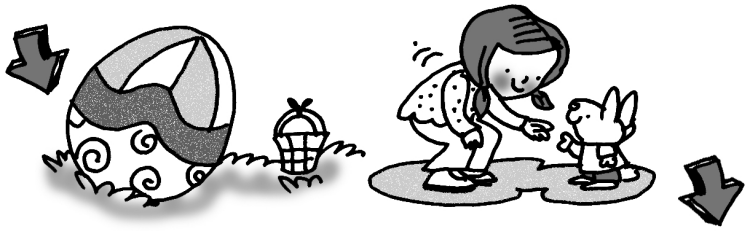

The _____ girl bent down
to greet the _____ rabbit.

Write the number.

fifty-seven = _____

sixty-three = _____

ninety = _____

seventeen = _____

fifty-five = _____

What patterns?

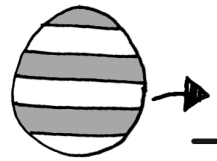

_____

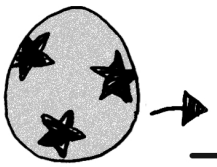

_____

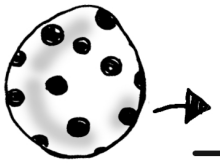

_____

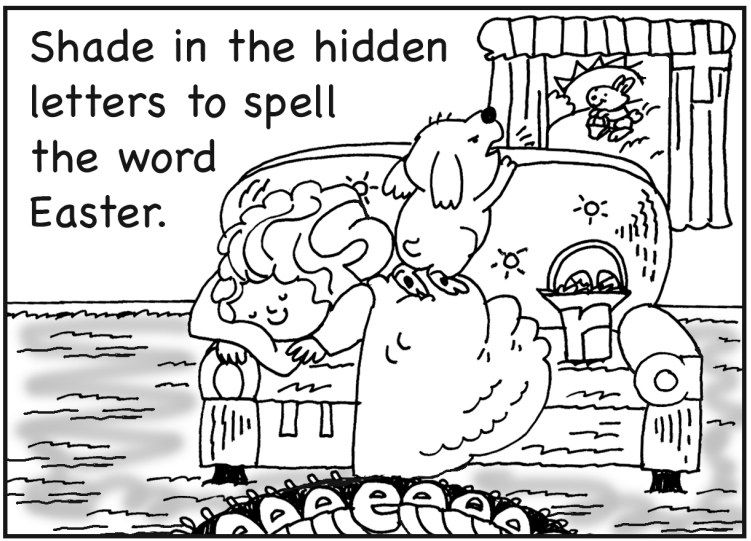

Shade in the hidden letters to spell the word Easter.

©edHelper

Name: _____

Write in the missing double letters.

The bu___ ___ y
leaves je___ ___y
beans for ha___ ___y
boys and girls!

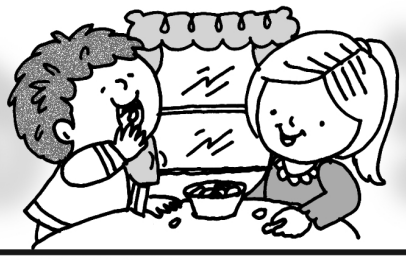

Make Basket B. look like Basket A.

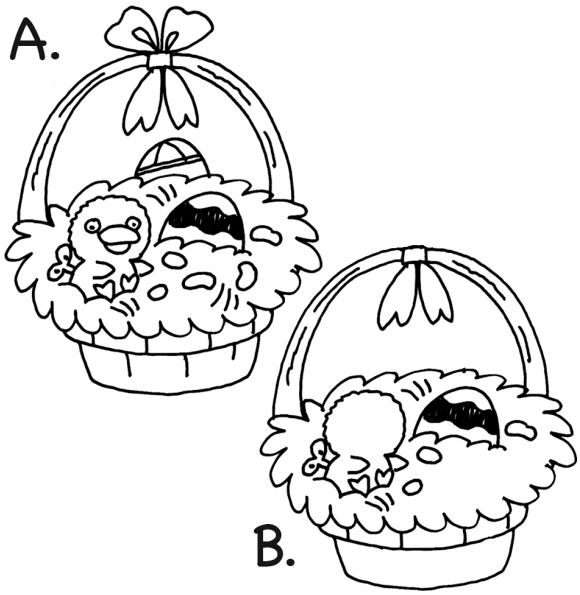

Solve these subtraction problems. Then add their answers together.

15-10=____

13-9=____

17-17=____

14-8=____

12-10=____

Total Easter Eggs →

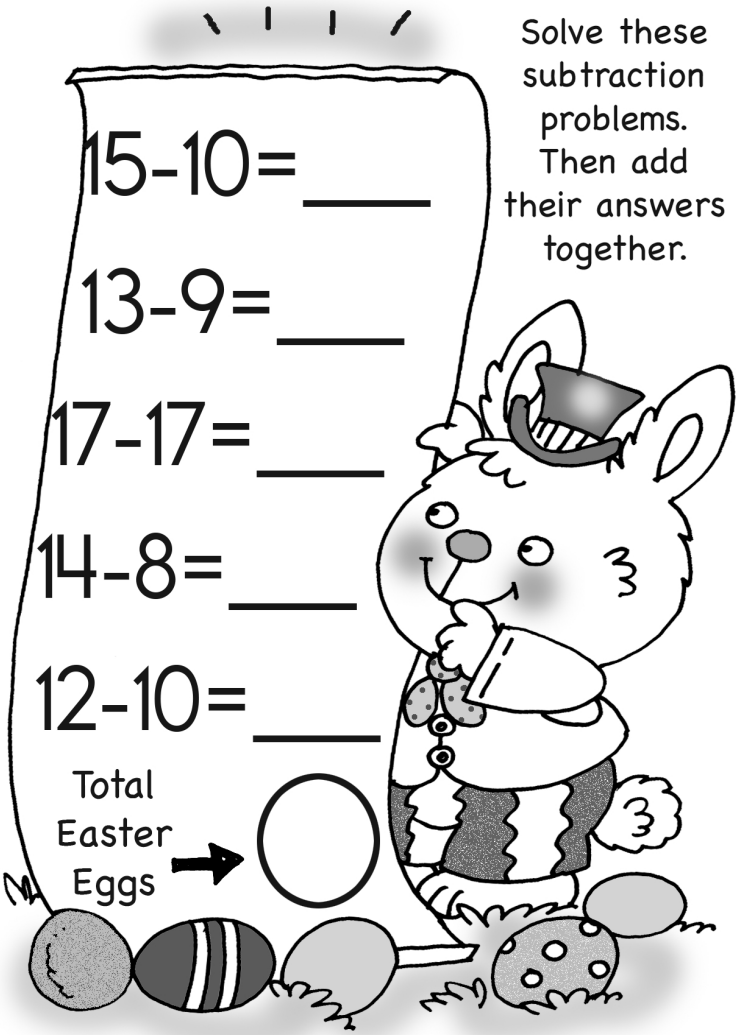

Write in words the time the Easter Bunny's watch shows.

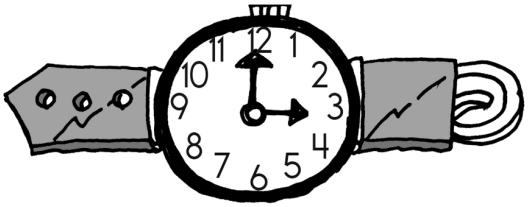

_____

Write these plural words.

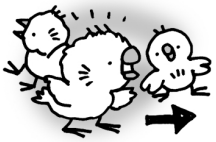

→ _____

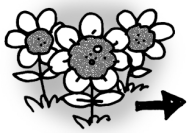

→ _____

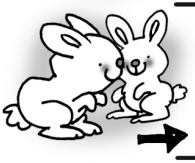

→ _____

©edHelper

Name: _____

Fill in the missing numbers.
Only rule - The same number CAN NOT be next to each other, in ANY direction.

Dark lines surround a block. Numbers to use in a block:
A block with 1 space has to be the number 1.
A block with 2 spaces must have the numbers 1 and 2.
A block with 3 spaces must have the numbers 1, 2, and 3.
A block with 4 spaces must have the numbers 1, 2, 3, and 4.

4	1	4	1
2	3	2	3
4	1		
3	2		

An entire block with 4 spaces is blank. Since the block is 4 spaces it uses the numbers 1-4.

4 3 1 2

		1	4
		3	2
4	1	4	1
2	3	2	3

An entire block with 4 spaces is blank. Since the block is 4 spaces it uses the numbers 1-4.

1 4 3 2

1	4		4
3	2	3	
		4	1
2	3	2	3

Hint - These numbers are missing:

4 1 2 1

1	3	1	3
	2	4	
1	3		3
2		2	4

Hint - These numbers are missing:

2 4 1 4

word root **sub** can mean **under** **submarine, subtract**

Name: _____

Fill in the missing numbers.

Only rule - The same number CAN NOT be next to each other, in ANY direction.

	4	1		1
	3		4	2
2		1	3	

Hint - These numbers are missing:

3 4 2 1 1 2

		1		1
1	3	2	4	2
2		1	3	

Hint - These numbers are missing:

4 2 4 1 3

1	2			
	4	1		3
	2		2	1

Hint - These numbers are missing:

4 3 1 2 3 1 3

		2	3	1
2	3		4	
1			3	1

Hint - These numbers are missing:

1 4 2 2 1 4

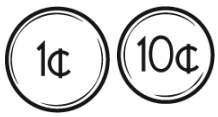

How much is this?

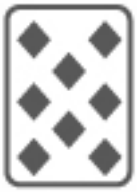

How many?

27, ____, 29, 30, ____,

____

Name: _____

What Do You Think? ("HAPPY EASTER" Poster)

1. Which way is the bunny facing?

_____ My Guess

_____ Actual Answer

2. How many Easter Eggs?

_____ My Guess

_____ Actual Answer

3. What color is the crayon lying on the ground?

_____ My Guess

_____ Actual Answer

4. What color is the crayon the chick is using?

_____ My Guess

_____ Actual Answer

5. What is the bunny's dish filled with?

_____ My Guess

_____ Actual Answer

©edHelper

Name: _____

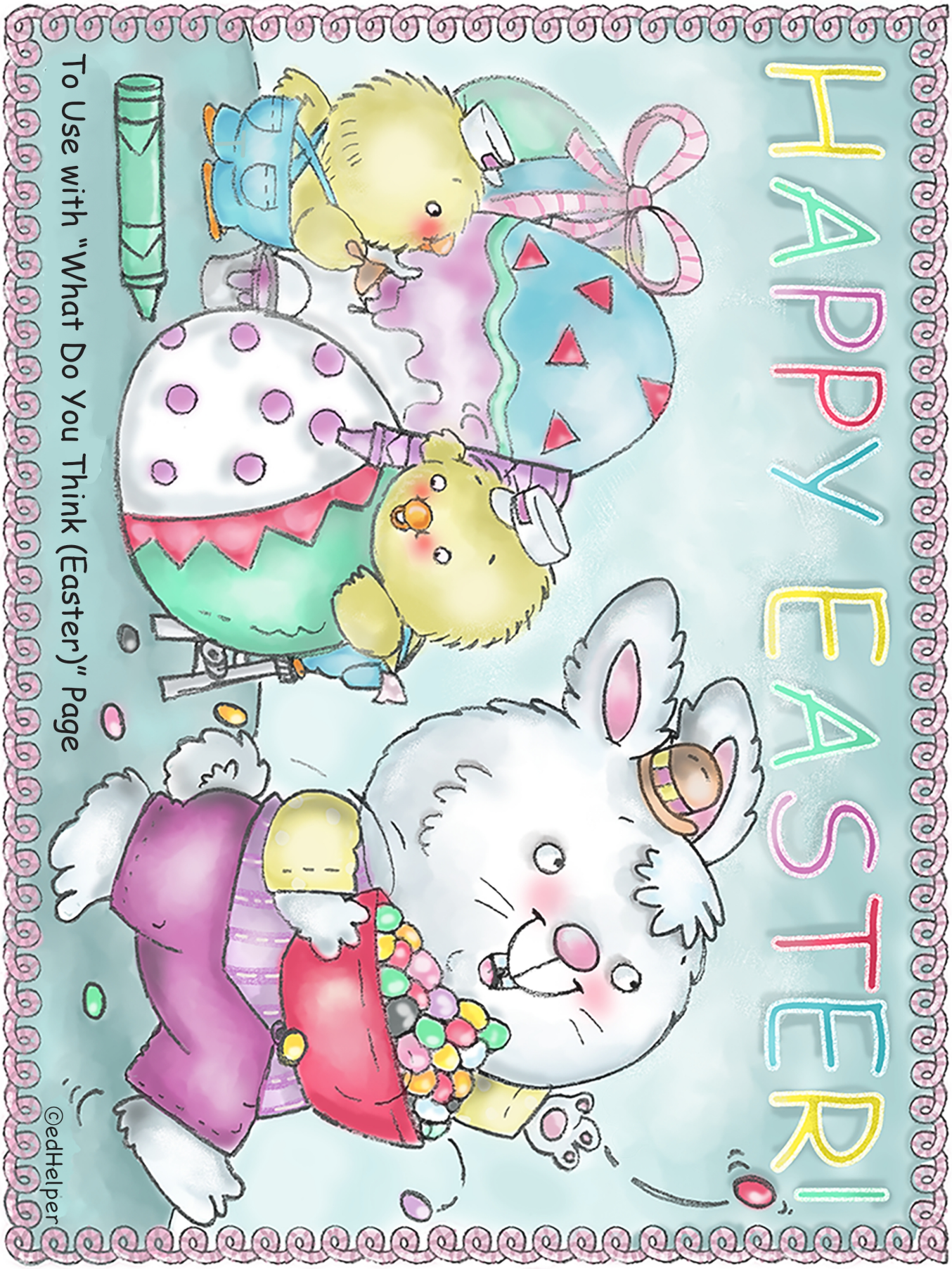
HAPPY EASTER!
To Use with "What Do You Think (Easter)" Page
©edHelper

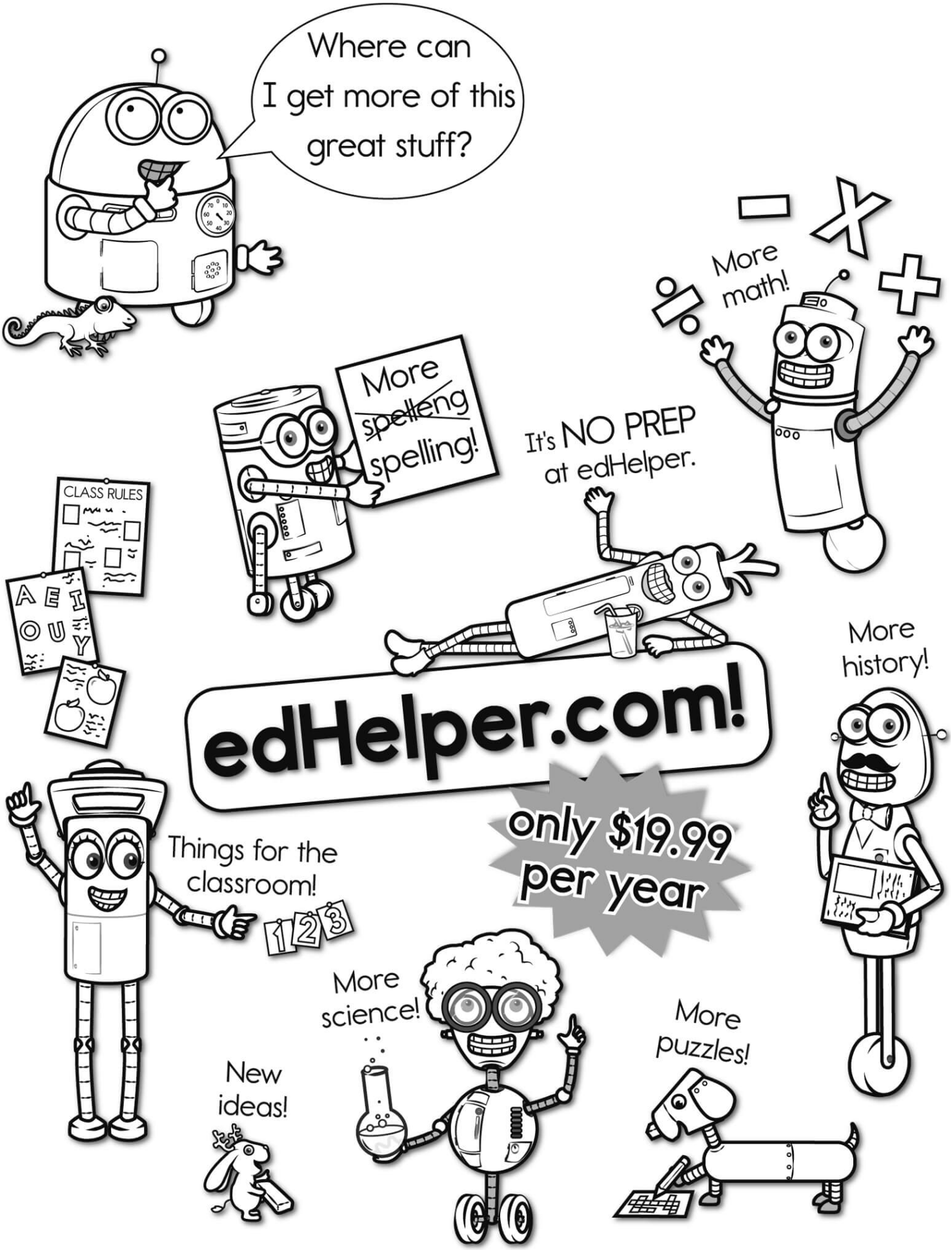
Where can I get more of this great stuff?
More math!
More spelling!
It's NO PREP at edHelper.
CLASS RULES
A E I O U Y
edHelper.com!
only $19.99 per year
More history!
Things for the classroom!
1 2 3
More science!
More puzzles!
New ideas!

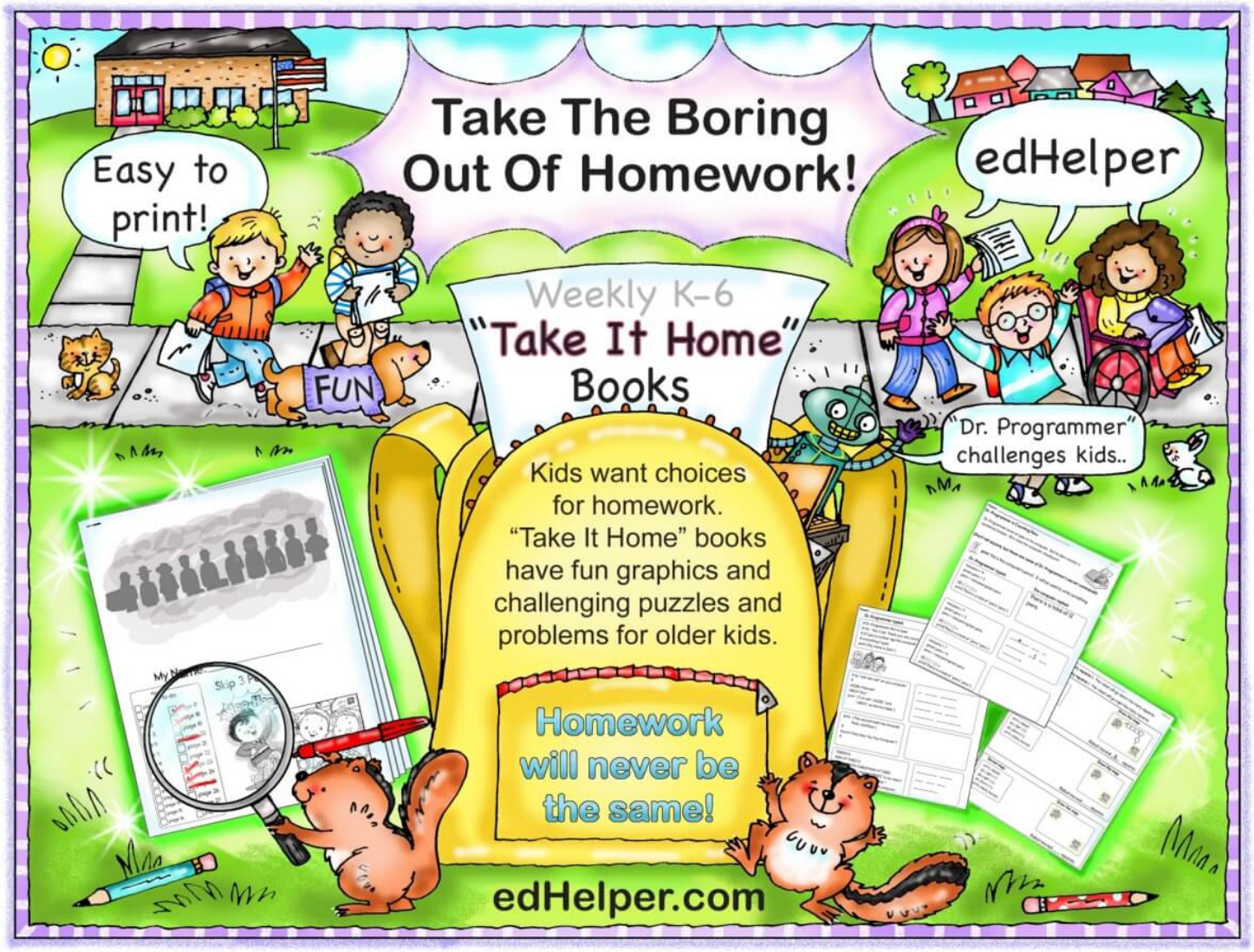
Take The Boring Out Of Homework!
Easy to print!
edHelper
Weekly K-6
"Take It Home" Books
FUN
"Dr. Programmer" challenges kids..
Kids want choices for homework. "Take It Home" books have fun graphics and challenging puzzles and problems for older kids.
Homework will never be the same!
edHelper.com