3	6	3	6	7	3	6	3		7	3	6	3	

Name: _____

Challenge Math

Book 37

Pick 7 to do: **Skip 2 pages.**

- ☐ page 1
- ☐ page 2
- ☐ page 3
- ☐ page 4
- ☐ page 5
- ☐ page 6
- ☐ page 7
- ☐ page 8
- ☐ page 9

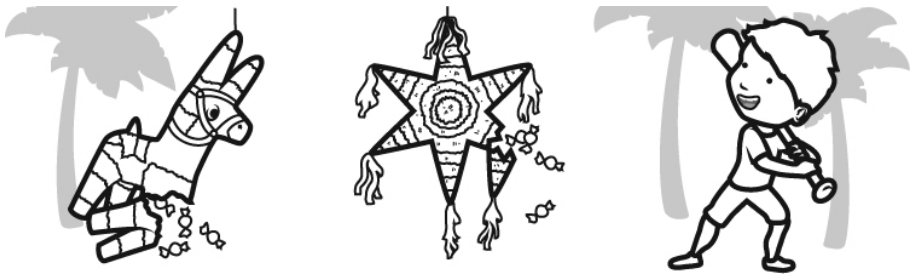

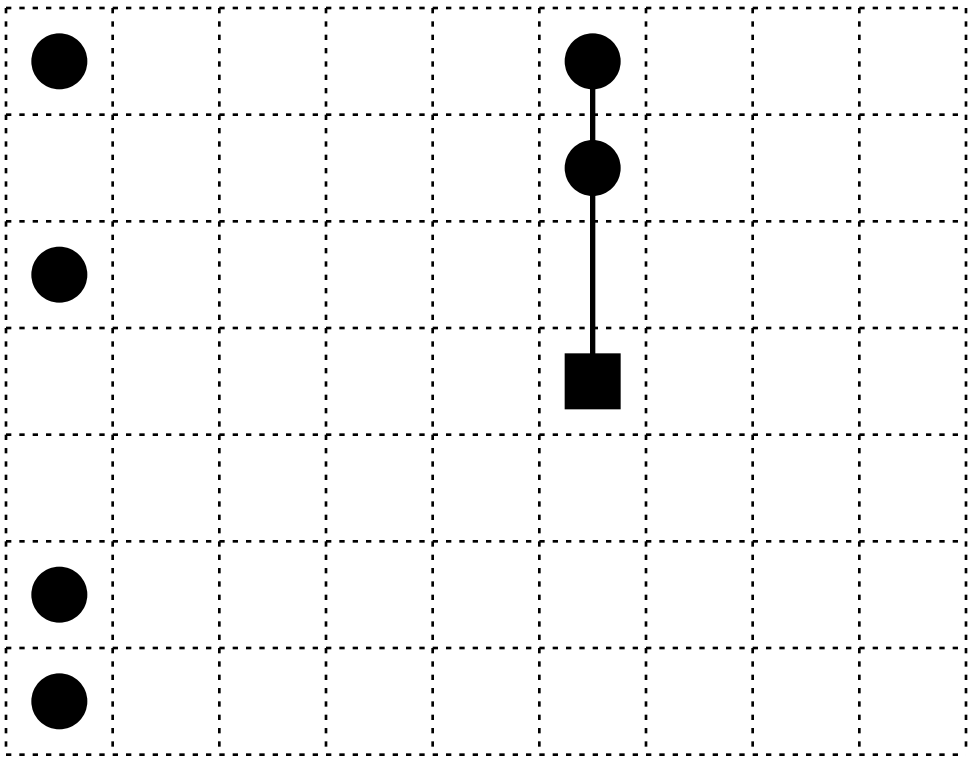

Start on the square. Draw exactly 3 lines without picking up your pencil to connect all the circles.

	8	5	9	8						8			8

☐ I did page 1 ☐ I decided to skip this page

edHelper

Name: _____

May Day!

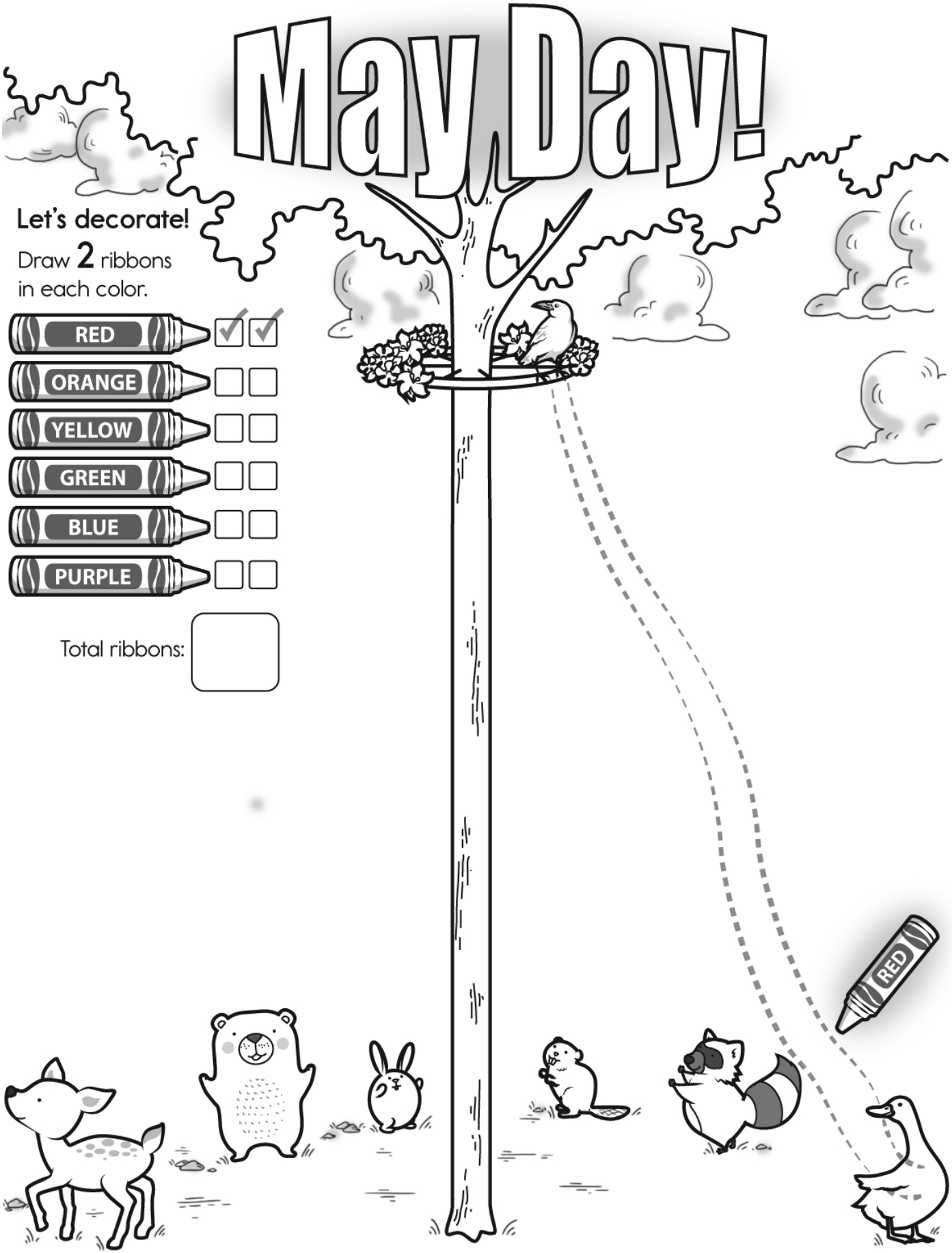

Let's decorate!

Draw **2** ribbons in each color.

- RED ✓ ✓
- ORANGE ☐ ☐
- YELLOW ☐ ☐
- GREEN ☐ ☐
- BLUE ☐ ☐
- PURPLE ☐ ☐

Total ribbons: ☐

Name: _____

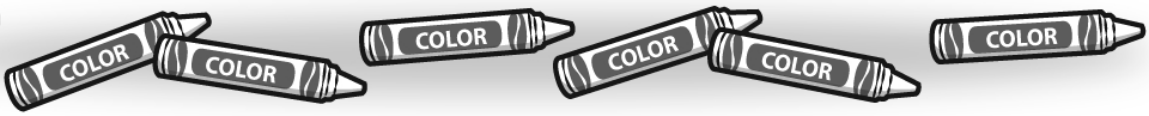

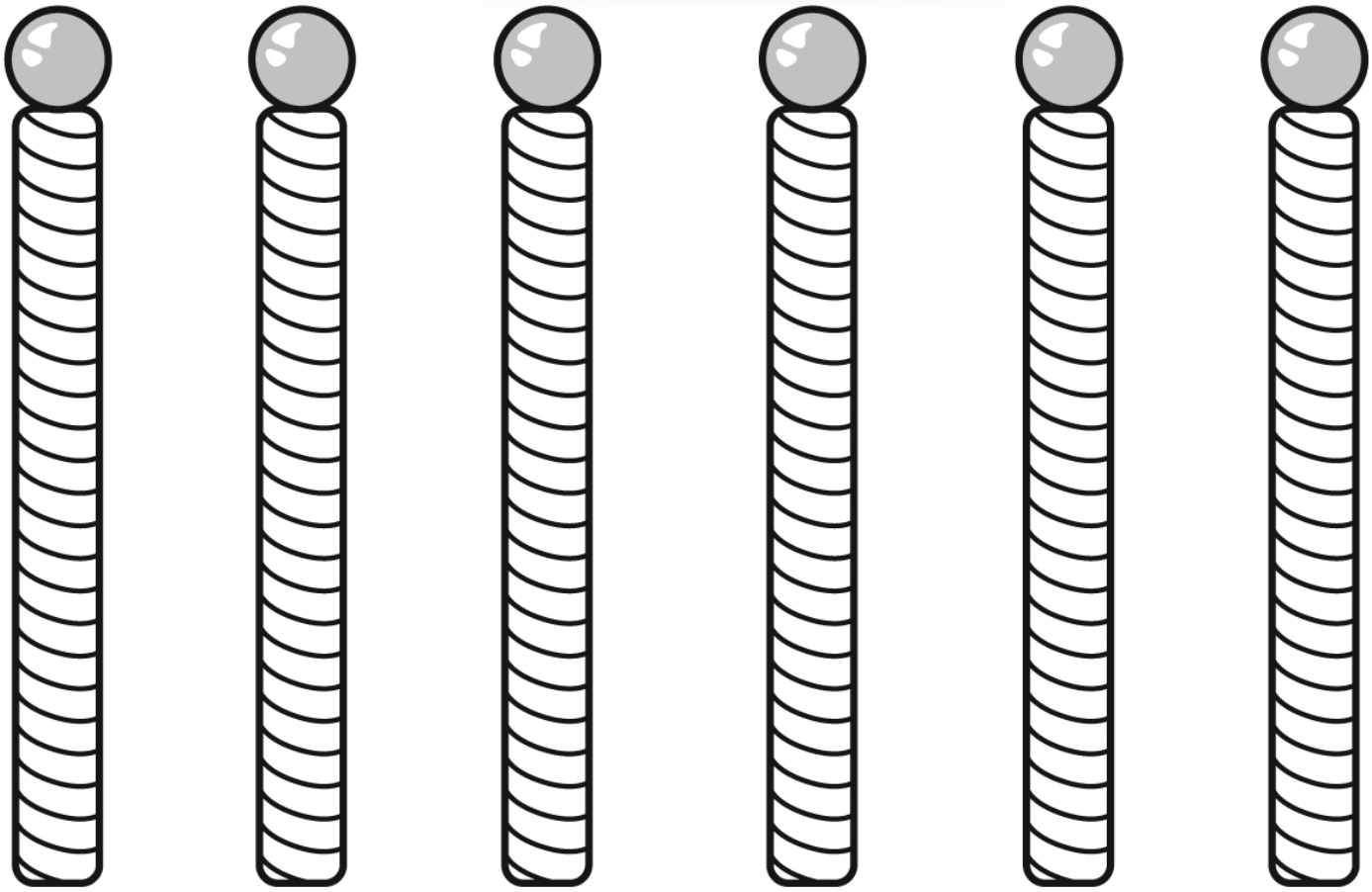

Create your own pattern on each maypole:

May Baskets!

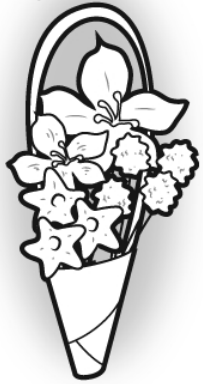

Read, Draw, Write

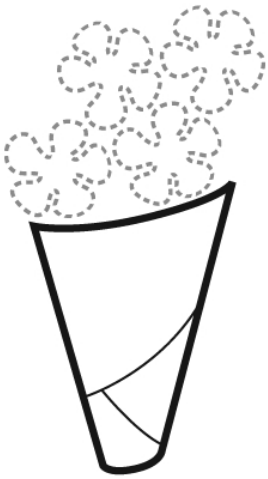

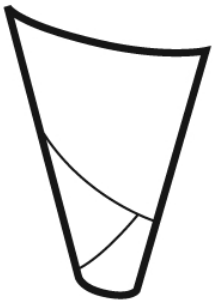

draw
four
flowers

4

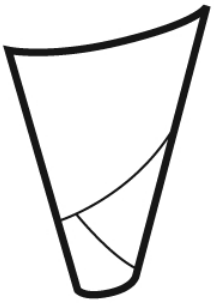

draw
five
flowers

draw
three
flowers

Name: _____

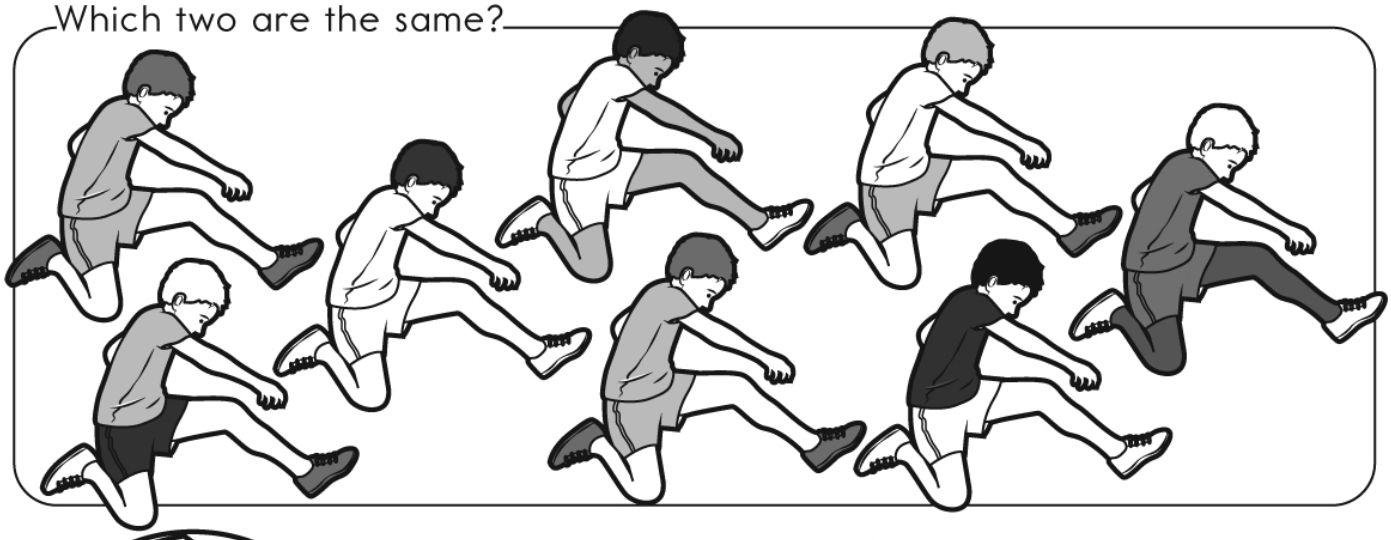

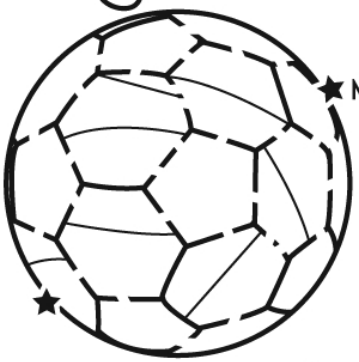

Which two are the same?

★ Mini Maze

Fill in the Words

Lacrosse
Soccer
Swimming
Tennis
Track

T					
			L		
		S			
S	P	O	R	T	S

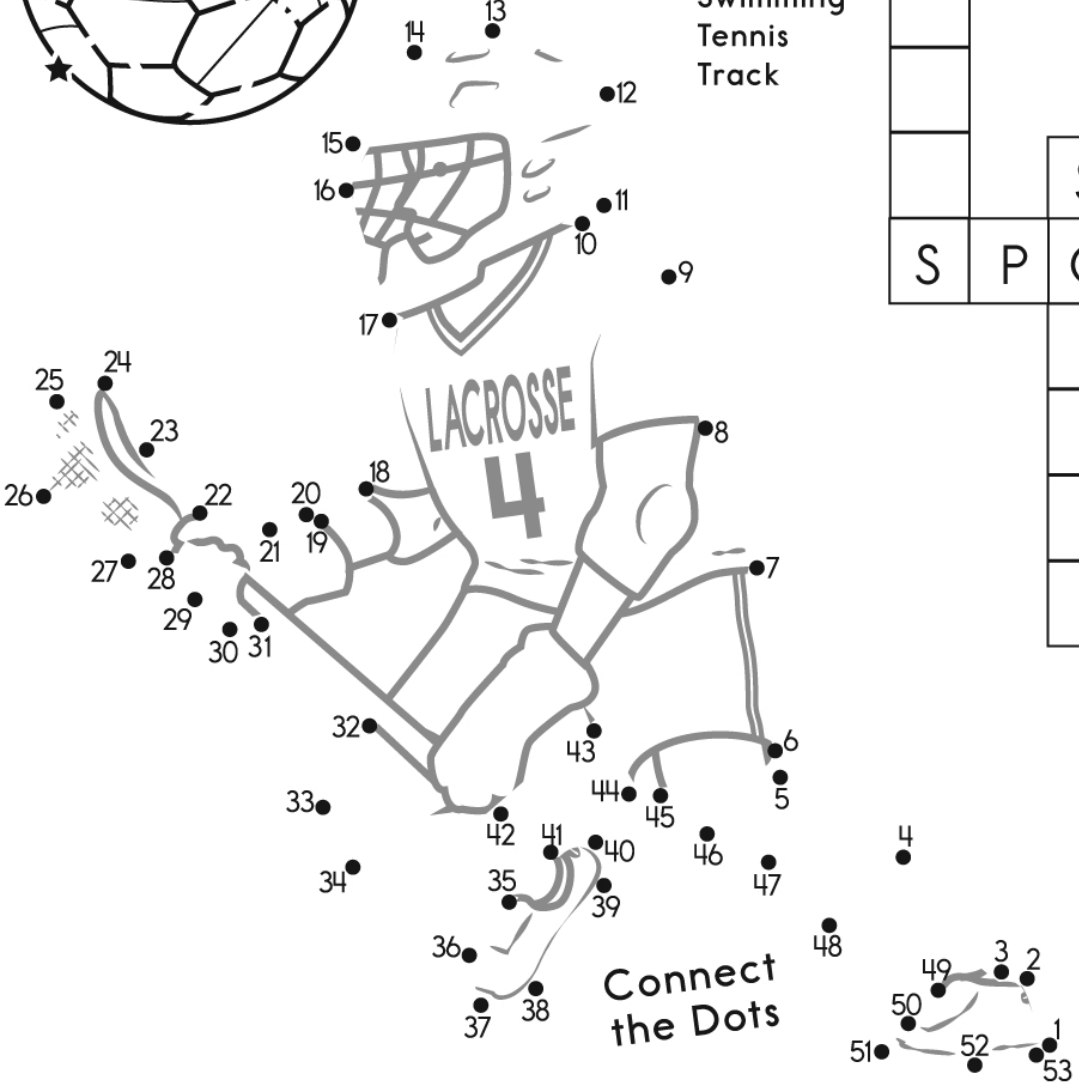

Connect the Dots

Name: _____

Finding Shapes

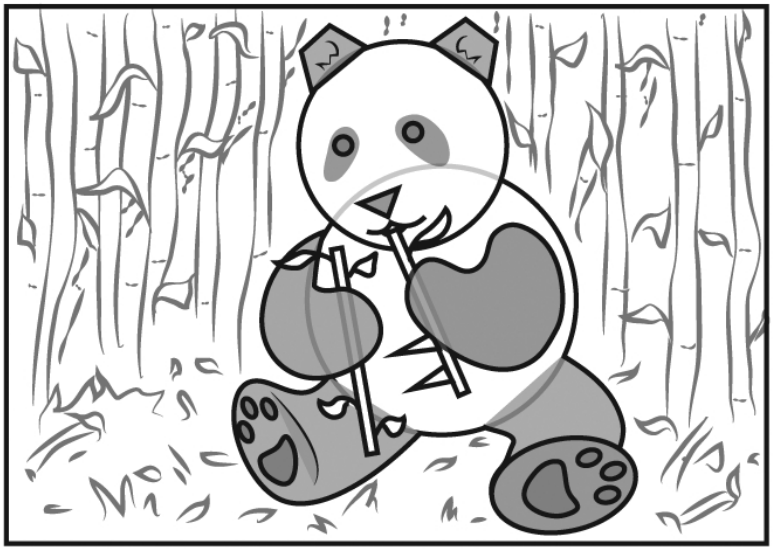

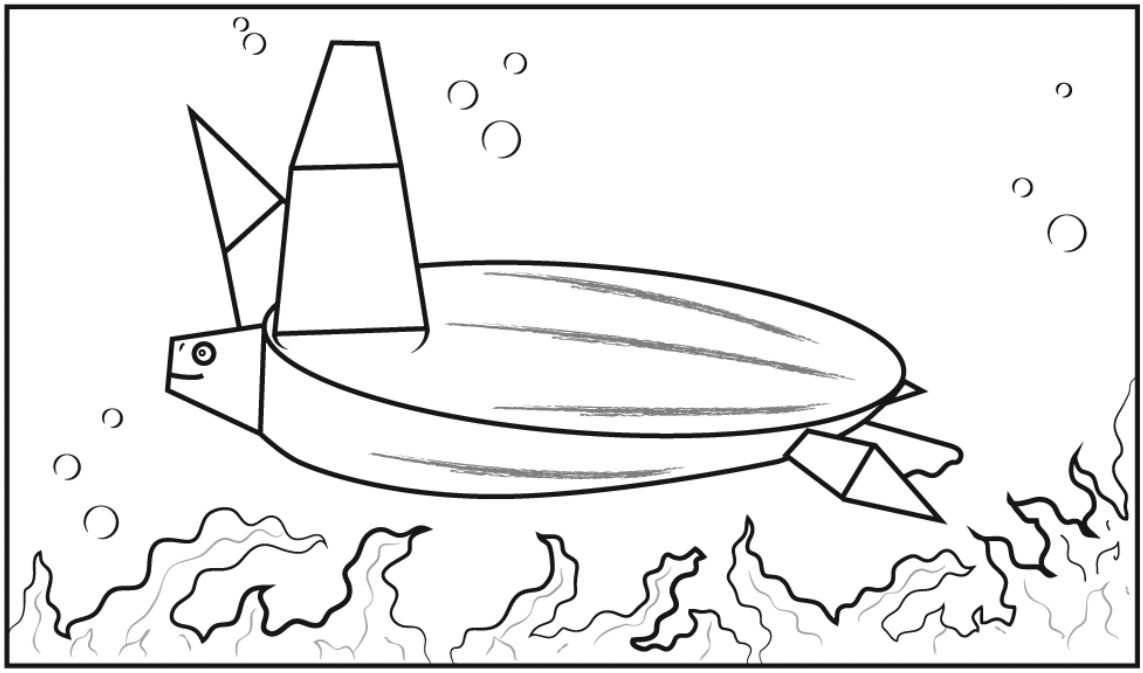

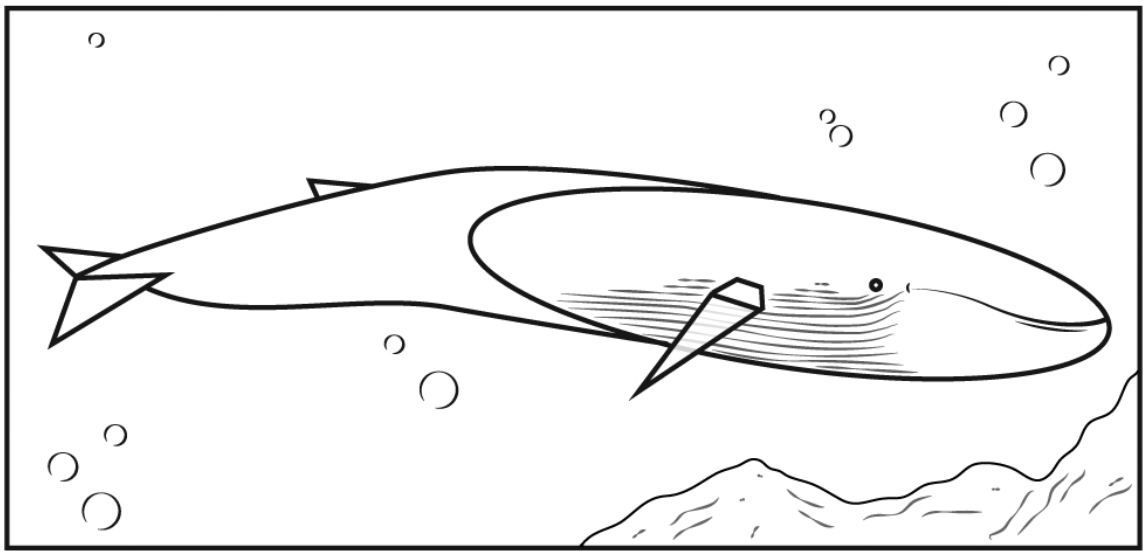

How many of each shape can you find in the pictures?

☐ I did page 5 ☐ I decided to skip this page

edHelper

Name: _____

MEASUREMENT

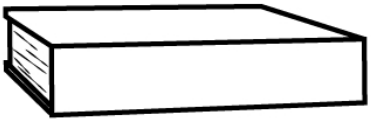

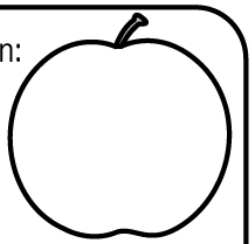

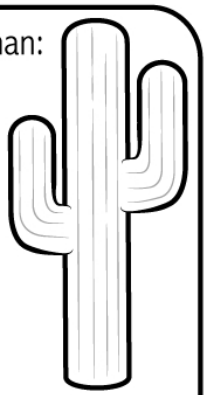

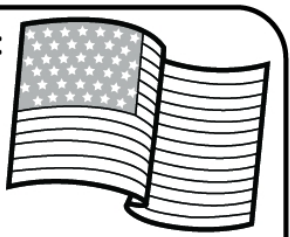

Draw something that is longer or taller than the objects in each box.

(For example, a desk would be longer than a book.)

Something that is longer than:

Something that is taller than:

Something that is taller than:

Something that is longer than:

☐ I did page 6 ☐ I decided to skip this page

edHelper

Name: _____

Color by Code (Dots)

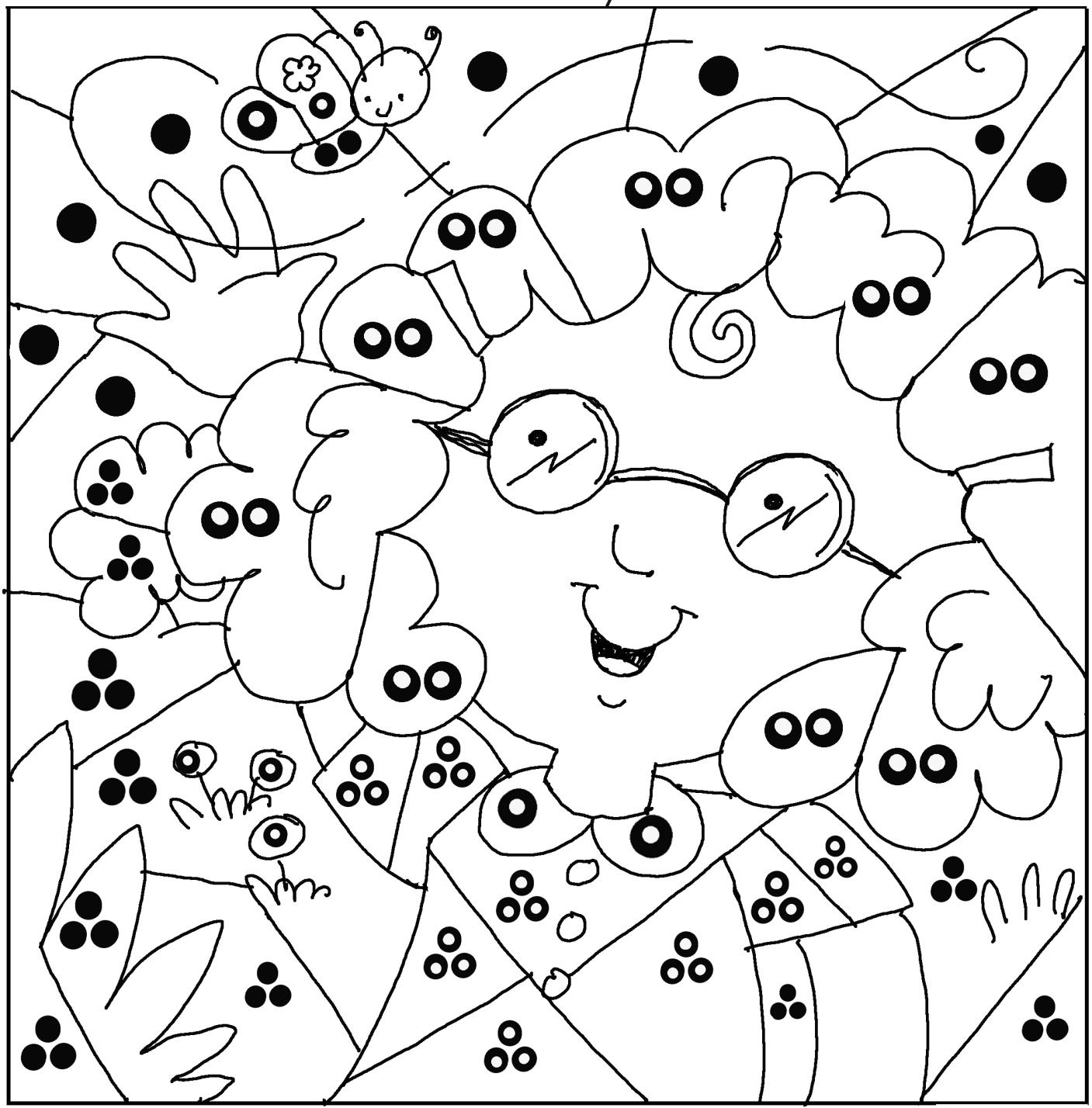

● = blue ●● = gray ●●● = green

○ = yellow ○○ = brown ○○○ = red

All blank areas are your choice.

©edHelper

Name: _____

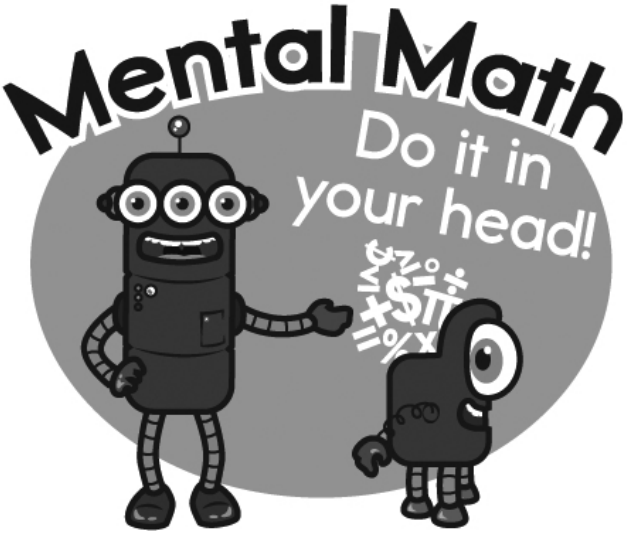

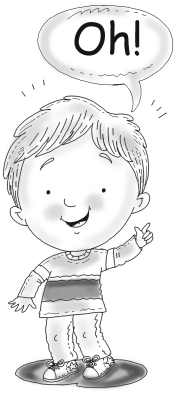

	+1	-1	+2	-2
63				
50				
84				
72				
31				
47				
25				
79				
56				
28				

☐ I did page 8 ☐ I decided to skip this page

edHelper

Name: _____

Cinco De Mayo!

Number Bonds

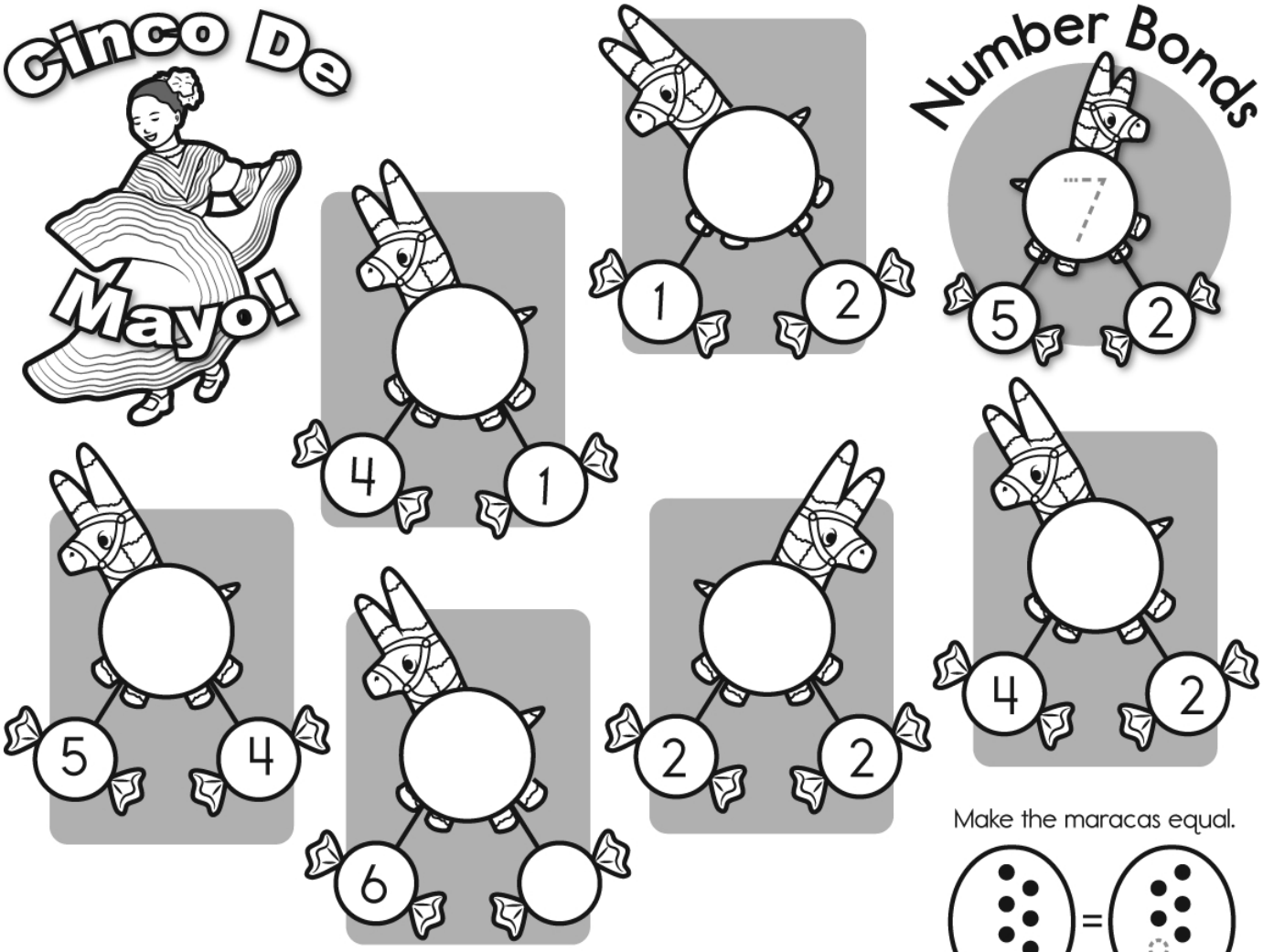

How tall?

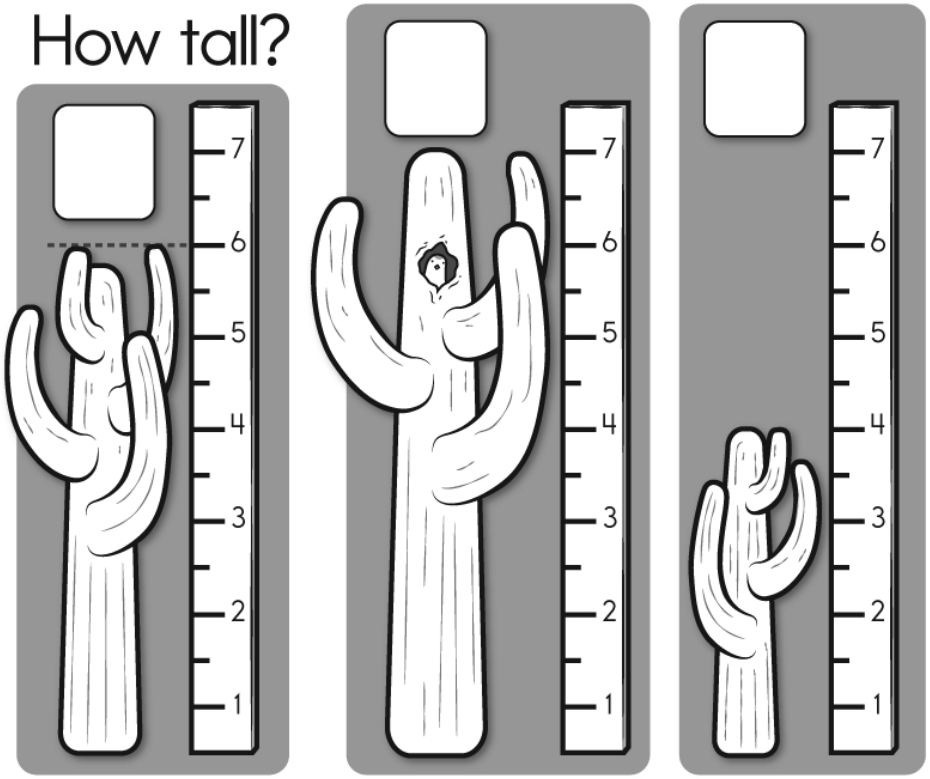

Make the maracas equal.

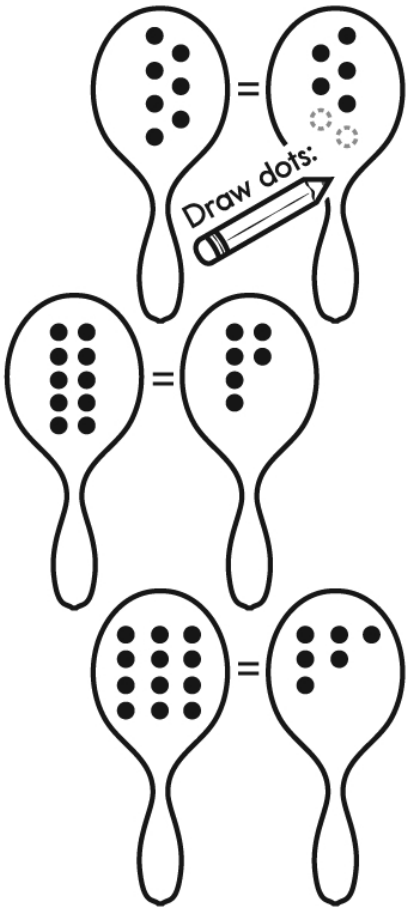

Name: _____

Trace and Color

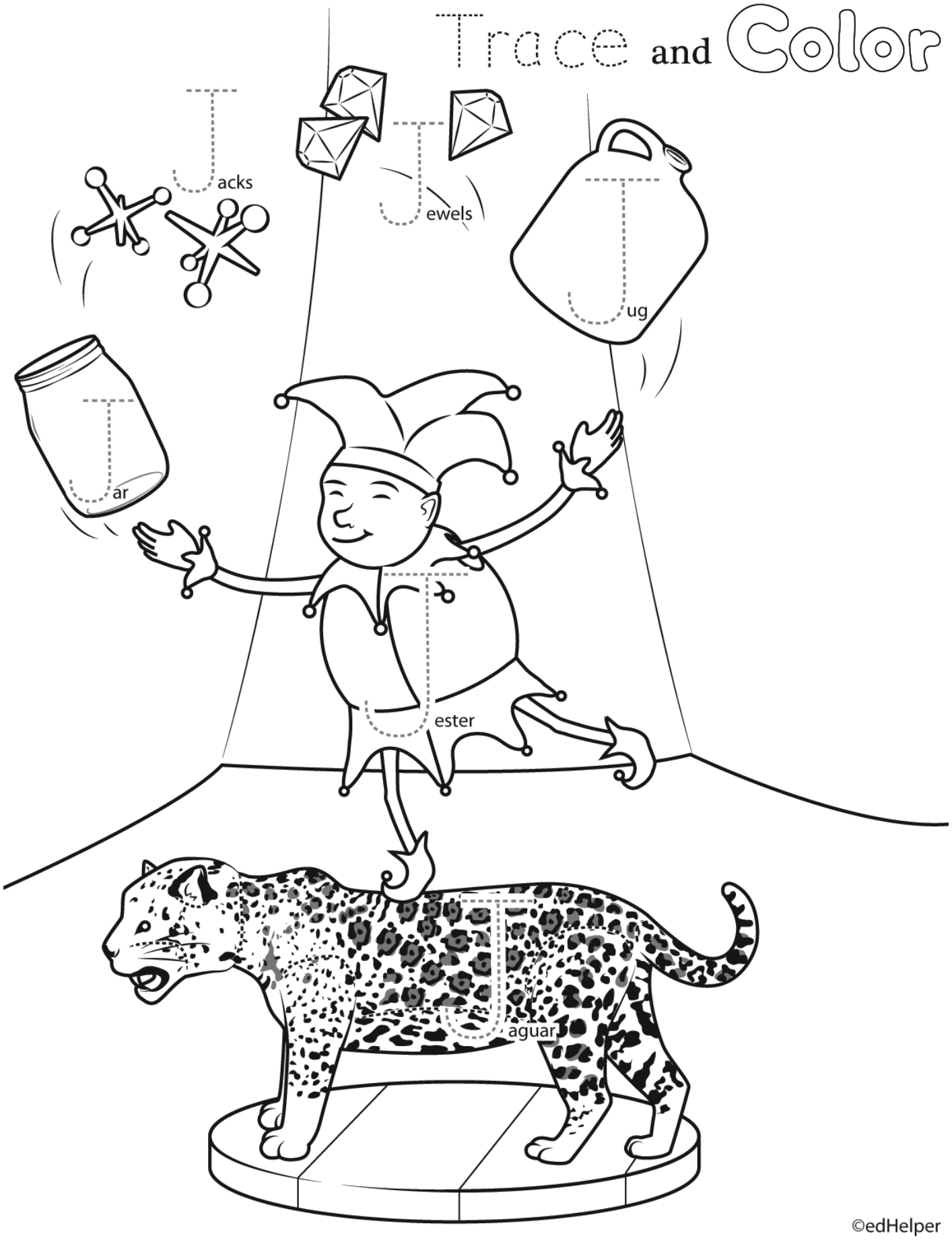

©edHelper

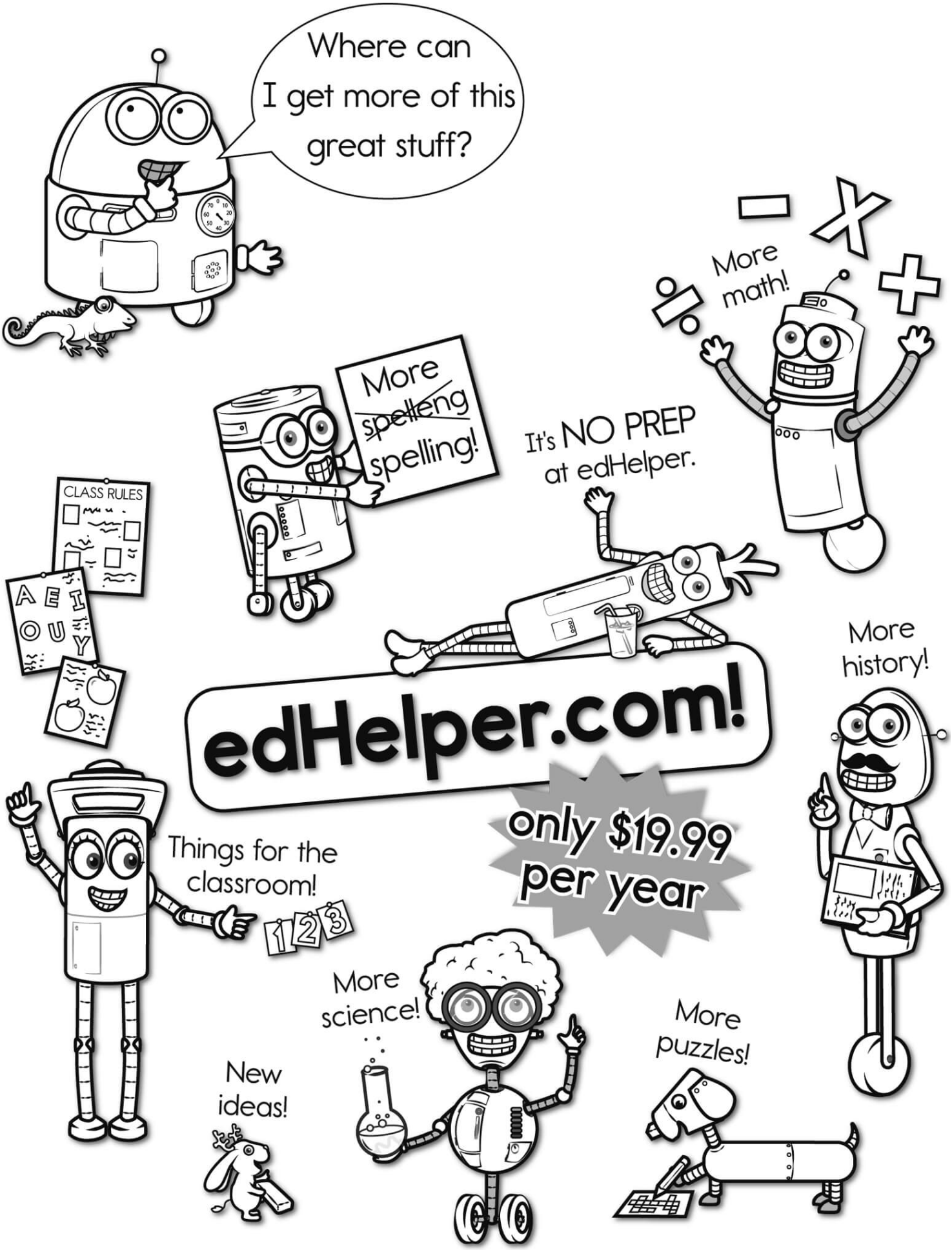
Where can I get more of this great stuff?
More math!
More spelling!
It's NO PREP at edHelper.
CLASS RULES
A E I O U Y
edHelper.com!
only $19.99 per year
More history!
Things for the classroom!
1 2 3
More science!
More puzzles!
New ideas!

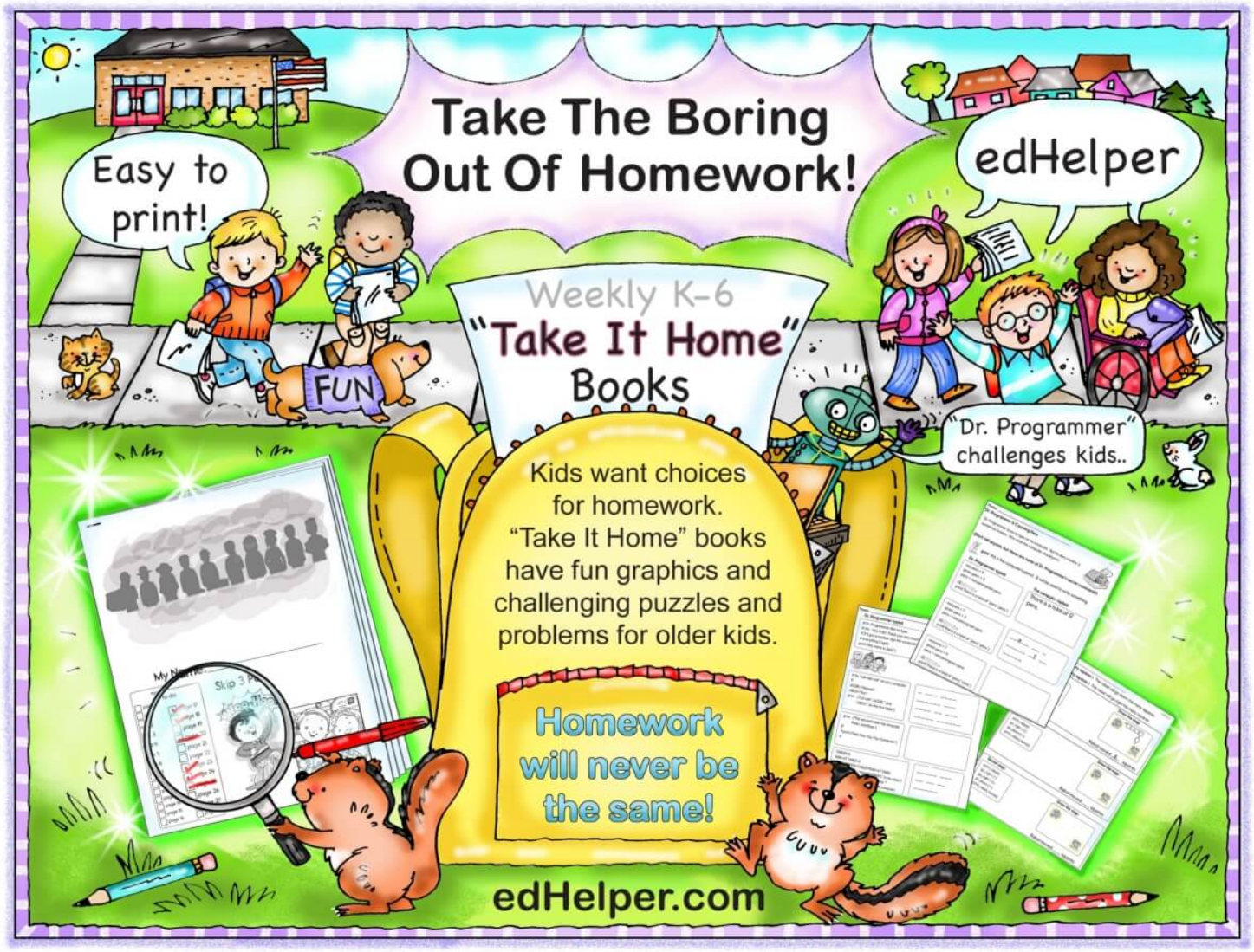
Take The Boring Out Of Homework!
Easy to print!
edHelper
Weekly K-6
"Take It Home" Books
FUN
"Dr. Programmer" challenges kids..
Kids want choices for homework. "Take It Home" books have fun graphics and challenging puzzles and problems for older kids.
Homework will never be the same!
edHelper.com