Name: _____

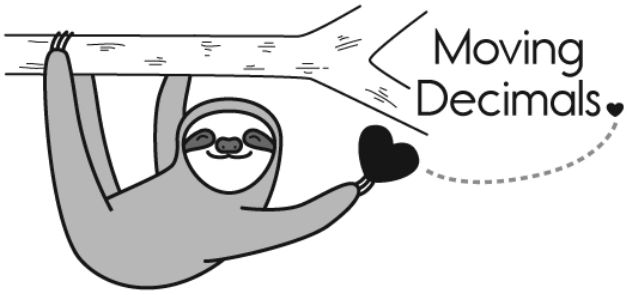

16.453 x = 164.53

2210.9 x = 2.2109

.31876 x = 31.876

4.6901 x = 46901.

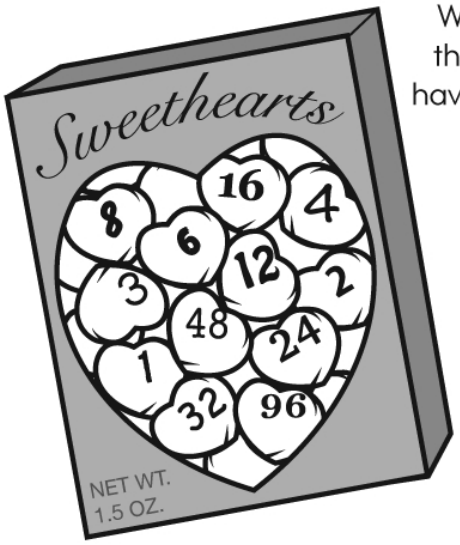

What do all of these numbers have in common?

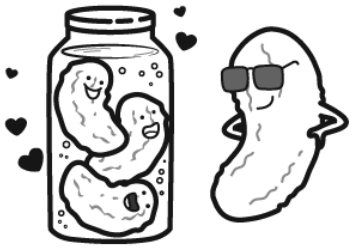

What did the little pickles say to the big pickle?

14 11 13 12 4

8 7 10 3

11 5 1

2 7 6 3 7 9 9 !

A	B	D	E	F	G	I
1	2	3	4	5	6	7
K	L	N	O	R	U	Y
8	9	10	11	12	13	14

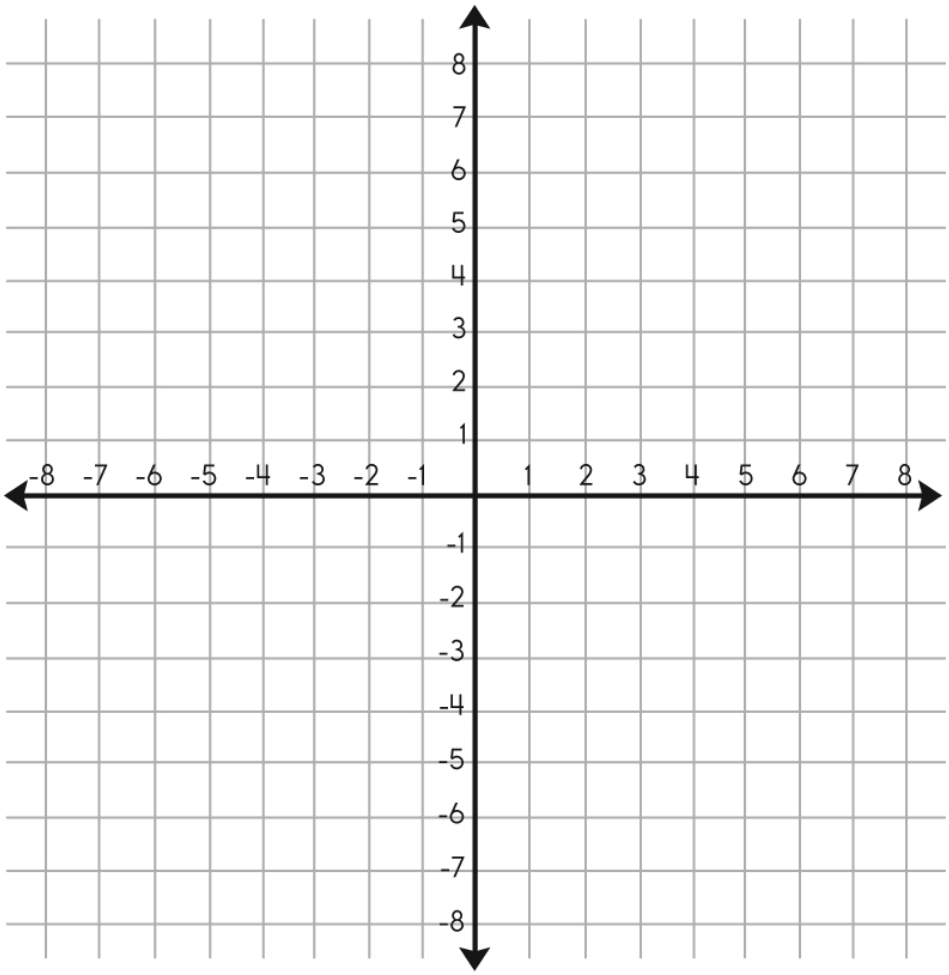

Cupid's Coordinates

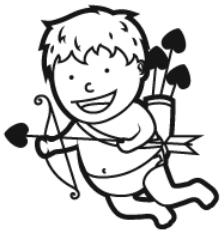

Graph the coordinates then connect the dots.

(5,2)
(2,-6)
(-4,-5)
(-8,-1)
(-7,3)
(-3,3)
(-1,6)
(3,6)

Name: _____

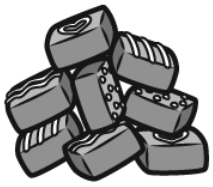

Volume

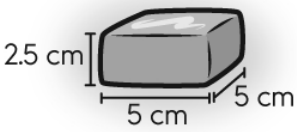

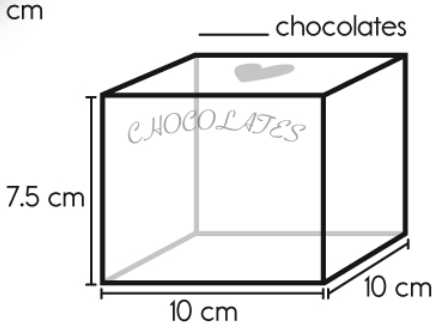

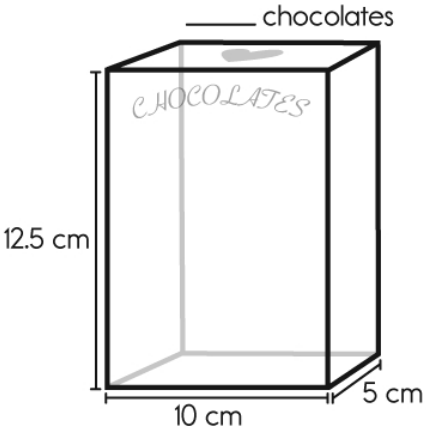

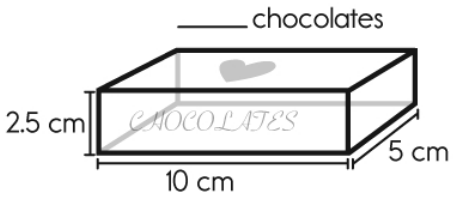

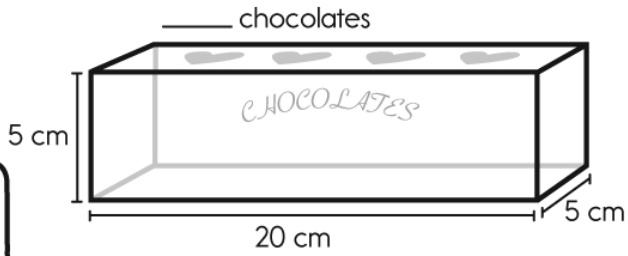

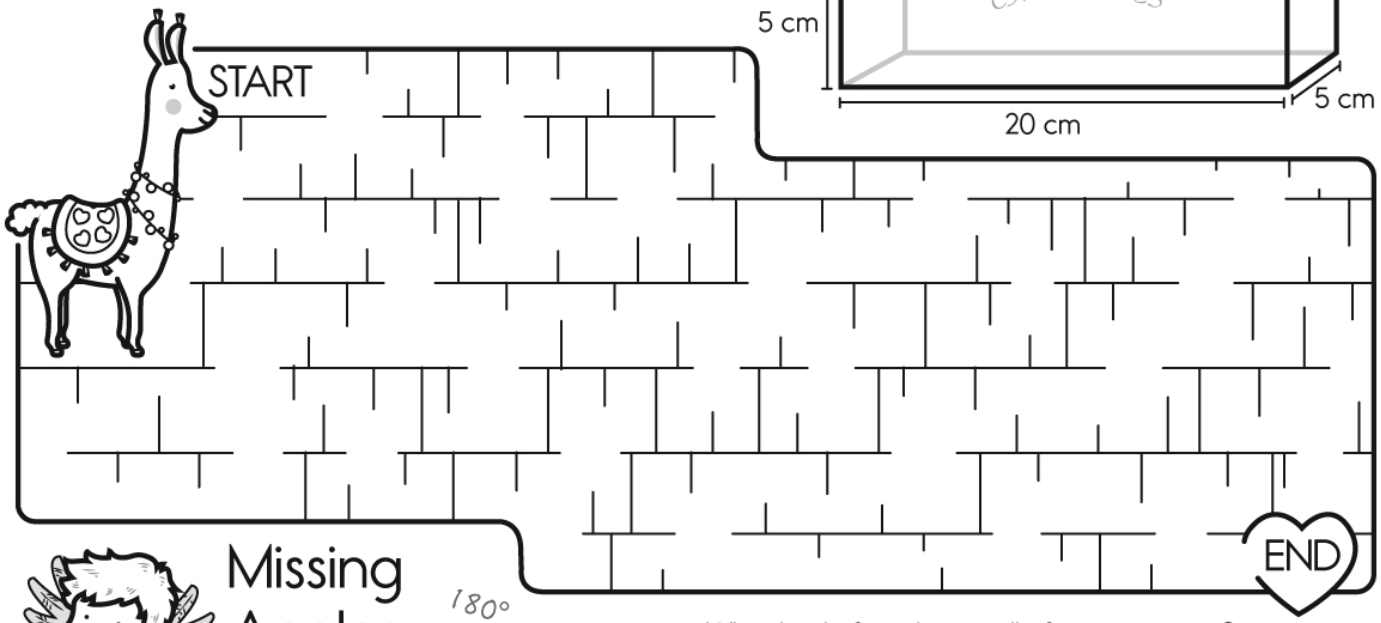

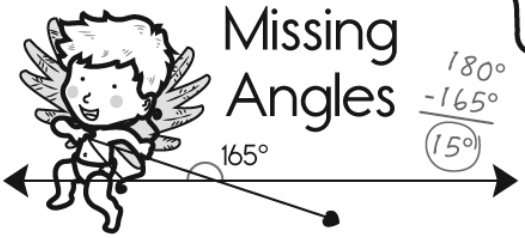

How many chocolates will fit in each box?

1 Chocolate:

Missing Angles

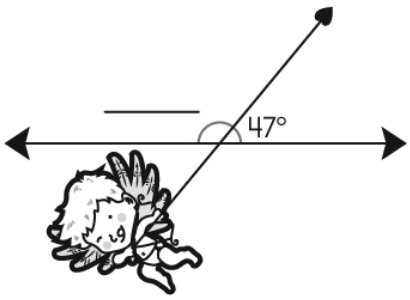

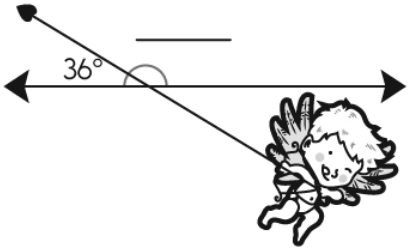

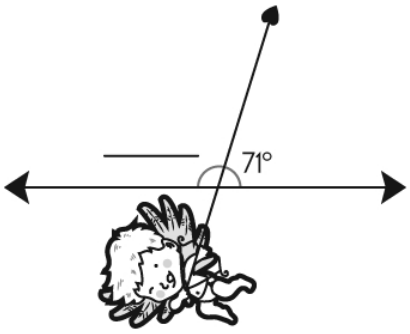

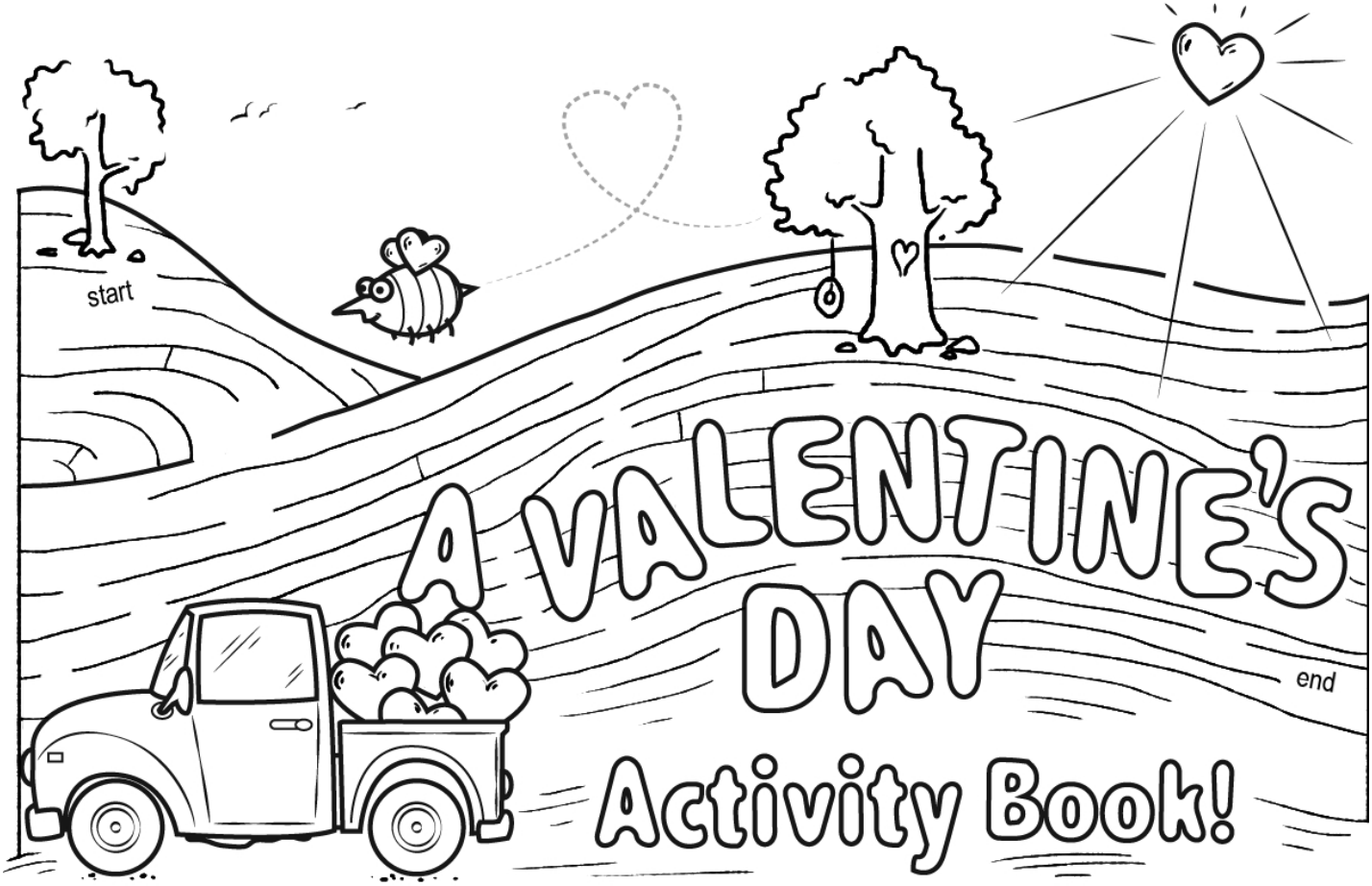

180°
-165°
15°

What kind of angle are all of your answers?

_____

My Name:_____

Pick 5 to do:

- ☐ page 1
- ☐ page 2
- ☐ page 3
- ☐ page 4
- ☐ page 5
- ☐ page 6
- ☐ page 7

Pick 2 to do:

- ☐ page 8
- ☐ page 9
- ☐ page 10
- ☐ page 11
- ☐ page 12

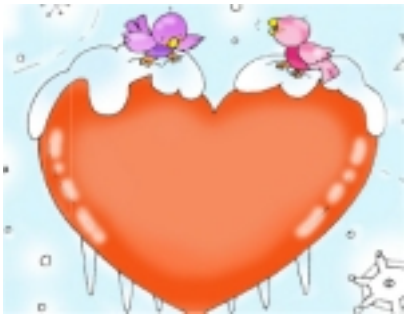

Your Valentine's Day Activity Book !

Name _____

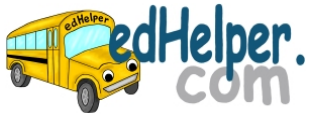

Date _____

Key #1-7851075

Greater and Less Than Number Kissing

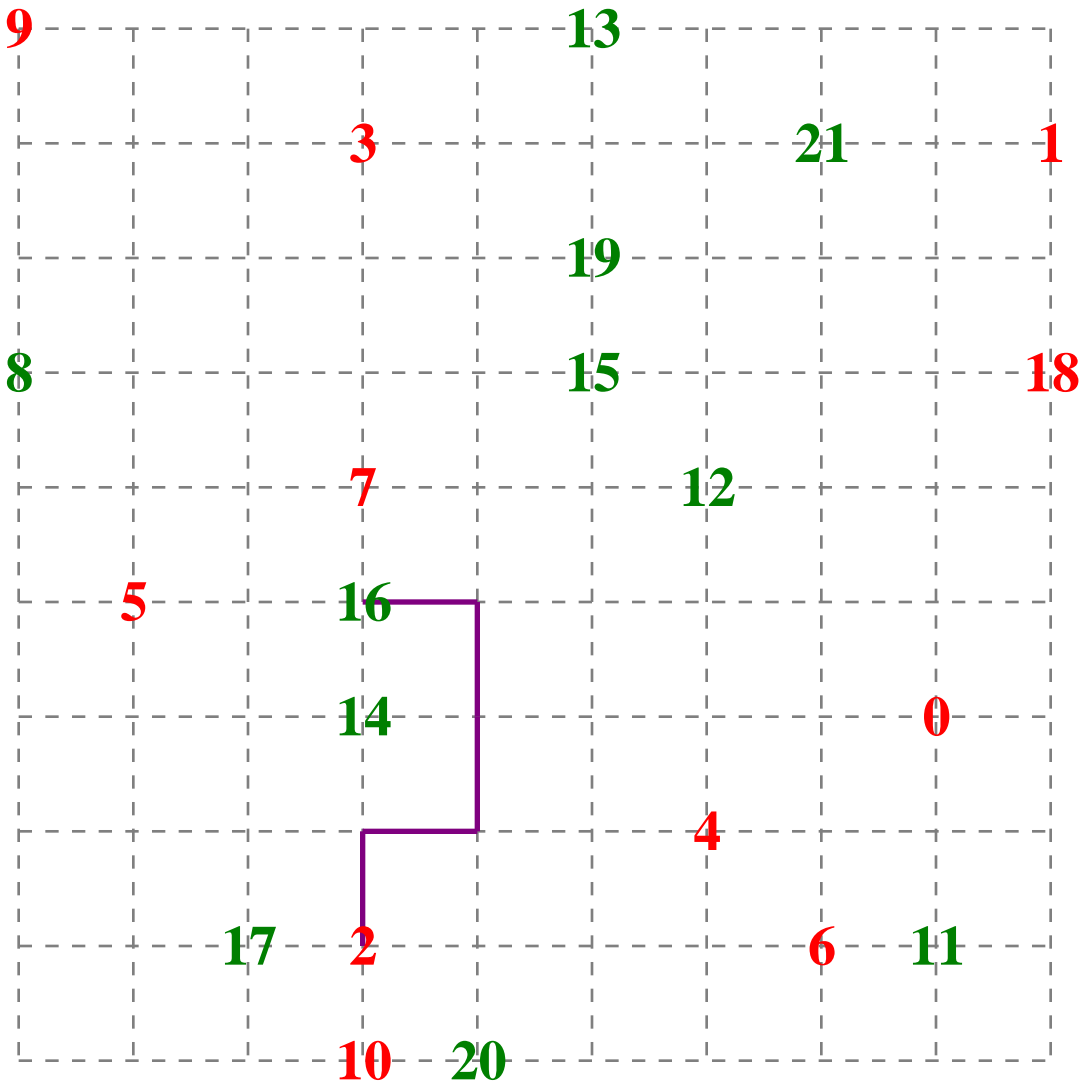

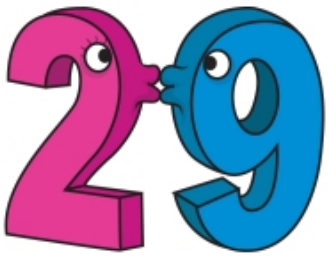

Start at a green number and draw a line to any red number that is less than the green number.

Draw a line that connects one number to one other number to kiss. Draw your lines over the trace lines. No lines may cross. Once you draw a line to a number, that number cannot be used again.

One complete line has already been drawn for you.

Done? Check this: ☐ I did page 1.

Name: _____

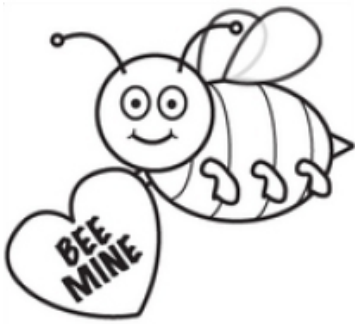

Complete each analogy with the best word.

Cupid	courtship	heart	suitor
kiss	hug	marriage	petals
feelings	sweet		

lemon : sour ::

sugar : _____

St. Patrick's Day : leprechaun ::

Valentine's Day : _____

invitation : party ::

proposal : _____

secret : unknown ::

admirer : _____

mouth : kiss ::

arms : _____

butterfly : wings ::

flower : _____

happy : smiley face ::

love : _____

confections : candy ::

emotions : _____

hugging : affection ::

dating : _____

O : hug ::

X : _____

Done? Check this: ☐ I did page 2.

Name: _____

Each row, column, and box must have the numbers 1 through 6. The first box is done.

6	5	3			1
1	2	4			
3	4				
4			2		
2			3	5	

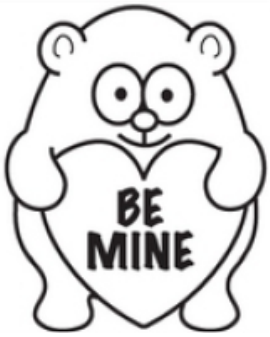

Each row, column, and box must have 6 different pictures. The first box is done.

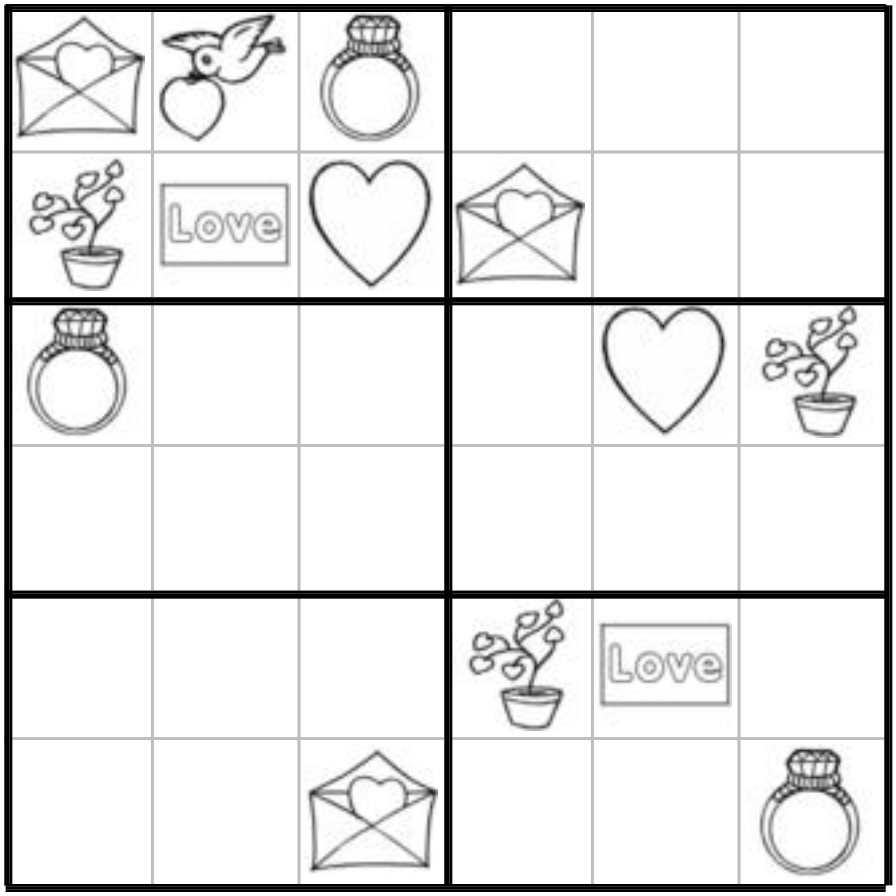

Done? Check this: ☐ I did page 3.

Name: _____

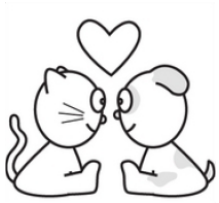

Use each word ONCE. Cross off each word after it is used.

mine • roses • friends • heart • spouse • greeting • valentine
cherish • admirer • card • caring • sweetheart • gift • kisses
flowers • happy • eternal • sentimental • forever

These words have enti in them.

_ e n t i _ _ _ _ _ _

_ _ _ _ _ _ _ _ _ _ _

These words have ing in them.

_ _ _ i n g

_ _ _ _ _ _ _ _ _

These words have er in them.

_ _ e r _ _ _ _ _ _ _ _ _ _

_ _ _ _ _ e r _ _ _ _ _ _ _ _

_ _ _ _ _ _ _ _

These words have heart in them.

_ _ _ _ _ h e a r t

_ _ _ _ _ _

word has short i sound like in mitten

_ i _ _ _ _ _ _ _ _ _

_ _ _ _ _ _

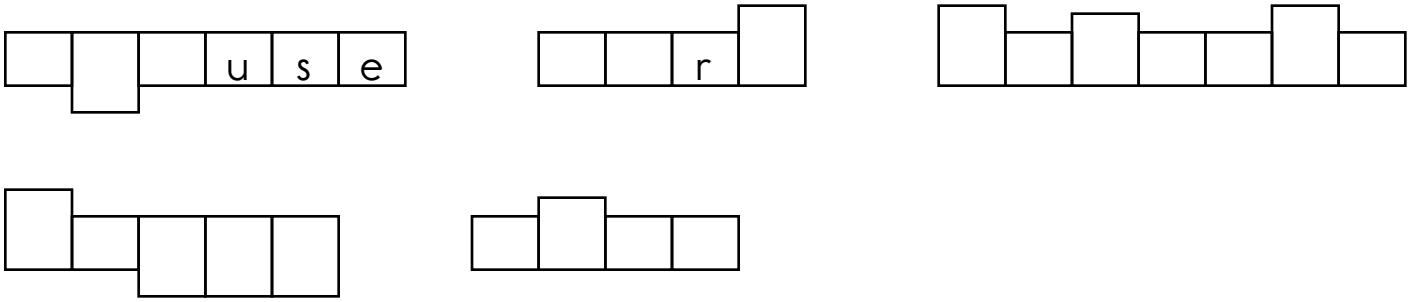

Fit the last 5 of your words into these shapes.

Done? Check this: ☐ I did page 4.

Name: _____

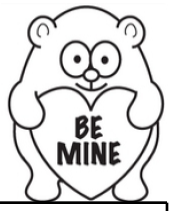

ARROW • HUGS • CARD • DAY • SAINT • LOVE • CANDY • SPOUSE
HAPPY • ADMIRER • WIFE • HEART • MINE • SENTIMENTAL
CHOCOLATE

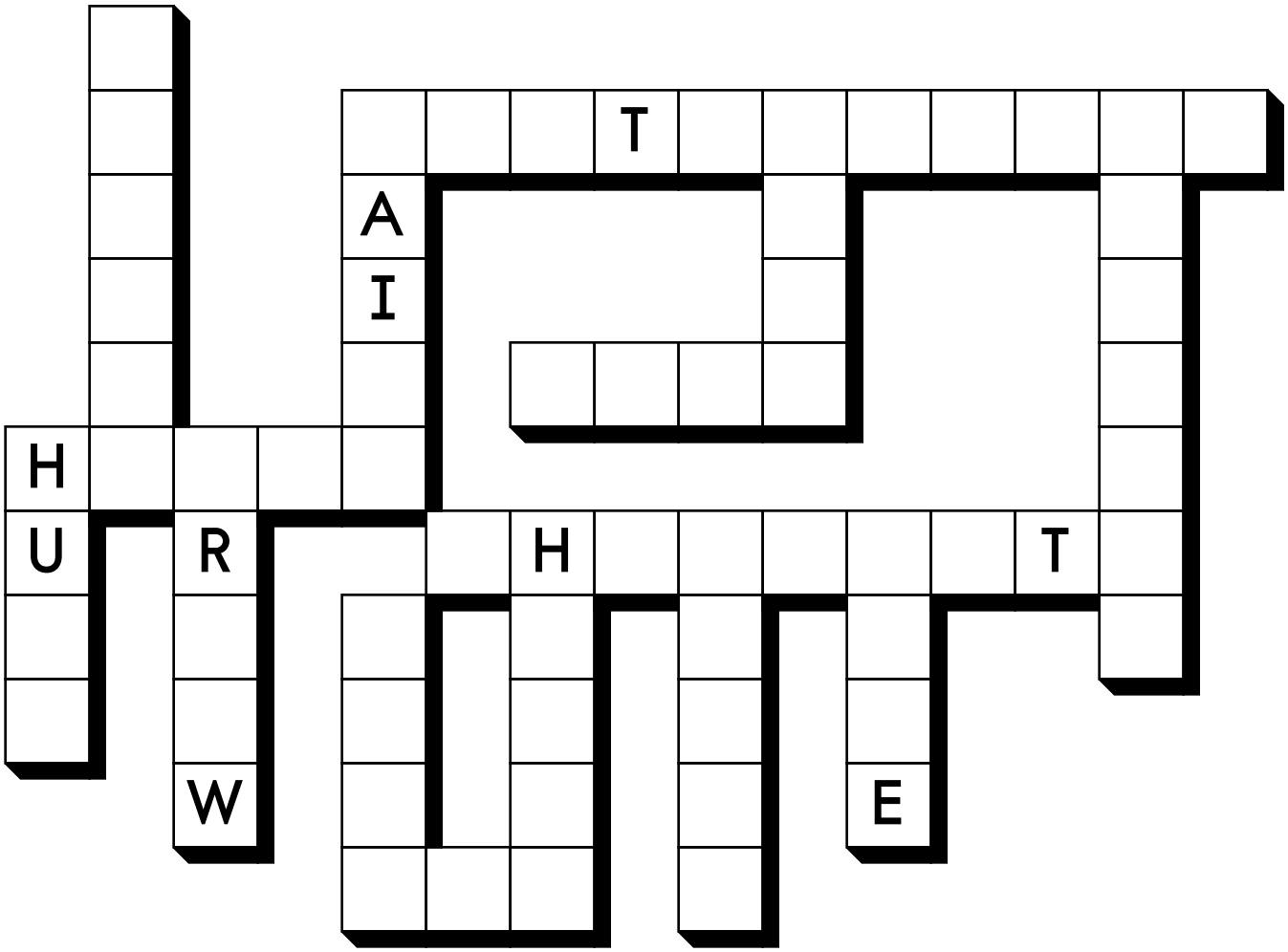

Fill in each word into the grid.

Done? Check this: ☐ I did page 5.

Name: _____

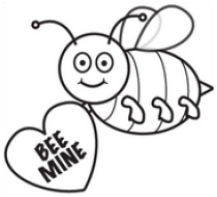

Use each of the blocks to spell twelve Valentine's Day words.

E S	C A	S E	S	D A	E	G	R				
S	A	R / L O	E D / V	R S / S	O S / Y	G I / A					
~~G I / L~~	P O / R	E / S E	O / I S	I N / V	P / R	F / I N					
T / T	F / K	U / T Y	E / W								

1.							■	2.					
3.						■	4.						
5.				■	6.								
7.	G	I			■	8.							
9.		L						■	10.				
11.							■	12.					

Circle the words.

translatefancifulabsurdflimsyimmensebuttonauditory
fancifulfacilitytranslateperilencourageauditoryglobal
outfitequalauditorycouponglobalarrangeflimsyscoff

Done? Check this: ☐ I did page 6.

Name: _____

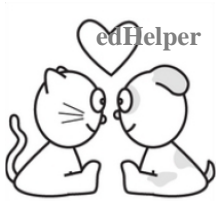

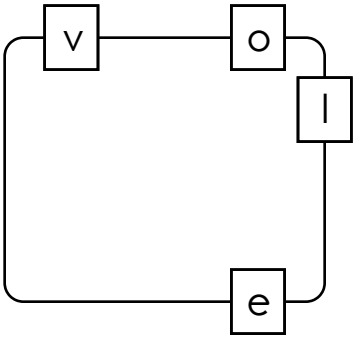

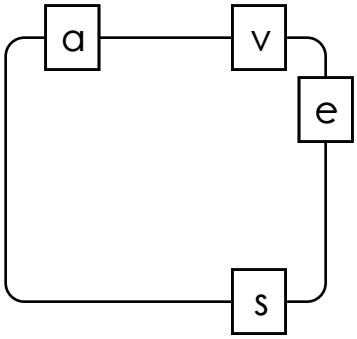

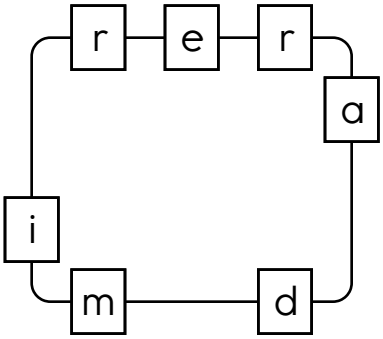

Write the hidden word. Start at one letter and then move either left or right. Continue in same direction.

_____ _____ _____

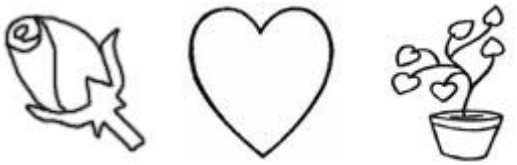

Draw 3 pictures in the correct order. Use each of the clues so you will know what to draw.

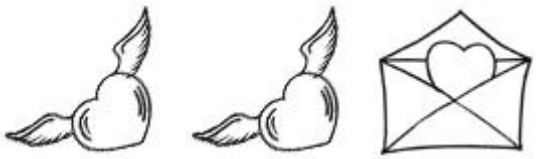

Draw 1 of these 3 pictures.
The picture IS in the correct spot.

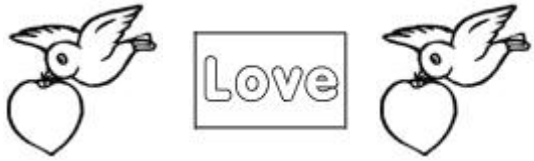

Draw 1 of these 3 pictures.
The picture IS in the correct spot.

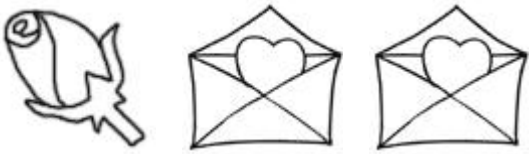

Draw 1 of these 3 pictures.
The picture IS in the correct spot.

Draw 1 of these 3 pictures.
The picture IS in the correct spot.

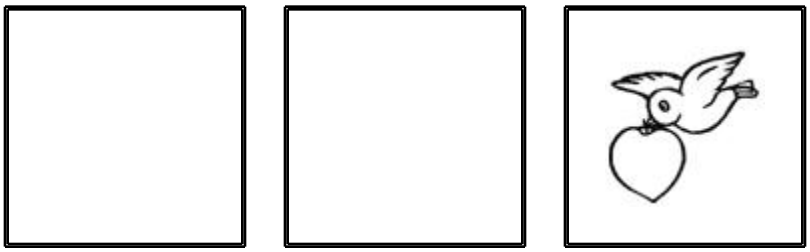

Draw the 3 pictures in the correct order:

Done? Check this: ☐ **I did page 7.**

EXTREME

Color by Addition with Fractions

1/2 = pink
1 = red
1/3 = orange
2/3 = yellow
2/5 = purple
3/5 = green
5/6 = tan/beige
3/8 = brown
5/8 = black
7/8 = blue

1/3+1/3
2/8 +2/8
1/10+4/10
1/5 +4/5
1/6+1/6
1/4+3/4
1/3+2/3
1/6 +4/6
2/12+4/12
2/12+8/12
1/5+1/5
5/12+5/12
1/6+3/6
9/16+5/16
1/10 +3/10
3/8 +1/8
3/16+7/16
1/2+1/2
0/2+1/2
1/4 +1/4
1/6+5/6
1/8+2/8
4/16 +2/16
3/12+1/12
4/10+2/10
5/16+1/16
2/15+4/15
3/16+3/16
2/9+4/9
1/12 +5/12
5/10+1/10
2/10 +3/10
1/12+9/12
1/6+2/6
2/9+1/9
2/5+3/5
1/5+2/5
2/10 +2/10
2/6 +3/6
7/12+3/12
2/6 +4/6

Done? Check this: ☐ I did page 8.

Name _____

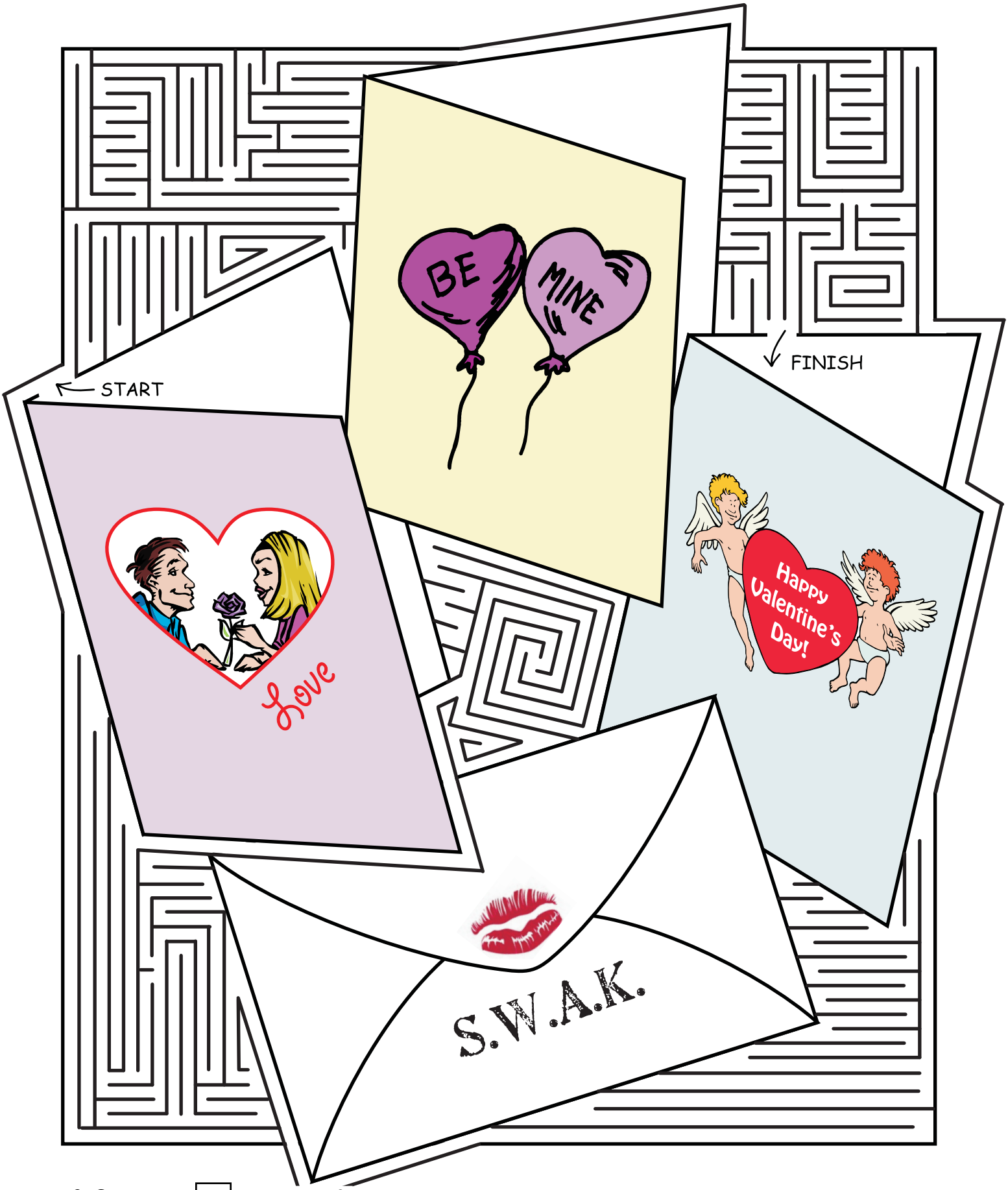

Done? Check this: ☐ I did page 9.

Name: _____

edHelper

Using commas, parentheses, or dashes, insert the appropriate punctuation to set off the nonrestrictive element in this sentence.

Valentine's Day cookies especially iced ones are my favorite part of Valentine's Day parties.

Insert parentheses in the proper place in this sentence.

Two classes Mrs. Hinojosa's and Mrs. Frazier's are combing their Valentine's Day parties this year.

Identify the appositive phrase in this sentence and write it on the line.

There are two sets of twins in my class, one identical and one fraternal, and they both brought in cupcakes on Valentine's Day!

_____

Rewrite this sentence. Add a comma to separate the introductory element from the rest of the sentence.

Swallowing nervously Dylan asked Alana to be his valentine.

_____

_____

Choose the pronoun which correctly completes the sentence.

Chloe and (I/me) baked cookies for today's Valentine's Day party.

Choose the pronoun which correctly completes the sentence.

Will you come to the party with Wyatt and (I/me)?

Write a sentence personifying a helium balloon.

_____

_____

Rewrite this sentence adding an intensive pronoun in the correct place.

He wrote a speech about Valentine's Day.

_____

_____

Fill in the blank with a word that best completes the sentence.

Valentine's Day is my favorite holiday because of the _____ .

_____

Using commas, parentheses, or dashes, insert the appropriate punctuation to set off the nonrestrictive element in this sentence.

My best friend Aiden gave me the coolest valentine this year.

Identify the appositive phrase in this sentence and write it on the line.

The day of our Valentine's Day party, Thursday, is going to be a great one!

_____

Done? Check this: ☐ **I did page 10.**

Name: _____

piece • ~~cut~~ • this • them • him • to • into • figure • afternoon students

There are four cookie cakes on the table. Mr. Johnson needs to _____ out how to _____cut_____ them before the Valentine's party _____ _____. He decided _____ cut _____ _____ eighths. That way each of his thirty-one _____ could each have a slice and there would still be one _____ left over for _____!

The Loveland, Colorado, post office will mail cards and packages to people with a heart-shaped postmark that says "Happy Valentine's Day from Loveland, CO." The charge for this service is the regular postage fee plus 10% for handling. Alex wanted to use this service to mail a package to his mother. The regular postage was $2.54. What did it cost Alex in all to mail the package?

Hannah made five and one-sixth cups of strawberry punch, eight and one-eighth cups of pink lemonade punch, and seven and two-fifths cups of ice tea. How much punch did she make in all?

students • ~~number~~ • for • really • chocolate • gained • in

Mrs. Shoemaker looked at the scale. Was this _____number_____ _____ correct? She was shocked. Mrs. Shoemaker had _____ ten pounds _____ the last week. Maybe she shouldn't have eaten all the _____ that her _____ gave her _____ Valentine's Day!

Done? Check this: ☐ **I did page 11.**

Name: _____

koopewn • all • gohing • valentine • aquite • she • dihlishuhs • awll
two • to • coupon • free • going • valentime • acquit • reprieve
delicious • ~~deceived~~ • shie • expected • ttoo • decieved • awl

Jackie felt _____deceived_____. She opened the _____ and _____ _____ find some tasty candy. Instead, _____ _____ found was a _____ from her mom. The coupon was good for one chore-free night. While Jackie was excited to get a _____ from doing the dishes, she was really hoping that her valentine gift was _____ to be more _____!

Jason said he could drink all the punch in a rectangular container with a volume of one hundred sixty cubic inches. The container's base is five inches by four inches. What is its height?

David cut a circle out of red and white striped construction paper. He glued it to the top of his little sister's valentine box. He wanted to cut a piece of gold cord to go around the edges of the circle. The radius of the circle is five inches. How long should he cut the gold cord? (pi=3.14)

trim • paint • ornament • wwod • frostig • laid • frosting
were • lade • ~~would~~ • we're • lia • wood • sprinkles • woudl
decorate • sprinklees • weer

Ms. Baine _____ each of the cookie decorations out on the table. There _____ _____, _____, and candies. Each child _____would_____ get to _____ three heart-shaped cookies. It was the perfect way to end Valentine's Day at school.

Done? Check this: ☐ **I did page 12.**

Ponder the Picture of Valentine's Day

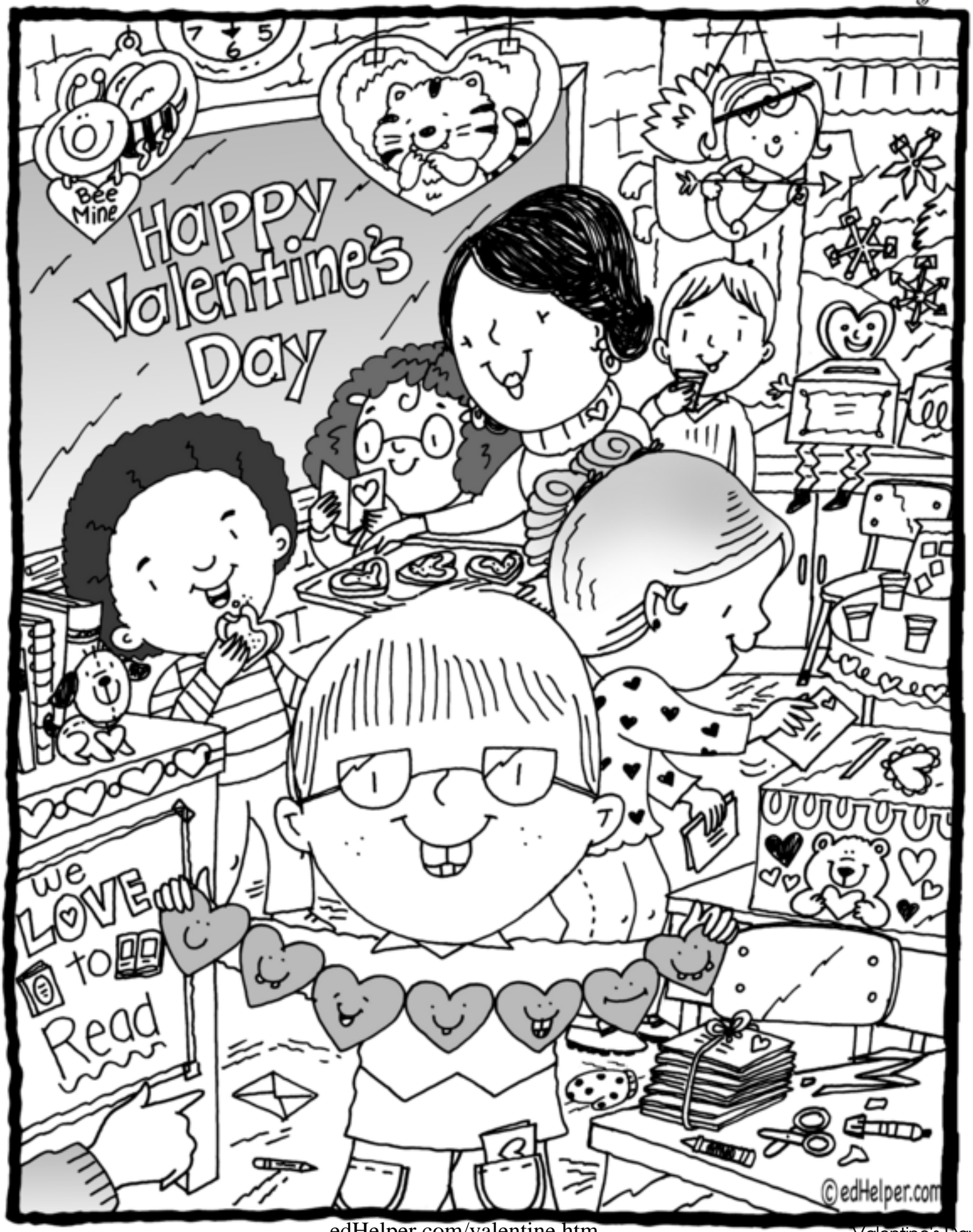

Name _____ 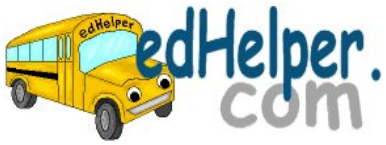

Date _____

1. What is the teacher offering her students?

_____

2. What is tied in a bundle?

_____

3. What does the poster say?

_____

4. What has the boy made?

_____

5. What could you use to cut paper?

_____

6. What message has been written with chalk?

_____

7. What stuffed animal do you see?

_____

8. Where do you see hearts?

_____

_____

9. What things have fallen on the floor?

_____

_____

10. What has stripes?

_____

_____

11. Where do you see an arrow?

_____

12. What is hanging from the ceiling?

_____

13. What is taped to the window?

_____

14. Who is delivering a valentine?

_____

15. Where do you see a bear?

_____

16. Who is drinking punch?

_____

17. Where do you see books?

_____

_____

18. Who is reading a valentine card?

_____

19. Who has wings?

_____

Name _____ 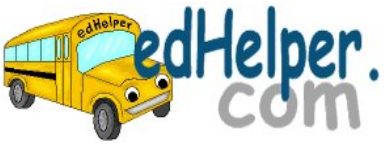

Date _____

20. Who has a valentine in their pocket?

_____

21. Who is eating something?

_____

22. How many numbers do you count?

_____

23. How many cups do you count?

_____

24. How many chairs do you see?

_____

25. How many smiles do you count?

_____

Valentine's Day! -follow the steps to draw the picture

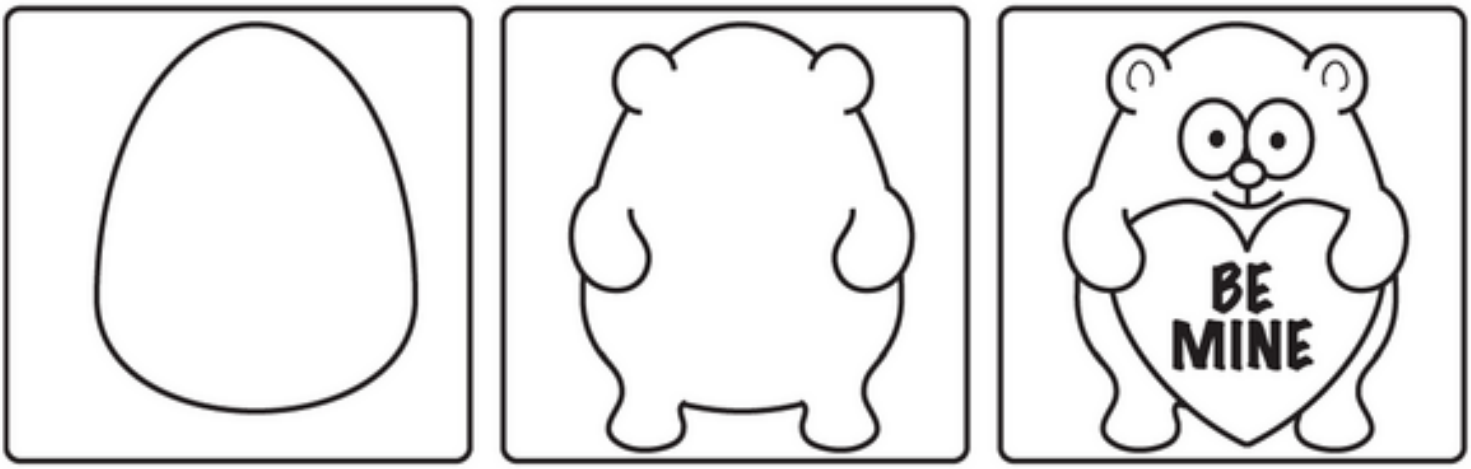

©edHelper.com

Valentine's Day! -follow the steps to draw the picture

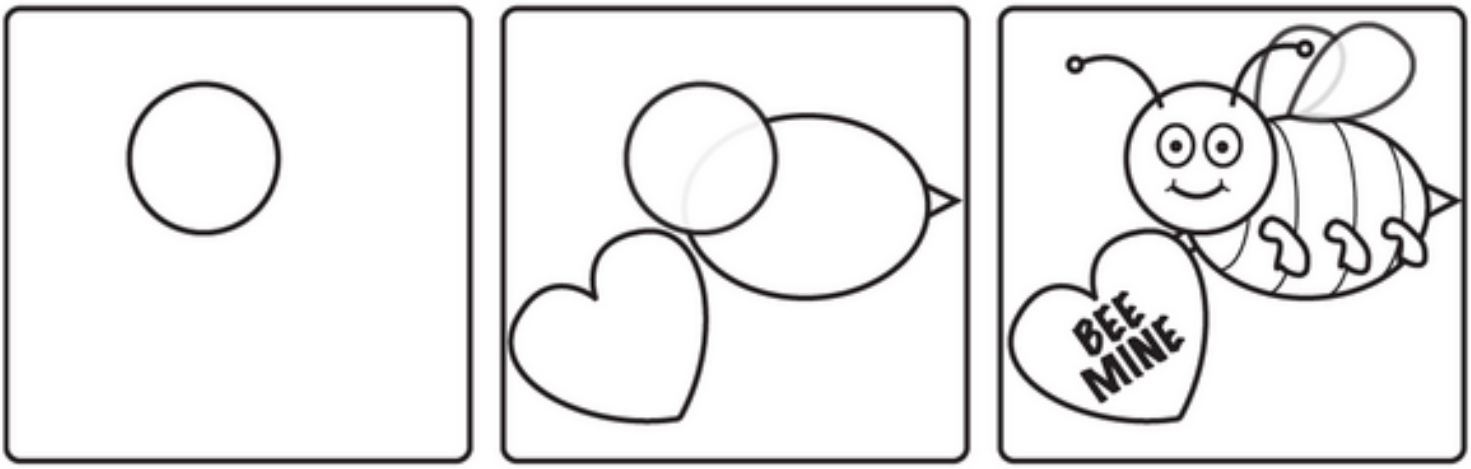

©edHelper.com

Valentine's Day! -follow the steps to draw the picture

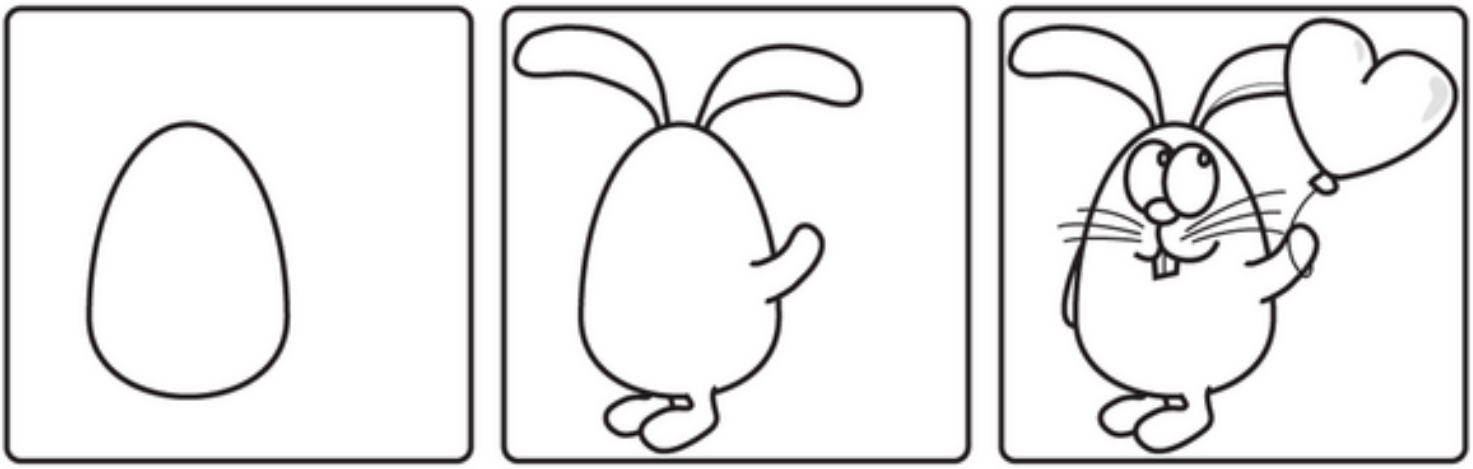

©edHelper.com

Valentine's Day! -follow the steps to draw the picture

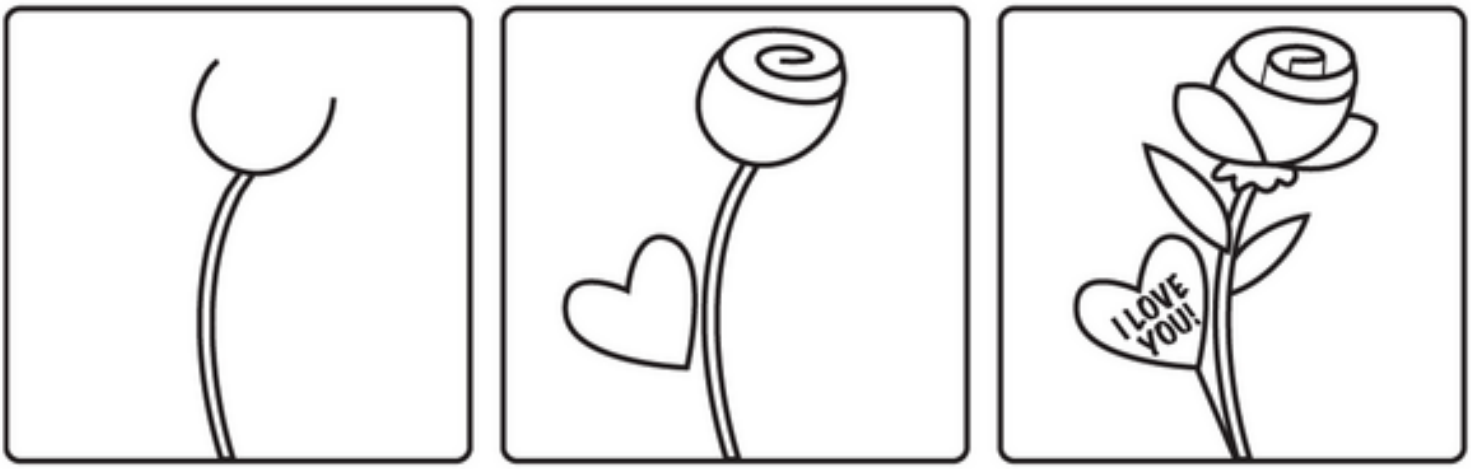

©edHelper.com

Valentine's Day! -follow the steps to draw the picture

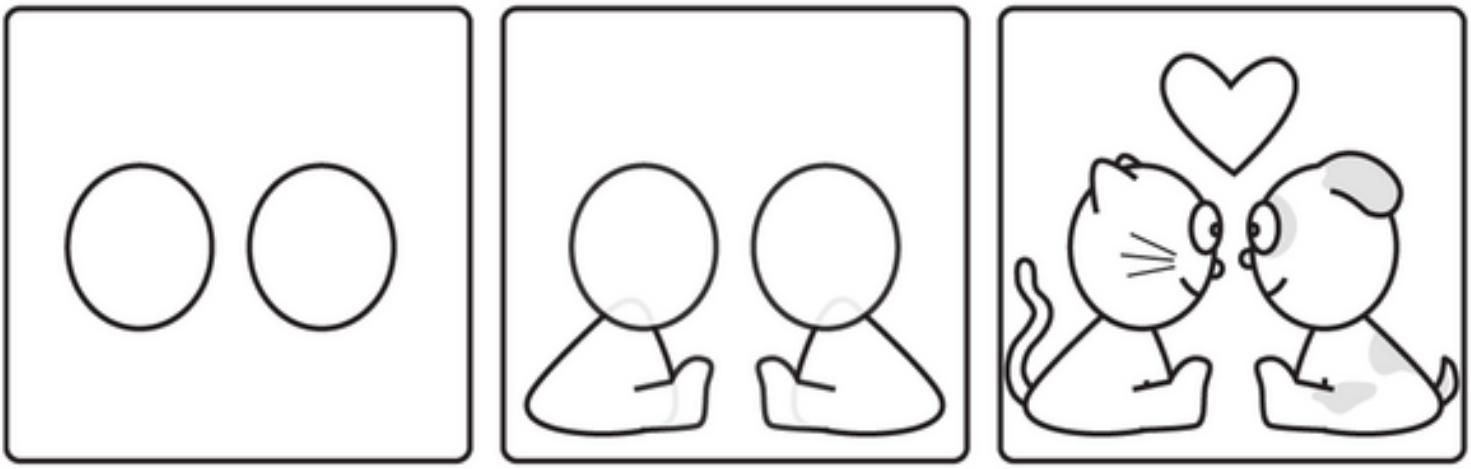

©edHelper.com

Be That Kind Kid Who...

Sits with a classmate who's alone during lunch. Be a friend and let them know they're important.

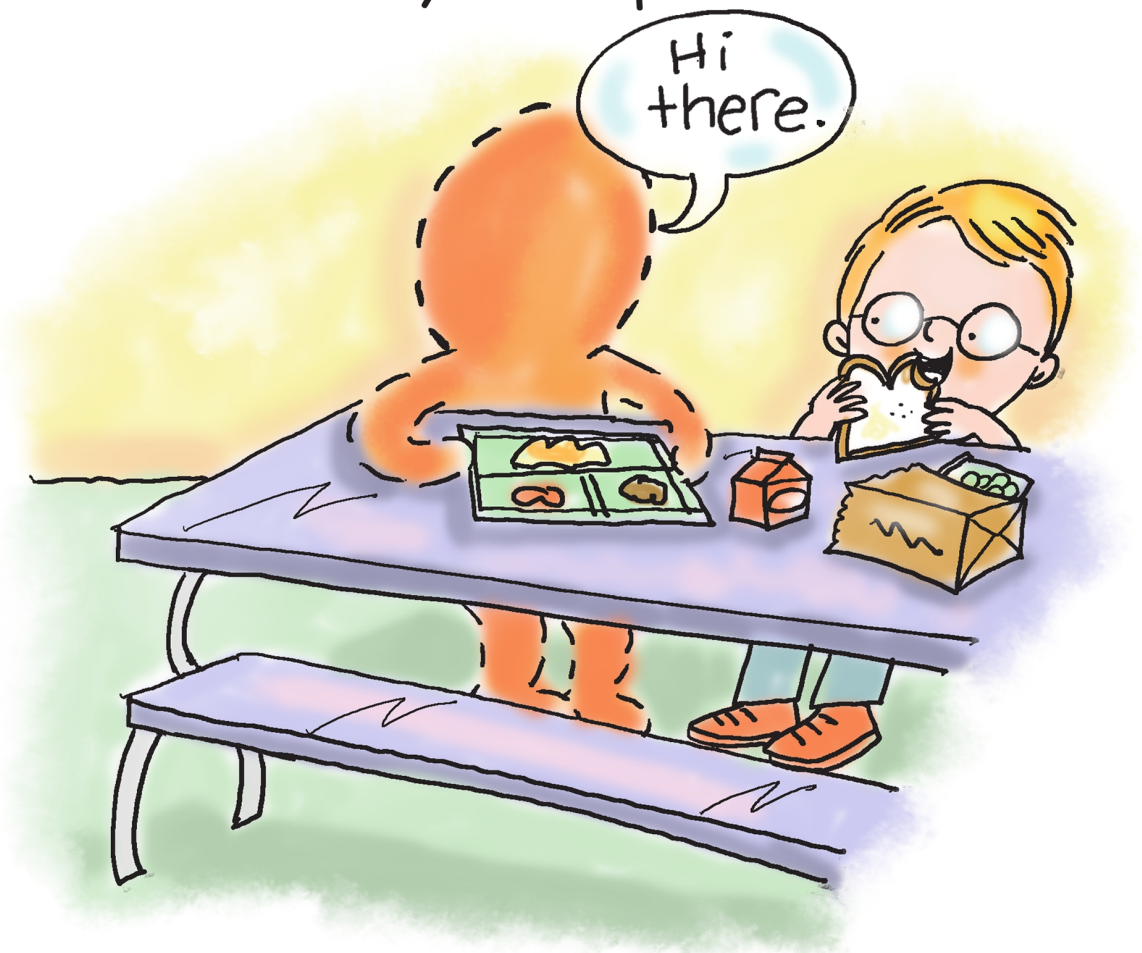

©edHelper

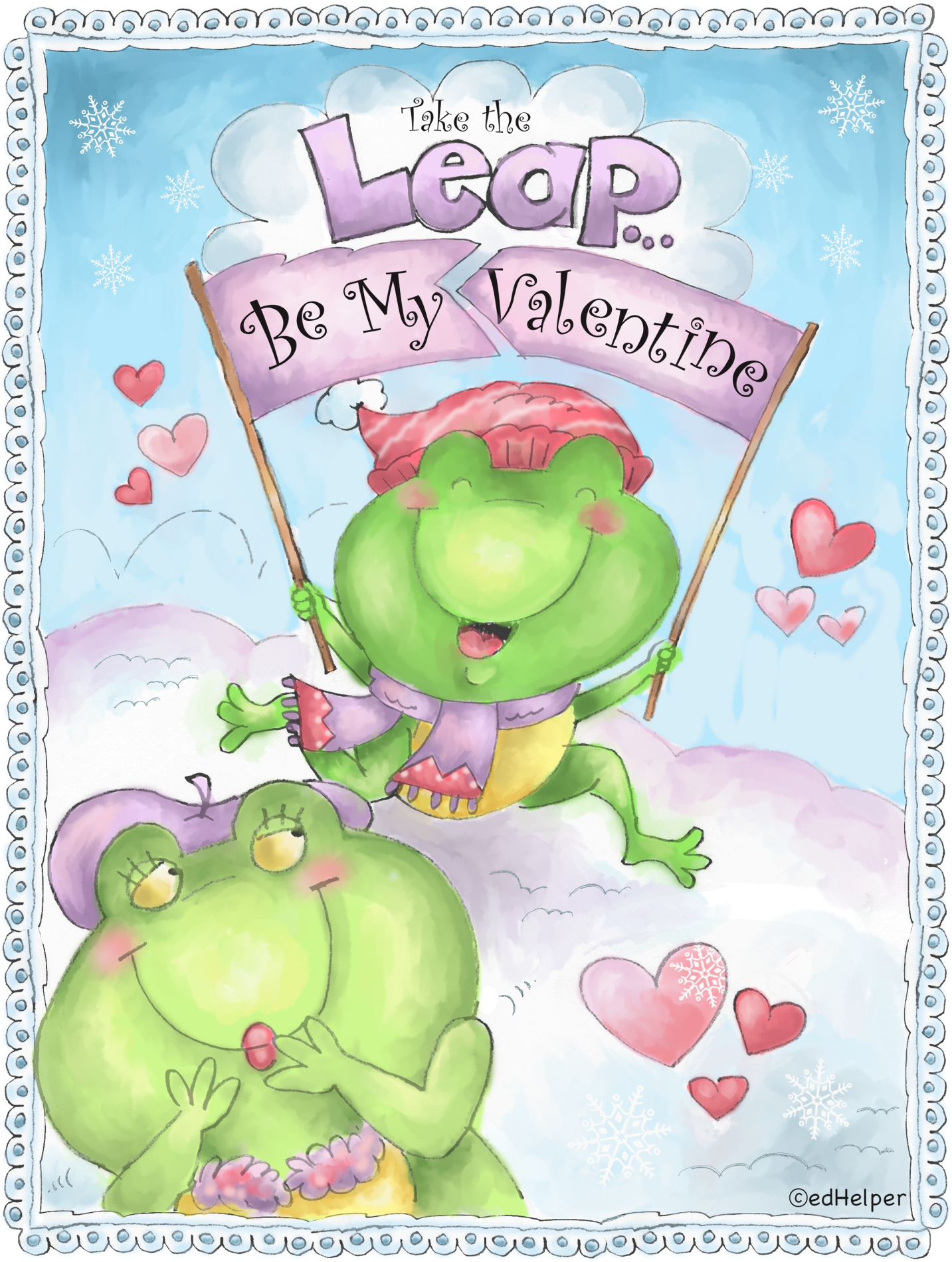
Take the
Leap...
Be My Valentine
©edHelper